GCSE MATHEMATICS

REVISION WORKBOOK

Grades 1-5

Formulas in the Exams

GCSE Maths uses a lot of formulas — that's no lie. You'll be scuppered if you start trying to answer a question without the proper formula to start you off. Thankfully, CGP is here to explain all things formula-related.

You're Given these Formulas

Fortunately, those lovely, cuddly examiners give you some of the formulas you need to use.

For a sphere radius r, or a cone with base radius r, slant height l and vertical height h:

Volume of sphere $= \frac{4}{3}\pi r^3$

Volume of cone $= \frac{1}{3}\pi r^2 h$

Surface area of sphere $= 4\pi r^2$

Curved surface area of cone $= \pi r l$

And, actually, that's your lot I'm afraid. As for the rest...

Learn All The Other Formulas

Sadly, there are a load of formulas which you're expected to be able to remember straight out of your head. There isn't space to write them all out below, but here are the highlights:

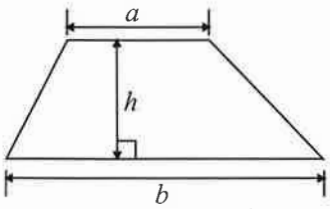

Area of parallelogram = base × vertical height

Area of trapezium $= \frac{1}{2}(a + b)h$

Exterior angle of regular polygon $= \frac{360°}{n}$

Sum of interior angles of any polygon $= (n - 2) \times 180°$

where n is the number of sides

For a circle with radius r:

Circumference $= 2\pi r$ Area $= \pi r^2$

Volume of prism = cross-sectional area × length

Volume of cylinder = area of circle × height $= \pi r^2 h$

Surface area of cylinder $= 2\pi rh + 2\pi r^2$

Compound Growth and Decay:

$$N = N_0\left(1 + \frac{r}{100}\right)^n$$

where N = total amount, N_0 = initial amount, r = percentage change and n = number of days/weeks/years etc.

Area of sector $= \frac{x°}{360°} \times$ Area of full circle

Length of Arc $= \frac{x°}{360°} \times$ Circumference of full circle

For a right-angled triangle:

Pythagoras' theorem: $a^2 + b^2 = c^2$

Trigonometry ratios:

$\sin x = \frac{O}{H}$, $\cos x = \frac{A}{H}$, $\tan x = \frac{O}{A}$

Compound Measures:

Speed $= \frac{\text{Distance}}{\text{Time}}$ Density $= \frac{\text{Mass}}{\text{Volume}}$ Pressure $= \frac{\text{Force}}{\text{Area}}$

Contents

☑ Use the tick boxes to check off the topics you've completed.

How to Use This Book 1
Exam Tips 2

Section One — Number

Types of Number and BODMAS ..... 3 ☐
Wordy Real-Life Problems ..... 4 ☐
Multiplying and Dividing ..... 6 ☐
Negative Numbers ..... 8 ☐
Prime Numbers ..... 9 ☐
Multiples, Factors and Prime Factors ..... 10 ☐
LCM and HCF ..... 11 ☐
Fractions ..... 12 ☐
Fractions, Decimals and Percentages ..... 15 ☐
Rounding ..... 16 ☐
Estimating and Error ..... 17 ☐
Powers and Roots ..... 19 ☐
Standard Form ..... 20 ☐

Section Two — Algebra

Algebra — Simplifying ..... 21 ☐
Algebra — Multiplying and Brackets ..... 22 ☐
Factorising ..... 24 ☐
Solving Equations ..... 25 ☐
Expressions, Formulas and Functions ..... 27 ☐
Equations from Words and Diagrams ..... 28 ☐
Rearranging Formulas ..... 31 ☐
Sequences ..... 32 ☐
Inequalities ..... 34 ☐
Quadratic Equations ..... 35 ☐
Simultaneous Equations ..... 36 ☐
Proof ..... 37 ☐

Section Three — Graphs

Coordinates and Midpoints ..... 38 ☐
Straight-Line Graphs ..... 39 ☐
Quadratic and Harder Graphs ..... 42 ☐
Solving Equations Using Graphs ..... 44 ☐
Distance-Time Graphs ..... 45 ☐
Real-Life Graphs ..... 46 ☐

Section Four — Ratio, Proportion and Rates of Change

Ratios ..... 47 ☐
Direct Proportion Problems ..... 50 ☐
Inverse Proportion Problems ..... 52 ☐
Percentages ..... 53 ☐
Compound Growth and Decay ..... 55 ☐
Unit Conversions ..... 56 ☐
Time Intervals ..... 58 ☐
Speed ..... 59 ☐
Density and Pressure ..... 60 ☐

Section Five — Shapes and Area

Properties of 2D Shapes 61
Congruent and Similar Shapes 62
The Four Transformations 63
Perimeter and Area 65
Perimeter and Area — Circles 67
3D Shapes 69
Projections 72

Section Six — Angles and Geometry

Five Angle Rules 73
Parallel Lines 75
Angles in Polygons 76
Triangle Construction 77
Loci and Construction 78
Bearings 80
Maps and Scale Drawings 81
Pythagoras' Theorem 82
Trigonometry 83
Vectors 85

Section Seven — Probability and Statistics

Probability Basics 87
More Probability 88
Probability Experiments 90
The AND/OR Rules 92
Tree Diagrams 93
Sets and Venn Diagrams 94
Sampling and Data Collection 95
Mean, Median, Mode and Range 96
Simple Charts and Graphs 98
Pie Charts 101
Scatter Graphs 102
Grouped Frequency Tables 104

Practice Papers

Practice Paper 1 105
Practice Paper 2 118
Practice Paper 3 131

Answers 144

How to get answers for the Practice Papers
Worked solutions to all three practice papers are available online for you to download or print. Go to **www.cgpbooks.co.uk/gcsemathsanswers** to get hold of them.

Types of Number and BODMAS

1 Work out: GRADE 2

a) $11 + 14 \div 2$

.....

[2]

b) $(20 - 15) \times (4 + 6)$

.....

[2]

[Total 4 marks]

2 Write down the value of each of the following:

a) 9^2 GRADE 1

.....

[1]

b) 4^3 GRADE 2

.....

[1]

[Total 2 marks]

3 Circle the integers from the list below. GRADE 2

2.5 18 $\frac{12}{6}$ 1.333... 1.75 –22 $\frac{7}{9}$

[Total 2 marks]

4 Use your calculator to work out $\frac{197.8}{\sqrt{0.01 + 0.23}}$. GRADE 2

Write down all the figures on your calculator display.

This question is worth two marks so you'll need to show some working as well as the final answer.

.....

[Total 2 marks]

Score: ☐ / **10**

Wordy Real-Life Problems

1 Jamie has 522 stickers. He gives 197 to his brother and 24 to his sister. How many stickers does he have left?

GRADE 1

.....

[Total 2 marks]

2 Eric goes to town with £15. He spends £8.50 on a new scarf.
He meets his nan who gives him £20 and tells him to take £10 of it home for his sister.
Eric then sees a jumper he likes which costs £18.

GRADE 1

If Eric buys the jumper, will he still have £10 to give to his sister?
Show how you worked out your answer.

[Total 2 marks]

3 Parvati and Zayn stop at a café for breakfast.

GRADE 3

New Road Café

Breakfast Snacks:		*Drinks:*	
Toast (2 slices)	£1.50	Tea	£1.40
Yoghurt with fruit	£1.90	Coffee	£1.50
Raisin bagel	£2.30	Fresh orange juice	£1.80

Breakfast deal of the day:
Raisin bagel & fresh orange juice £3.40

Parvati buys a raisin bagel and a cup of tea.
Zayn buys a yoghurt with fruit and a fresh orange juice. They each pay separately.

Work out how much money they would have saved if they had paid for everything together.

£.....

[Total 3 marks]

4 Sue and Alan meet Mark in a juice bar. Mark offers to buy a round of drinks. GRADE 2

Mark wants a Passion Fruit Punch and Sue and Alan both want a Tutti Frutti.

Mark pays with a £10 note.
How much change will he get?

Juice Bar Price List	
St Clements:	£2.80
Cranberry Crush:	£2.90
Tutti Frutti:	£2.40
Passion Fruit Punch:	£2.15

£ .....

[Total 2 marks]

5 Theo has a 500 ml bottle of a fizzy drink. Poppy has 216 ml of the same fizzy drink in a glass. Theo gives Poppy some of his drink so that they each have the same amount. GRADE 3

How much drink does Theo give to Poppy?

..... ml

[Total 2 marks]

6 Georgie is a sales representative. She drives to different companies to sell air conditioning units. GRADE 4

When she has to travel, her employer pays fuel expenses of 30p per mile. She drives to a job in the morning and drives home again later that day. She is also given £8 to cover any food expenses for each day that she is not in the office.

The distances to her jobs for this week are shown on the right.

Monday: Buckshaw, 30 miles
Tuesday: in office
Wednesday: Wortham, 28 miles
Thursday: Harborough, 39 miles
Friday: Scotby, 40 miles

Find Georgie's total expenses for this week.

Hint: think carefully about the total distance travelled.

£ .....

[Total 4 marks]

Score: ☐ / **15**

Multiplying and Dividing

1

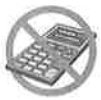

Write a number in each box below to make the calculation correct. GRADE 2

$$12 \times 15 = 3 \times \boxed{} = \boxed{}$$

[Total 2 marks]

2 Milk chocolate monsters cost 38p each and white chocolate witches cost 44p each. A shop sold 468 milk chocolate monsters and 402 white chocolate witches. GRADE 2

How much more was spent on milk chocolate monsters than white chocolate witches in total?

£ .....

[Total 3 marks]

3

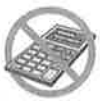

Four numbers multiply together to give 672. Three of the numbers are 2, 6 and 7. GRADE 2

What is the fourth number?

.....

[Total 3 marks]

4

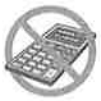

Alanna buys 15 tickets for a concert for herself and some friends. Each ticket is the same price. She pays with £200 and gets £5 change. GRADE 3

How much does each ticket cost?

£ .....

[Total 3 marks]

5

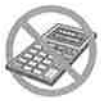

A school is organising a trip for 29 Year 10 students and 57 Year 11 students. GRADE 3

a) Bus tickets cost £1.90 each. How much will bus tickets for all the Year 10 students cost?

£ .....

[2]

b) The students will be divided up into groups of no more than 6. What is the minimum possible number of groups?

.....

[2]

[Total 4 marks]

6 In an office, each worker eats 2 biscuits per day. There are 20 workers in the office every day of the week. Biscuits come in packets of 14 and cost £1.30 per packet. GRADE 2

a) How many biscuits are eaten in the office per week?

.....
[2]

b) How much does the office spend on biscuits per week?

£ .....
[2]

[Total 4 marks]

7 Work out how many of each individual item below were sold if: GRADE 3

a) Sophie spent £14 on rulers that cost £0.70 each.

.....
[2]

b) Michael spent £2.76 on pencils that cost £0.12 each.

.....
[2]

[Total 4 marks]

8 James is having a party. He has worked out how much food he needs to buy per person and goes to the shop to buy the things that he needs. GRADE 3

Crisps come in 300 g packets.

There are 8 slices per pizza.

James is expecting there to be 15 people, including himself, at the party.

For each person:
- 3 slices of pizza
- 25 g of crisps

How many pizzas and how many packets of crisps does he need to buy?

..... pizzas

..... packets of crisps
[Total 5 marks]

Score: ☐ / **28**

Negative Numbers

1 Put the numbers below in order from lowest to highest. GRADE 1

–8 3 –3 7 0 –9 10

..... , ... , ... , ... , ... , ... , ...

[Total 1 mark]

2 Three numbers multiply to give 288. Two of the numbers are –3 and 12. GRADE 2

What is the third number?

.....

[Total 3 marks]

3 Put the numbers below in order from lowest to highest. GRADE 2

0.75 –0.23 –0.61 0.35 1.06 –1.12

..... , ... , ... , ... , ... , ...

[Total 1 mark]

4 Esther has three number cards. GRADE 2

–4	3	5

She is going to use the numbers to make a new number.
She can use the operations +, –, ×, ÷ and brackets.
What is the largest number she can make?

.....

[Total 3 marks]

Score: ____ / 8

Prime Numbers

1 Circle all the prime numbers in the list below. GRADE 3

27 29 31 33 35 37 39

[Total 2 marks]

2 Write down **one** prime number that lies between each of the following pairs of numbers: GRADE 3

a) 45 and 55

.....

[1]

b) 62 and 72

.....

[1]

[Total 2 marks]

3 Look at the list of numbers below. GRADE 3

1 7 11 12 15 21

a) Write down a number from the list which is a prime number.

.....

[1]

b) Write down two numbers from the list whose sum is a prime number.

..... and .....

[1]

[Total 2 marks]

4 Jack says, "there are no prime numbers between 100 and 110."
Is he correct? Give evidence for your answer. GRADE 3

[Total 2 marks]

5 Jay thinks of a prime number. The sum of its digits is one more than a square number. GRADE 3

Write down one number Jay could be thinking of.

.....

[Total 2 marks]

Score: ☐ / **10**

Multiples, Factors and Prime Factors

1 Look at the list of numbers below. (GRADE 3)

80 66 64 72 62 74

a) Write down a number from the list that is a multiple of 12.

.....
[1]

b) Write down a number from the list that is a factor of 128.

.....
[1]

c) Write down a number from the list that is a multiple of 5 and a multiple of 4.

.....
[1]

[Total 3 marks]

2 Write down: (GRADE 3)

a) **all** the factors of 28,

.....
[2]

b) all the multiples of 8 which appear in the list below.

55 56 57 58 59 60 61 62 63 64 65

.....
[1]

[Total 3 marks]

3

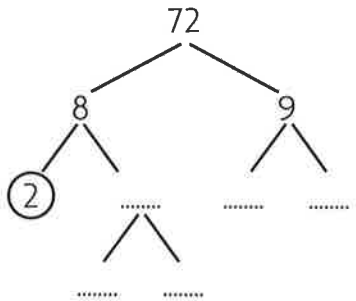

Write 72 as a product of its prime factors. (GRADE 4)

Make sure your answer only uses prime numbers. Multiply them all together to check you get the number you started with.

72 = 2 × ..... × ..... × ..... × .....

.....
[Total 2 marks]

Score: ____ / **8**

LCM and HCF

1 Find: GRADE 3

a) the lowest common multiple of 15 and 20,

.....

[2 mark]

b) the highest common factor of 42 and 70.

.....

[2 mark]

[Total 4 marks]

2 $P = 3^7 \times 11^2$ and $Q = 3^4 \times 7^3 \times 11$. GRADE 5

Write as the product of prime factors:

a) the LCM of P and Q,

.....

[1 mark]

b) the HCF of P and Q.

.....

[1 mark]

[Total 2 marks]

3 Phil is making jam. GRADE 5

He needs to buy mini jam jars which come in packs of 12, lids which come in packs of 16 and labels which come in packs of 36. He doesn't want to have any items left over.

Find the smallest number of packs of each item he can buy.

Multiples of 12 are: 12, 24, ..., ..., ..., ..., ..., ..., ..., ..., ..., ..., ...
Multiples of 16 are: 16, 32, ..., ..., ..., ..., ..., ..., ...
Multiples of 36 are: 36, 72, ..., ..., ..., ..., ..., ...

The LCM of 12, 16 and 36 is ....., which is the minimum number of each item he needs.
The minimum number of packs of jars he needs is ..... ÷ ..... = ... packs
The minimum number of packs of lids he needs is ..... ÷ ..... = ... packs
The minimum number of packs of labels he needs is ..... ÷ ..... = ... packs

..... packs of jars, ... packs of lids and ..... packs of labels

[Total 3 marks]

Score: ☐ / 9

Fractions

1 Find: GRADE 2

a) $\frac{3}{5}$ of 60,

.....

[2]

b) 15 out of 40 as a fraction in its simplest form.

.....

[2]

[Total 4 marks]

2 Work out the following: GRADE 3

a) $\frac{1}{2} \times \frac{1}{6}$ $\quad \frac{1}{2} \times \frac{1}{6} = \frac{\ldots\ldots \times \ldots\ldots}{\ldots\ldots \times \ldots\ldots} = \frac{\ldots\ldots}{\ldots\ldots}$

.....

[1]

b) $\frac{2}{3} \div \frac{3}{5}$ $\quad \frac{2}{3} \div \frac{3}{5} = \frac{2}{3} \times \frac{\ldots\ldots}{\ldots\ldots} = \frac{\ldots\ldots \times \ldots\ldots}{\ldots\ldots \times \ldots\ldots} = \frac{\ldots\ldots}{\ldots\ldots}$

.....

[2]

[Total 3 marks]

3 Which of these fractions is closest to 1? GRADE 3

$\frac{5}{6}$ $\quad \frac{3}{4}$ $\quad \frac{7}{8}$

.....

[Total 1 mark]

4

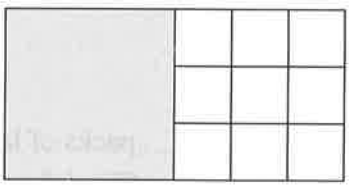

Half of the rectangle shown is shaded. The other half is split into 9 equal squares.
Aito says, "If I shade two more squares, $\frac{1}{2} + \frac{2}{18} = \frac{3}{20}$ of the rectangle will be shaded." GRADE 4
How can you tell, without doing the calculation, that Aito is wrong?

[Total 1 mark]

5 The number of people at last Saturday's Norchester City game was 12 400. Season ticket holders made up $\frac{3}{8}$ of the crowd. How many season ticket holders were there?

.....

[Total 2 marks]

6 Francis owns all the shares of his company.
He sells $\frac{2}{15}$ of the shares to Spencer and $\frac{5}{12}$ of the shares to Jamie.

What fraction of the shares does Francis still own? Give your answer in its simplest form.

.....

[Total 3 marks]

7

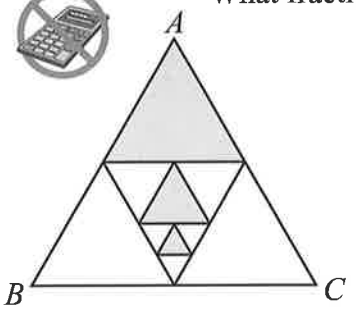

ABC is an equilateral triangle. It has been divided into smaller equilateral triangles as shown below.

What fraction of triangle *ABC* is shaded?

Find the shaded amounts separately then add them up

.....

[Total 3 marks]

8 A factory buys 25 tonnes of flour. $17\frac{1}{2}$ tonnes of the flour is used to make scones. $\frac{1}{5}$ of the scones are cheese scones.

What fraction of the total amount of flour is used to make cheese scones?

.....

[Total 2 marks]

9 Work out the following, giving your answers as mixed numbers in their simplest form: (GRADE 4)

a) $1\frac{1}{8} \times 2\frac{2}{5}$

.....

[3]

b) $1\frac{3}{4} \div \frac{7}{9}$

.....

[3]

[Total 6 marks]

10 Scott and his 4 friends eat $\frac{5}{6}$ of a pizza each. Pizzas cost £4.50 each, or 2 for £7. (GRADE 4)

What is the minimum amount they will have to spend on pizzas?

£ .....

[Total 3 marks]

11 Mr Fletcher owns 36 acres of land. He uses $\frac{5}{12}$ of his land for wheat, $\frac{1}{3}$ for cows and $\frac{1}{6}$ for pigs. The remaining $\frac{1}{12}$ of the land is taken up by a farmhouse and garden. (GRADE 5)

Each acre of land used for wheat, cows or pigs costs £400 per year.
An acre used for wheat makes £1100 per year.
An acre used for cows makes £1450 per year.
An acre used for pigs makes £1250 per year.

Work out Mr Fletcher's total profit per year.

£ .....

[Total 4 marks]

Score: ☐ / **32**

Fractions, Decimals and Percentages

1 Convert each of the following: GRADE 3

a) $\frac{3}{4}$ to a decimal,

.....

[1]

b) 0.06 to a percentage.

.....%

[1]

[Total 2 marks]

2 Circle the value of the digit 6 in the number 4.961. GRADE 3

$\frac{6}{10}$ 6 $\frac{6}{100}$ $\frac{1}{60}$ $\frac{6}{1000}$

[Total 1 mark]

3 Write the following in order of size, starting with the smallest. GRADE 3

Start by writing all the numbers as decimals.

65% $\frac{2}{3}$ 0.065 $\frac{33}{50}$

....., ..., ..., ...

[Total 2 marks]

4 Samuel, Eli, Robert and Jenny split the bill at a restaurant. Samuel pays $\frac{1}{4}$ of the bill and Eli and Robert each pay 20% of the bill. Jenny pays £17.50. GRADE 4

How much was the bill in total?

£ .....

[Total 4 marks]

Score: ☐ / **9**

Rounding

1 Round the following to the given degree of accuracy. (GRADE 2)

a) Josh has 123 people coming to his party.
Write this number to the nearest 10.

.....
[1]

b) The attendance at a football match was 2568 people.
What is this to the nearest hundred?

.....
[1]

c) The population of Ulverpool is 452 529.
Round this to the nearest 100 000.

.....
[1]

[Total 3 marks]

2 The distance between two stars is 428.6237 light years. (GRADE 3)

a) Round this distance to one decimal place.

..... light years
[1]

b) Round this distance to 2 significant figures.

..... light years
[1]

[Total 2 marks]

3 Use your calculator to find: (GRADE 4)

$$\frac{4.32^2 - \sqrt{13.4}}{16.3 + 2.19}$$

Give your answer to 3 significant figures.

.....
[Total 2 marks]

4 A number rounded to the nearest whole number is 122. (GRADE 5)

What is the smallest possible value of the number?

.....
[Total 1 mark]

Score: ☐ / **8**

Estimating and Error

1

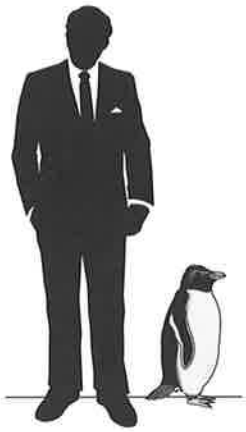

The man in this picture is 180 cm tall. GRADE 1

Use this information to estimate the height of the penguin.

..... cm

[Total 2 marks]

2

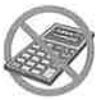

A stall sells paperback and hardback books. Paperback books cost £4.95 and hardback books cost £11. One Saturday, the stall sells 28 paperback and 19 hardback books. GRADE 4

a) Find an estimate for the amount of money the stall made that day.
Show all your working.

£ .....

[2]

b) The actual amount the stall made was £347.60.
Do you think your estimate was sensible? Explain your answer.

.....

.....

[1]

[Total 3 marks]

3 There are 1750 green pens in a warehouse. Each pen weighs 12 g. GRADE 4

a) Find an estimate for the weight of all the green pens in the warehouse. Give your answer in kg.

..... kg

[2]

b) Could an average person lift all the green pens in the warehouse? Explain your answer.

.....

.....

[1]

[Total 3 marks]

4

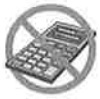

Estimate the value of $\frac{12.2 \times 1.86}{0.19}$ GRADE 4

You should start by rounding each number to an easier one.

.....

[Total 2 marks]

5 Joseph is weighing himself. His scales give his weight to the nearest kilogram. GRADE 5

According to his scales, Joseph is 57 kg.
What are the minimum and maximum weights that he could be?

Minimum weight: ..... kg

Maximum weight: ..... kg

[Total 2 marks]

6 The numbers a and b below have been rounded to 1 decimal place. GRADE 5
Write down the error interval for each of the numbers.

a) $a = 3.8$

Smallest possible value of a = 3.8 − ..... = ...

Largest possible value of a = 3.8 + ... = ...

So error interval is: ..... ≤ a < .....

.....

[2]

b) $b = 100.0$

.....

[2]

[Total 4 marks]

Exam Practice Tip

Finding minimum and maximum values can be a bit tricky, as the amount you have to add and subtract changes depending on what the number's been rounded to. Remember, you always add and subtract half of the rounding unit (so if you were rounding to the nearest 10, the rounding unit is 10 ÷ 2 = 5).

Score

16

Powers and Roots

1 Use your calculator to find the following:

a) 8.7^3 (GRADE 2)

.....

[1]

b) $\sqrt[4]{1296}$ (GRADE 2)

.....

[1]

c) 4^{-2} (GRADE 4)

.....

[1]

[Total 3 marks]

2 A square has an area of 6.25 cm². Find the length of one side of the square. (GRADE 3)

..... cm

[Total 1 mark]

3

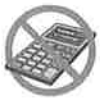

Simplify the expression $\frac{3^4 \times 3^7}{3^6}$. Leave your answer in index form. (GRADE 5)

.....

[Total 2 marks]

4

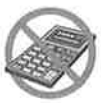

Work out the value of:

a) $6^5 \div 6^3$ (GRADE 4)

.....

[1]

b) $(2^4 \times 2^7) \div (2^3 \times 2^2)^2$ (GRADE 5)

$(2^4 \times 2^7) = 2^{(\ldots + \ldots)} = 2^{\ldots}$

$(2^3 \times 2^2) = 2^{(\ldots + \ldots)} = 2^{\ldots}$, so $(2^3 \times 2^2)^2 = (2^{\ldots})^2 = 2^{\ldots}$

So $(2^4 \times 2^7) \div (2^3 \times 2^2)^2 = 2^{\ldots} \div 2^{\ldots} = 2^{\ldots} = \ldots\ldots$

.....

[2]

[Total 3 marks]

Score: ☐ / 9

Standard Form

1 $A = 4.834 \times 10^9$, $B = 2.4 \times 10^5$, $C = 5.21 \times 10^3$ GRADE 4

a) Write A as an ordinary number.

.....
[1]

b) Put A, B and C in order from smallest to largest.

....., ..., ...
[1]

[Total 2 marks]

2 The table on the right shows the masses of four different particles. GRADE 5

a) Which particle is the heaviest?

.....
[1]

Particle	Mass (g)
Particle A	2.1×10^{-7}
Particle B	8.6×10^{-8}
Particle C	1.4×10^{-6}
Particle D	3.2×10^{-7}

b) What is the mass of particle C?
Give your answer as an ordinary number.

..... g
[1]

c) How much more does particle D weigh than particle A?
Give your answer in standard form.

..... g
[2]

[Total 4 marks]

3 Light travels at approximately 2×10^5 miles per second.
The distance from the Earth to the Sun is approximately 9×10^7 miles. GRADE 5

How long will it take light to travel this distance?

..... seconds
[Total 2 marks]

Score: ☐ / **8**

Algebra — Simplifying

1 Circle the simplified version of $4s - 3s + 9s$. GRADE 2

$16s$ $12s$ $10s$ $-8s$ $11s$

[Total 1 mark]

2 Select the correct words from the box to complete the sentence below. GRADE 2

root	identity	factor	equation
term	multiple	expression	

$3x$ is a ..... in the ..... $3x + 4y + 7$.

[Total 2 marks]

3 Simplify the following. GRADE 2

a) $p + p + p + p$

.....

[1]

b) $m + 3m - 2m$

.....

[1]

c) $7r - 2p - 4r + 6p$

.....

[2]

[Total 4 marks]

4 Write the following in their simplest form. GRADE 2

a) $5pq + pq - 2pq$

.....

[1]

b) $2x^2 + 8x - 4x - x^2$

.....

[2]

[Total 3 marks]

Score: ☐ / **10**

Algebra — Multiplying and Brackets

1 Simplify the following: GRADE 3

a) $w \times w \times w \times w \times w$

.....

[1]

b) $2a \times 5b$

.....

[1]

c) $8a^2 \div 4a$

.....

[1]

[Total 3 marks]

2 Expand and simplify where possible. GRADE 3

a) $3(x - 1) + 5(x + 2)$

.....

[2]

b) $4a(a + 2b)$

.....

[1]

c) $9 - 3(x + 2)$

.....

[2]

[Total 5 marks]

3

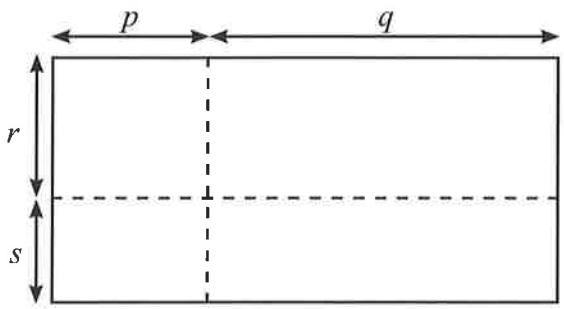

On the diagram below, shade the area represented by $pr + qs$. GRADE 3

[Total 1 mark]

4 Show that $5(p + 6) - 2(p + 10) = 3p + 10$. (GRADE 3)

Expand the brackets on the LHS and simplify — remember that you're aiming for the RHS.

[Total 2 marks]

5 Expand and simplify the following:

a) $(x + 2)(x + 4)$ (GRADE 4)

.....

[2]

b) $(y + 3)(y - 3)$ (GRADE 4)

.....

[2]

c) $(2z - 1)(z - 5)$ (GRADE 5)

.....

[2]

[Total 6 marks]

6 Expand and simplify the following:

a) $(a - 7)^2$ (GRADE 4)

.....

[2]

b) $(3b + 2)^2$ (GRADE 5)

.....

[2]

[Total 4 marks]

Exam Practice Tip

When you're multiplying out two brackets, just remember to multiply everything in the first bracket by everything in the second bracket. And if you have a squared bracket, always always always write it out as two brackets first — otherwise you're more likely to make a mistake and lose marks.

Score

21

Factorising

1 Factorise the expression below. GRADE 4

$6x + 3$

.....

[Total 1 mark]

2 Factorise the following expressions fully. GRADE 4

The phrase 'factorise fully' is often a hint that there's more than one factor to be taken outside the bracket.

a) $7y - 21y^2$

$7y - 21y^2 = 7(\ldots\ldots - \ldots\ldots)$

$= 7\ldots\ldots(\ldots\ldots - \ldots\ldots)$

.....

[2]

b) $4x^2 + 6xy$

.....

[2]

[Total 4 marks]

3 Factorise the following expressions. GRADE 5

Use the difference of two squares for expressions like $a^2 - b^2$.

a) $x^2 - 49$

.....

[2]

b) $9x^2 - 100$

.....

[2]

c) $y^2 - m^2$

.....

[2]

[Total 6 marks]

Exam Practice Tip

In the exam, you can check that you've factorised an expression properly by expanding the brackets back out. You should get the same expression that you started with. If you don't then something must have gone wrong somewhere down the line and you'll need to give it another go. Sorry about that.

Score

11

Solving Equations

1 Solve these equations for x. (GRADE 2)

a) $x + 3 = 12$

$x =$ .....

[1]

b) $6x = 24$

$x =$ .....

[1]

c) $\frac{x}{5} = 4$

$x =$ .....

[1]

[Total 3 marks]

2

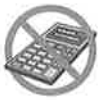

Solve the equations below. (GRADE 3)

a) $p - 11 = -7$

$p =$ .....

[1]

b) $2y - 5 = 9$

$y =$ .....

[2]

c) $3z + 2 = z + 15$

$z =$ .....

[2]

[Total 5 marks]

3 Solve the following equations. (GRADE 3)

a) $40 - 3x = 17x$

$x =$ .....

[2]

b) $2y - 5 = 3y - 12$

$y =$ .....

[2]

[Total 4 marks]

4

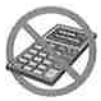

Find the solution to each of the following equations. (GRADE 4)

a) $3(a + 2) = 15$

$a =$ .....

[3]

b) $5(2b - 1) = 4(3b - 2)$

$b =$ .....

[3]

[Total 6 marks]

5 Solve the equation $(x + 2)(x - 4) = (x - 2)(x + 1)$. (GRADE 5)

Start by expanding the brackets on both sides of the equation.

$x =$ .....

[Total 4 marks]

6 Solve the equation $6w^2 = 600$. (GRADE 5)

$6w^2 = 600$

$w^2 =$ .....

$w = \pm\sqrt{}$

$w = \pm$ .....

$w =$ .....

[Total 3 marks]

Exam Practice Tip

It's a good idea to check your solution by substituting it back into the equation and checking that everything works out properly. It certainly beats sitting and twiddling your thumbs or counting sheep for the last few minutes of your exam. And if you have 'something' squared, don't forget the ± when you're solving it.

Score

25

Expressions, Formulas and Functions

1 $S = 4m^2 + 2.5n$ GRADE 2

a) Calculate the value of S when $m = 2$ and $n = 10$.

S = (4 × ..... × .....) + (2.5 × .....)
S = ... + ...
S = ...

.....

[2]

b) Calculate the value of S when $m = 6.5$ and $n = 4$.

.....

[2]

[Total 4 marks]

2 Select the correct words from the box to complete the statements below. GRADE 2

a formula	an equation	an expression	a function

a) $4q - 5$ is .....

[1]

b) $x^2 + 3x = 0$ is .....

[1]

[Total 2 marks]

3 The function machine below shows the function 'add 7 and divide by 5'. GRADE 2

$$x \longrightarrow \boxed{+7} \longrightarrow \boxed{\div 5} \longrightarrow y$$

a) Find the value of y when $x = 23$.

$y =$ .....

[1]

b) Find the value of x when $y = 3$.

$x =$ .....

[2]

[Total 3 marks]

Score: ☐ / **9**

Equations from Words and Diagrams

1 To convert kilometres into miles, Tasmin says that you divide the number of kilometres by 8 and multiply the answer by 5. (GRADE 3)

a) Write this rule as a formula.
Use k to represent the number of kilometres and m to represent the number of miles.

.....
[2]

b) Use your formula to convert 110 kilometres into miles.

..... miles
[2]

[Total 4 marks]

2 Nancy, Chetna and Norman are baking cakes for a cake stall. Chetna bakes twice as many cakes as Nancy and Norman bakes 12 more cakes than Chetna. They bake 72 cakes in total. (GRADE 4)

How many cakes does each person bake?

Nancy: ..... , Chetna: ..... , Norman: .....
[Total 4 marks]

3

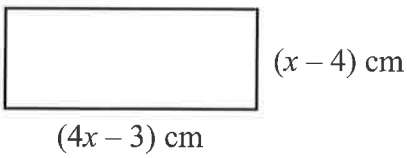

Look at the rectangle below.

Not drawn to scale

a) Write a formula for P, the perimeter of the rectangle, in terms of x. (GRADE 3)

$P =$ ..... cm
[2]

b) The perimeter of the rectangle is 36 cm. Find the value of x. (GRADE 4)

$x =$ .....
[2]

[Total 4 marks]

4 Jessica and Ricardo each think of a positive number.

a) Jessica squares her number, then subtracts 7. The result is 57.
What number is Jessica thinking of?

.....
[2]

b) Ricardo square roots his number, then adds 13. The result is 18.
What number is Ricardo thinking of?

.....
[2]

[Total 4 marks]

5

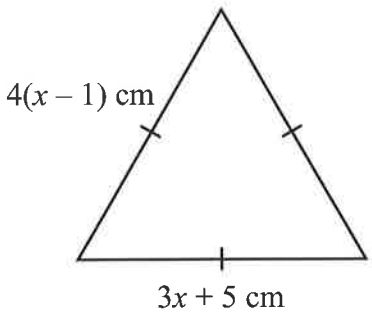

Find the length of one side of the equilateral triangle below.

..... cm
[Total 3 marks]

6 Peter, Cassie and Lisa are running a long-distance relay race.
Cassie takes 2 minutes longer than Peter to run her section of the race, and Lisa is 4 minutes quicker than Peter. Their total time for the race is 43 minutes.

How long does each person take?

Hint: call Peter's time t, then find expressions for Cassie and Lisa's times in terms of t.

Peter: ..... mins, Cassie: ..... mins, Lisa: ..... mins
[Total 3 marks]

7 At a football match between Redwood Rovers and Whitewater Wanderers, there were three times as many Redwood fans as Whitewater fans. The difference between the number of fans for each team was 7000.

How many fans were there in total?

.....

[Total 3 marks]

8

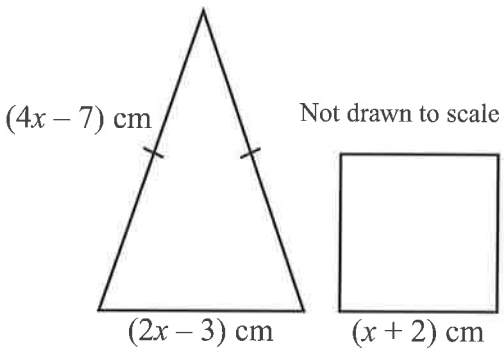

The perimeter of the isosceles triangle below is double the perimeter of the square. Find the length of the base of the triangle.

..... cm

[Total 4 marks]

9 Three positive whole numbers have a sum of 25. The largest number is a multiple of 4, and the middle number is four times the smallest. What are the three numbers?

Call the largest number x and the smallest number y.

Then the middle number = ... × ..... = ...

So the sum of the three numbers = ... + ... + ... = ... + ...

So ..... + ... = 25

Now find x: multiples of 4 = ..., ..., ..., ..., ..., ...

25 – x needs to give a multiple of 5, so x = ...

You could use trial and error to find numbers that work.

Then ..... + ... = 25

..... = ...

..... = ...

....., ..., ...

[Total 3 marks]

Score: ☐ / 32

Rearranging Formulas

1 The formula $v = u + at$ can be used to calculate the speed of a car. GRADE 4

a) Rearrange the formula to make u the subject.

.....

[1]

b) Rearrange the formula to make t the subject.

.....

[2]

[Total 3 marks]

2 Rearrange the formula $\frac{a+2}{3} = b - 1$ to make a the subject. GRADE 4

.....

[Total 2 marks]

3 Rearrange the formula $x = y^2 - 7$ to make y the subject. GRADE 5

Don't forget that a square root has two values — one positive and one negative.

.....

[Total 2 marks]

4 Rearrange the formula $u = 2 + \frac{1}{w}$ to make w the subject. GRADE 5

$u = 2 + \frac{1}{w}$

$u - \ldots\ldots\ldots\ldots = \frac{1}{w}$

$\ldots\ldots\ldots\ldots(\ldots\ldots\ldots\ldots - \ldots\ldots\ldots\ldots) = \ldots\ldots\ldots\ldots$

$\ldots\ldots\ldots\ldots = \frac{\ldots\ldots\ldots\ldots}{\ldots\ldots\ldots\ldots}$

.....

[Total 3 marks]

Score: ☐ / **10**

Sequences

1

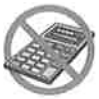

Here are the first four terms of an arithmetic sequence. GRADE 3

4 12 20 28

a) Write down the next two terms in the sequence.

..... and .....

[1]

b) The 25th term in the sequence is 196. Write down the 23rd term in the sequence.

.....

[1]

c) Thomas says that the 12th term is 90. Explain why he is incorrect.

.....

.....

[2]

[Total 4 marks]

2

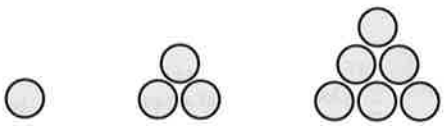

The patterns in the sequence below represent the first three triangle numbers. GRADE 3

a) Draw the next pattern in the sequence.

[1]

b) How many circles are in the tenth pattern in the sequence?
Give a reason for your answer.

.....

.....

[2]

[Total 3 marks]

3 To find the next term in the sequence below, you add together the two previous terms. GRADE 4

Fill in the gaps to complete the sequence.

3	.....	7	.....	.....	29

[Total 2 marks]

4 The first four terms in a sequence are 2, 9, 16, 23, … (GRADE 4)

a) Find the *n*th term of the sequence.

2 9 16 23

The common difference is ....., so .....n is in the formula.

....

n = 1 2 ....

.....n = ...

You have to subtract ..... to get to the term.

nth term = ...

So the expression for the nth term is ..... – .....

.....

[2]

b) What is the 30th term of the sequence?

.....

[1]

c) Is 55 a term in this sequence? Explain your answer.

.....

.....

[2]

[Total 5 marks]

5 A quadratic sequence starts 2, 6, 12, 20, … (GRADE 4)

Find the next term in the sequence.

Find the pattern in the differences between each pair of terms and use this to find the next term.

.....

[Total 2 marks]

6 The *n*th term of a sequence is given by the rule $3n - 10$.
Two consecutive terms in the sequence have a sum of 1. (GRADE 5)

What are the two terms?

The two consecutive terms will be the nth term and the (n + 1)th term. Use the rule for the nth term to find expressions for them.

..... , ...

[Total 4 marks]

Score: ☐ / **20**

Inequalities

1

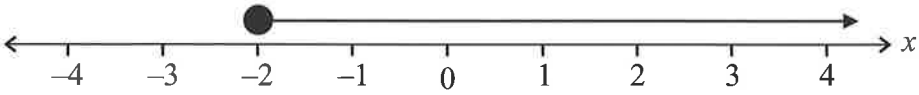

Write down the inequality shown on the number line below. GRADE 3

.....

[Total 1 mark]

2 n is an integer. List all the possible values of n that satisfy the inequality $-3 \leq n < 2$. GRADE 3

.....

[Total 2 marks]

3 p and q are integers. $p \leq 45$ and $q > 25$. GRADE 4

What is the largest possible value of $p - q$?

.....

[Total 2 marks]

4 Solve the following inequalities. GRADE 5

a) $2p > 4$

.....

[1]

b) $4q - 5 < 23$

.....

[2]

c) $4r - 2 \geq 6r + 5$

.....

[2]

[Total 5 marks]

Score: ☐ / **10**

Quadratic Equations

1 Fully factorise the expression $x^2 + 9x + 18$. GRADE 5

.....

[Total 2 marks]

2 Fully factorise the expression $y^2 - 4y - 5$. GRADE 5

$y^2 - 4y - 5 = (y + \text{.....})(y - \text{.....})$

.....

[Total 2 marks]

3 Fully factorise the expression $x^2 + 4x - 32$. GRADE 5

.....

[Total 2 marks]

4 The equation $x^2 - 9x + 20 = 0$ is an example of a quadratic equation. GRADE 5

a) Fully factorise the expression $x^2 - 9x + 20$.

.....

[2]

b) Use your answer to part a) to solve the equation $x^2 - 9x + 20 = 0$.

$x =$ ..... or $x =$ .....

[1]

[Total 3 marks]

5 Solve the equation $x^2 + 4x - 12 = 0$. GRADE 5

$x =$ ..... or $x =$ .....

[Total 3 marks]

Score: ☐ / **12**

Simultaneous Equations

1 Solve this pair of simultaneous equations. (GRADE 5)

$4x + 3y = 16$
$4x + 2y = 12$

$x =$ ..... $y =$ .....

[Total 2 marks]

2 Solve this pair of simultaneous equations. (GRADE 5)

$3x + 4y = 26$
$2x + 2y = 14$

$2x + 2y = 14 \xrightarrow{\times 2} 4x +$ ..... $=$ .....

$- \; 3x + 4y = 26$

$x =$ .....

..... $+ 4y = 26$

$4y = 26 -$ ..... $=$ .....

$y =$ .....

$x =$ ..... $y =$ .....

[Total 3 marks]

3 Solve this pair of simultaneous equations. (GRADE 5)

$x + 3y = 11$
$3x + y = 9$

$x =$ ..... $y =$ .....

[Total 3 marks]

4 Solve this pair of simultaneous equations. (GRADE 5)

$2x + 3y = 12$
$5x + 4y = 9$

$x =$ ..... $y =$ .....

[Total 4 marks]

Exam Practice Tip

Watch out — you might not actually be told they're simultaneous equations in the exam. But if you're told to solve two equations that look like the ones on this page (i.e. something x + something y = a number), you can be pretty sure you have to solve them simultaneously — you need to find values for x and y.

Score

12

Proof

1 For each statement below, write down an example to show that the statement is incorrect. GRADE 4

a) There are no factors of 48 between 15 and 20.

.....

[1]

b) The sum of two square numbers is always odd.

.....

[1]

c) All numbers that end in an 8 are multiples of either 4, 6 or 8.

.....

[1]

[Total 3 marks]

2 Kit says "If I multiply any odd number by 3, the result is a multiple of 9." GRADE 5

Show that Kit is wrong.

[Total 1 mark]

3 Prove that $(x + 2)^2 + (x - 2)^2 = 2(x^2 + 4)$ for all values of x. GRADE 5

Start with the left-hand side and rearrange it until you get the right-hand side.

[Total 3 marks]

4 q is a whole number. Show that $2(18 + 3q) + 3(3 + q)$ is a multiple of 9. GRADE 5

[Total 3 marks]

Score: ☐ / **10**

Coordinates and Midpoints

1

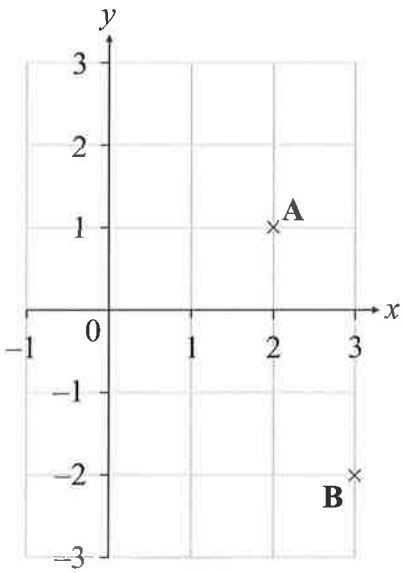

Two points have been plotted on the grid below. They are labelled **A** and **B**. GRADE 1

a) Give the coordinates of point **A**.

(....., ...)
[1]

b) Give the coordinates of point **B**.

(....., ...)
[1]

c) Point **C** has the coordinates (1, –1).
Mark this point on the grid on the left using a cross (×) and label it **C**.

[1]

[Total 3 marks]

2

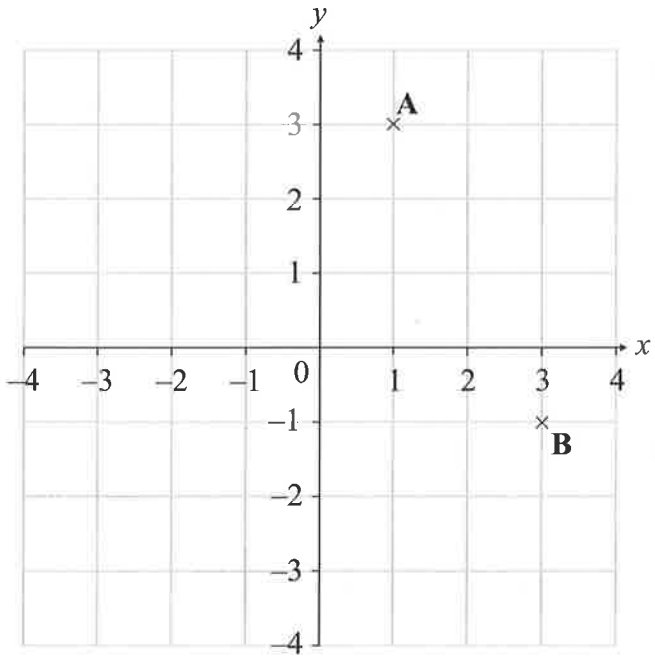

Points **A** and **B** have been plotted on the grid below. GRADE 4

a) Write down the coordinates of the midpoint of the line segment **AB**.

$$\left(\frac{1 + \text{.....}}{2}, \frac{\text{.....} + \text{.....}}{\text{.....}}\right) = (\text{.....}, \text{.....})$$

(....., ...)
[2]

b) Point **C** has the coordinates (0, –1).
Given that line **AB** and line **CD** have the same midpoint, find the coordinates of point **D**.

(....., ...)
[2]

[Total 4 marks]

Score: ☐ / 7

Straight-Line Graphs

1

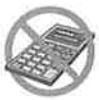

Use the grid for the questions below. GRADE 3

a) Draw and label the following lines.

$y = 3$

$x = -2$

$y = x$

[3]

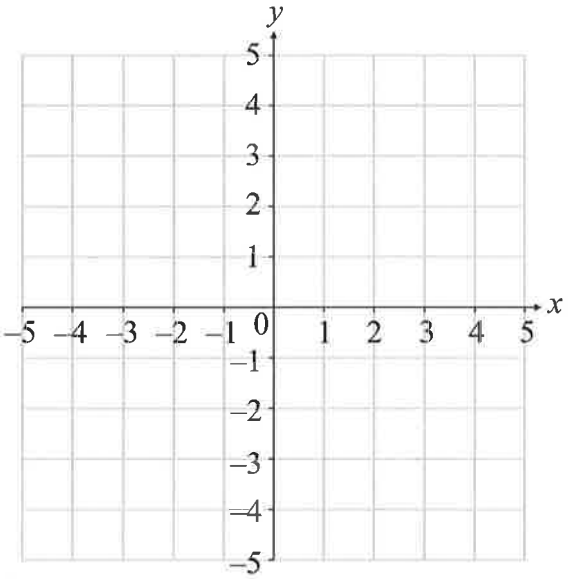

b) What are the coordinates of the point where the lines $y = 3$ and $y = x$ meet?

(....., ...)

[1]

[Total 4 marks]

2

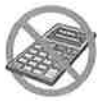

Answer each question below. GRADE 3

a) Complete this table of values for the equation $y = 3x - 2$.

x	–2	–1	0	1	2
y		–5			

[2]

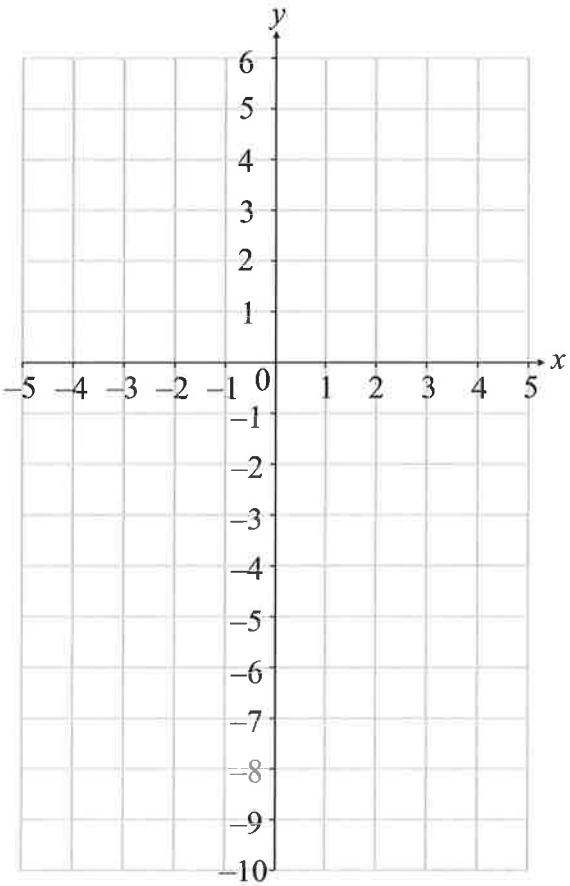

b) Use your table of values to plot the graph of $y = 3x - 2$ on the grid.

[2]

c) On the same grid, plot the graph of $y = -2x + 2$ from $x = -2$ to $x = 2$.

In the exam, you might not always be given a table of values to help you plot a graph — but it's a good idea to draw your own.

[3]

[Total 7 marks]

3

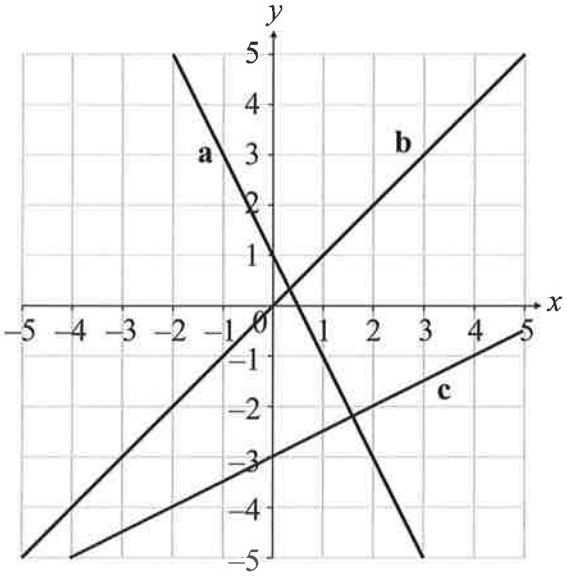

The graph below shows 3 lines — **a**, **b** and **c**. GRADE 3

For each line, circle the correct gradient.

a) **a**

2 $\quad -\frac{1}{2} \quad \frac{1}{2} \quad -2$

[1]

b) **b**

$-1 \quad \frac{1}{3} \quad 0 \quad 1$

[1]

c) **c**

$5 \quad \frac{1}{2} \quad -3 \quad -2$

[1]

[Total 3 marks]

4

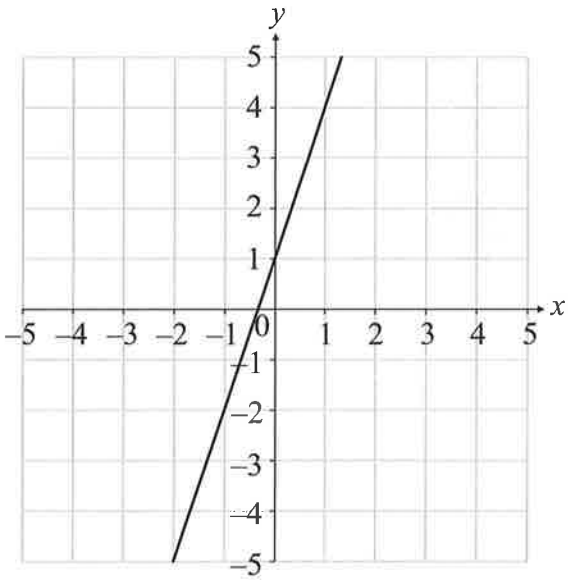

Look at the graph on the right. GRADE 4

Find the equation of the straight line.
Give your answer in the form $y = mx + c$.

.....

[Total 3 marks]

5 Use the grid for the questions below. GRADE 4

a) Draw the line $y = x + 1$.

[2]

b)

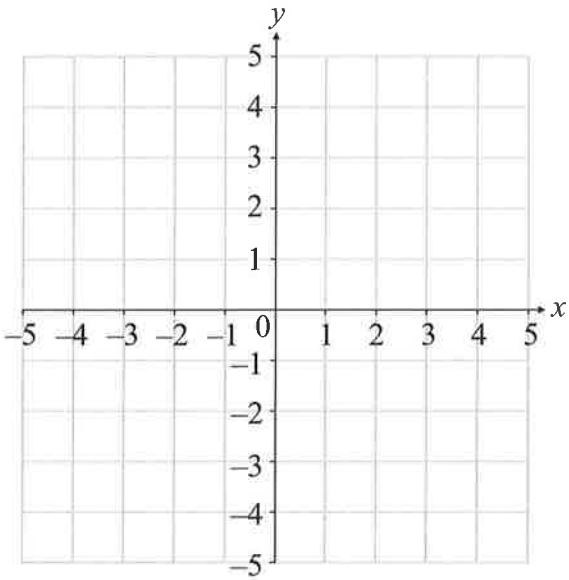

By drawing a second line, find the equation of the line parallel to $y = x + 1$ which passes through the point (2, 1).

.....

[2]

[Total 4 marks]

6 $y = 4x - 3$ is the equation of a straight line. GRADE 5

Find the equation of the line parallel to $y = 4x - 3$ that passes through the point $(-1, 0)$.

.....

[Total 3 marks]

7

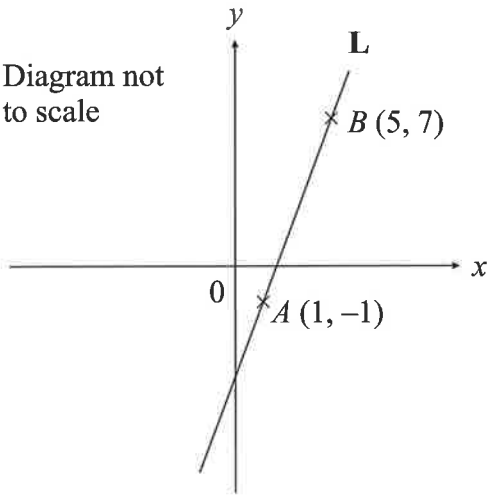

Diagram not to scale

Line **L** passes through the points A $(1, -1)$ and B $(5, 7)$, as shown below. GRADE 5

a) Find the equation of line **L**.

$$\text{Gradient} = \frac{\text{change in } y}{\text{change in } x}$$

$$= \frac{\ldots\ldots - \ldots\ldots}{\ldots\ldots - \ldots\ldots} = \ldots\ldots$$

Use point A to find c:

$y = \ldots\ldots x + c$

$\ldots\ldots = (\ldots\ldots \times \ldots\ldots) + c$

$c = \ldots\ldots$

So $y = \ldots\ldots$

.....

[4]

b) A second line is drawn from the origin to the point (4, 6).
Is this line parallel to **L**? Give a reason for your answer.

.....

.....

[2]

[Total 6 marks]

Score: $\frac{\square}{30}$

Quadratic and Harder Graphs

1

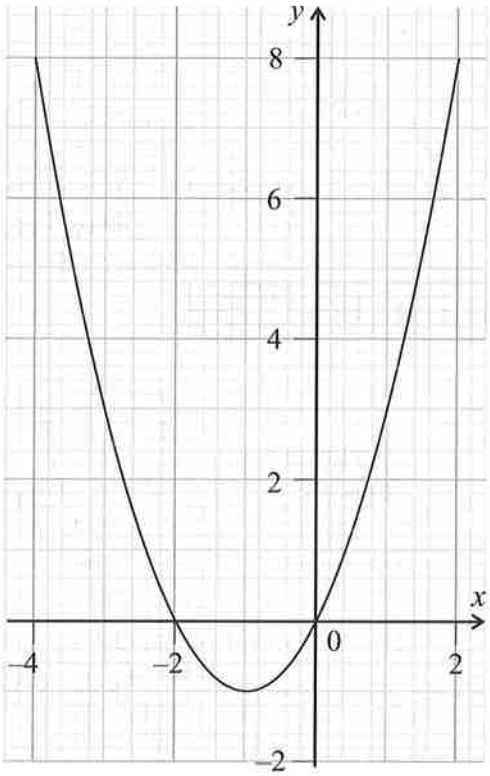

The graph of $y = x^2 + 2x + c$ is shown below. GRADE 5

a) Circle the correct value of c.

–2 1 0 –1 –4

[1]

b) Circle both solutions of $x^2 + 2x = 0$.

–1 –2 3 0 1

[1]

c) Write down the coordinates of the turning point of the curve.

(....., ...)

[1]

[Total 3 marks]

2

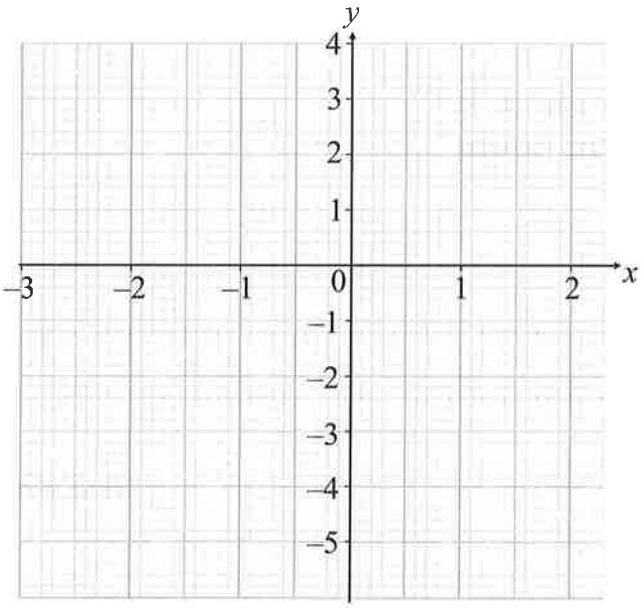

A table of values for $y = x^2 - 5$ is shown below. GRADE 5

x	–3	–2	–1	0	1	2
y	4	–1	–4	–5	–4	–1

a) Draw the graph of $y = x^2 - 5$ on the grid.

[2]

b) Use your graph to estimate the negative root of the equation $x^2 - 5 = 0$.
Give your answer to 1 decimal place.

This quadratic equation has two roots. Make sure you choose the one you're asked for.

$x =$ .....

[1]

[Total 3 marks]

3 Sketch the following graphs on the axes below. Label the points where they intersect the axes.

a)

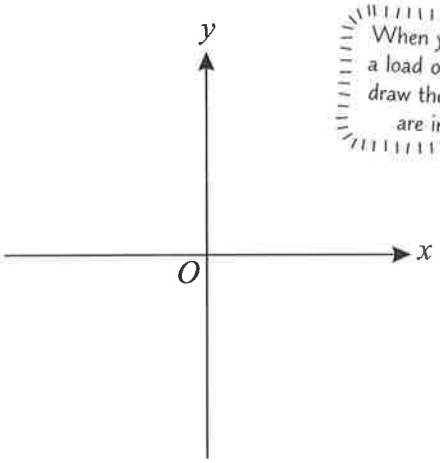

$y = -x^2$

When you're sketching a graph you don't need to plot a load of points first — just think about the curve, and draw the general shape. As long as the important bits are in the right place, you should get the marks.

[2]

b)

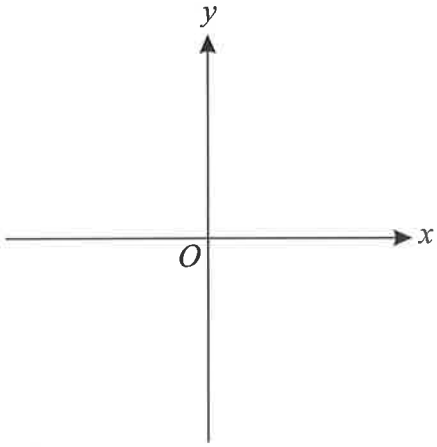

$y = x^3$

[2]
[Total 4 marks]

4

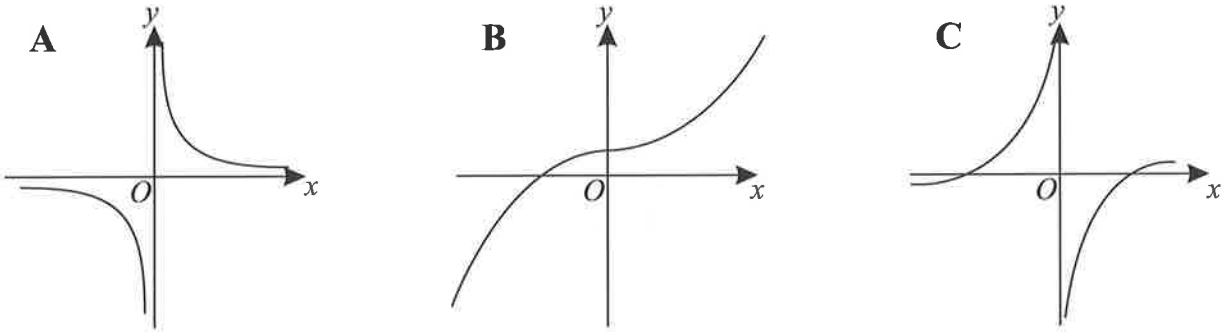

Sketches of different graphs are shown below.

Write down the letter of the graph which shows $y = \frac{1}{x}$.

.....

[Total 1 mark]

Score: ____ / **11**

Solving Equations Using Graphs

1

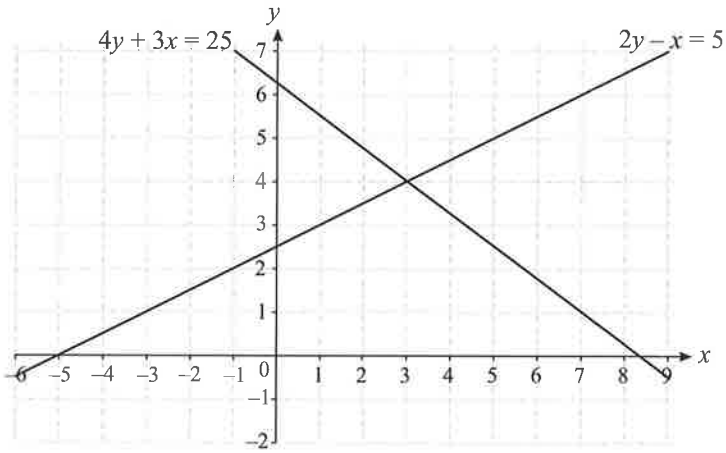

The diagram below shows graphs of $2y - x = 5$ and $4y + 3x = 25$.

Use the diagram to solve these simultaneous equations:

$2y - x = 5$
$4y + 3x = 25$

$x =$ ..... $y =$ .....

[Total 1 mark]

2 The diagram below shows the lines $y = x + 1$ and $y = 4 - 2x$.

a) Use the diagram to solve $x + 1 = 4 - 2x$

$x =$ .....

[1]

b)

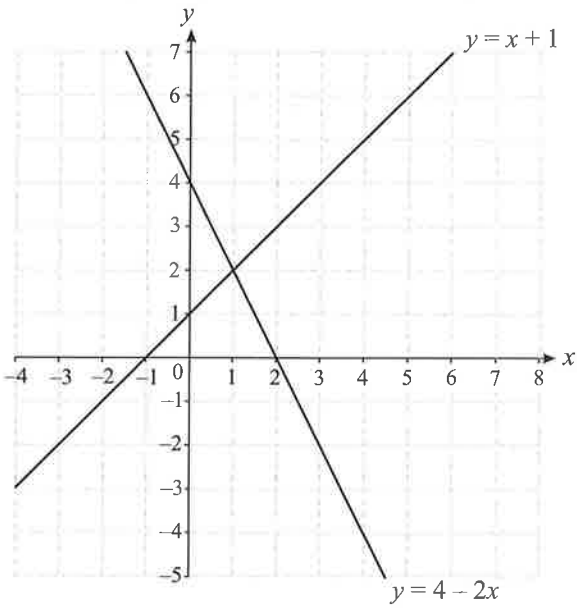

By drawing another straight line, solve these simultaneous equations:

$y = x + 1$
$3y = x + 9$

$x =$ ..... $y =$ .....

[3]

[Total 4 marks]

Score: ____ / 5

Distance-Time Graphs

1

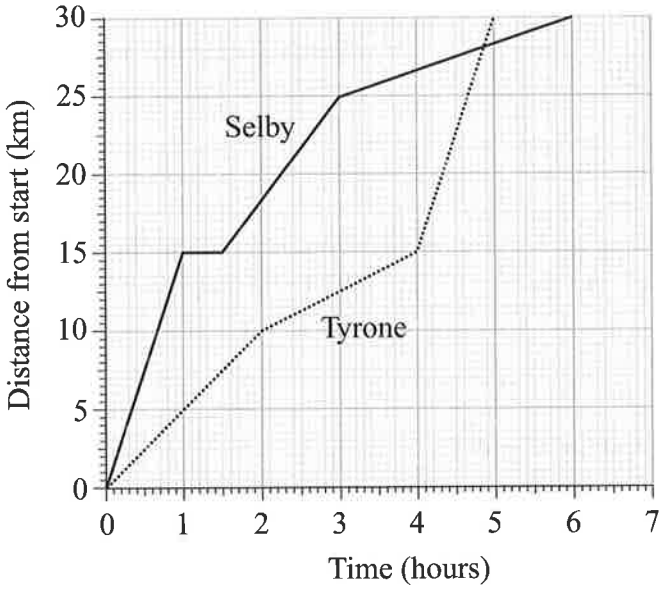

The distance-time graph below shows a 30 km running race between Selby and Tyrone. GRADE 3

a) During the race Selby stops at a bench to get his breath back.
After how many hours did he stop at the bench?

..... hour(s)
[1]

b) Who won the race? How can you tell this from the graph?

.....
[1]

c) What was Selby's speed between 1.5 and 3 hours into the race? Give your answer to 2 d.p.

..... km/h
[2]

d) During the race, one of the runners injured their leg.
Which runner do you think was injured?
What evidence is there on the graph to support your answer?

.....

.....

.....
[2]

[Total 6 marks]

Score: ☐ / **6**

Real-Life Graphs

1

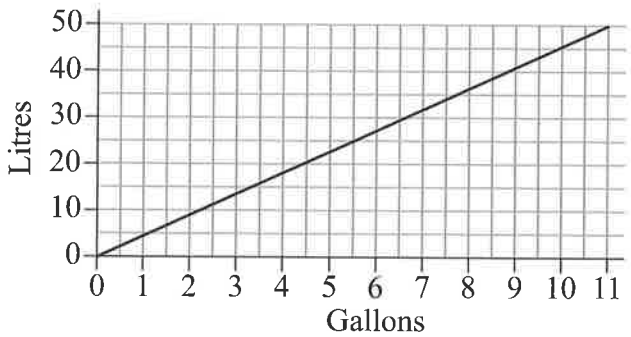

Use the graph to help you answer the questions below. GRADE 2

a) A sink holds 25 litres of water. Approximately how many gallons of water will it hold?

..... gallons

[1]

b) Estimate how many litres of water would fit into a 10.5 gallon container.

..... litres

[1]

c) Kirsty's paddling pool holds 80 litres of water.

(i) Explain how she can use the graph to estimate how many gallons of water it can hold.

.....

(ii) Complete the sentence below:

Kirsty's paddling pool will hold ..... gallons of water.

[2]

[Total 4 marks]

2

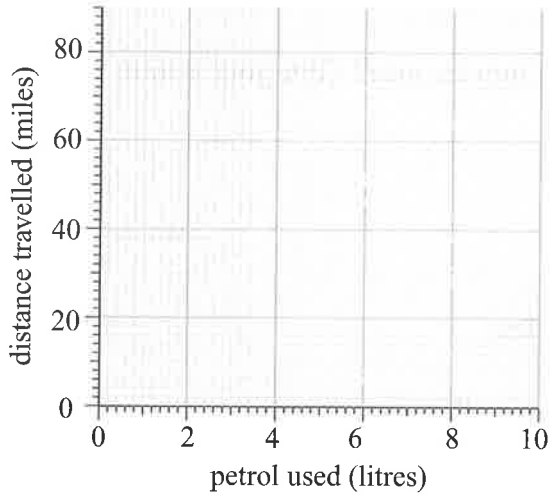

The table to the right shows how much petrol a car used on 3 journeys. GRADE 3

Distance (miles)	16	40	72
Petrol used (litres)	2	5	9

a) Using the table above, draw a conversion graph on the grid to the left.

[2]

b) Find the gradient of the line.

.....

[2]

c) What does the gradient of the line represent?

.....

[1]

[Total 5 marks]

Score: ____ / **9**

Ratios

1 Give the ratio 16 : 240 in its simplest form. (GRADE 2)

.....

[Total 2 marks]

2 In a class of 26 children, 12 are boys and 14 are girls. (GRADE 3)

a) What is the ratio of boys to girls? Give your answer in its simplest form.

.....

[1]

b) In another class, the ratio of boys to girls is 2 : 3. There are 25 children in the class. How many girls are there?

.....

[2]

[Total 3 marks]

3 Brian is making a fruit punch. He mixes apple juice, pineapple juice and cherryade in the ratio 4 : 3 : 7.

a) What fraction of the fruit punch is pineapple juice? (GRADE 3)

.....

[1]

b) He makes 700 ml of fruit punch. What volume of each drink does he use? (GRADE 4)

Apple juice: ..... ml

Pineapple juice: ..... ml

Cherryade: ..... ml

[3]

[Total 4 marks]

4

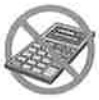

The grid on the right shows two shapes, A and B. GRADE 3

Give the following ratios in their simplest form.

a)

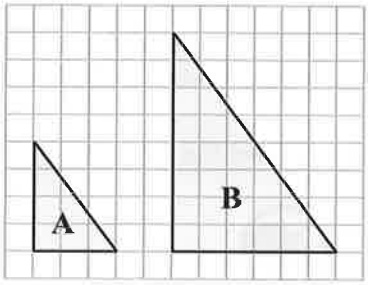

Shortest side of shape A : shortest side of shape B

.....

[2]

b) Area of shape A : area of shape B

.....

[3]

[Total 5 marks]

5 Last month a museum received £21 000 in donations. After taking off the cost of monthly bills, the museum spent the remaining money on new exhibitions. GRADE 3

The ratio of bills to donations was 5 : 14. How much did they spend on new exhibitions?

£ .....

[Total 3 marks]

6 Mr Appleseed's Supercompost is made by mixing soil, compost and grit in the ratio 4 : 3 : 1. Soil costs £8 per 40 kg, compost costs £15 per 25 kg and grit costs £12 per 15 kg. GRADE 5

What is the total cost of materials for 16 kg of Mr Appleseed's Supercompost?

Hint: start by working out how much of each material is needed for 16 kg of compost.

£ .....

[Total 5 marks]

7 Bryn and Richard have just finished playing a game. The ratio of Bryn's points to Richard's was 5 : 2.

a)

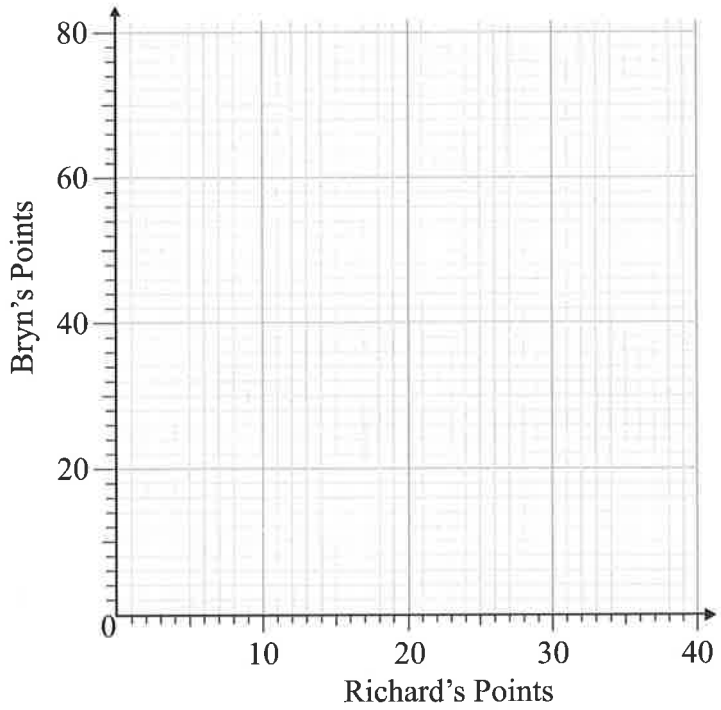

On the axes below, draw a graph that could be used to work out Bryn's points if you know Richard's points.

[2]

b) Richard scored 22 points. How many points did Bryn score?

..... points

[1]

[Total 3 marks]

8 Andy, Louise and Christine share a joint of beef in the ratio 3 : 6 : 7. Christine gets 300 g more than Andy.

What is the total weight of the joint of beef?

..... g

[Total 4 marks]

Score: ____ / **29**

Direct Proportion Problems

1

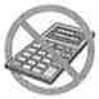

At a holiday camp there must be a minimum of 1 adult per 5 children.

There are 95 children attending the holiday camp this week.
What is the minimum number of adults needed?

.....

[Total 2 marks]

2

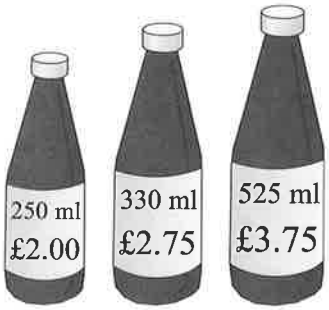

Brown sauce can be bought in three different sizes.
The price of each is shown on the right.
Which size of bottle is the best value for money?

..... ml

[Total 3 marks]

3 Joanna gets paid the same hourly rate whenever she works.
In the first week of July Joanna worked for 28 hours and got paid £231.
In each of the next 3 weeks of July, she worked for 25 hours.

How much will Joanna get paid in total for the 4 weeks she worked in July?

£ .....

[Total 2 marks]

4 A football coach buys a bottle of water for each child in a football club.
All the bottles of water are the same price. There are 42 boys in the club.
He spends £52.50 on water for the boys. He spends £35 on water for the girls.

How many girls are there in the football club?

.....

[Total 2 marks]

Formulas in the Exams

GCSE Maths uses a lot of formulas — that's no lie. You'll be scuppered if you start trying to answer a question without the proper formula to start you off. Thankfully, CGP is here to explain all things formula-related.

You're Given these Formulas

Fortunately, those lovely, cuddly examiners give you some of the formulas you need to use.

For a sphere radius r, or a cone with base radius r, slant height l and vertical height h:

Volume of sphere $= \frac{4}{3}\pi r^3$

Volume of cone $= \frac{1}{3}\pi r^2 h$

Surface area of sphere $= 4\pi r^2$

Curved surface area of cone $= \pi r l$

And, actually, that's your lot I'm afraid. As for the rest...

Learn All The Other Formulas

Sadly, there are a load of formulas which you're expected to be able to remember straight out of your head. There isn't space to write them all out below, but here are the highlights:

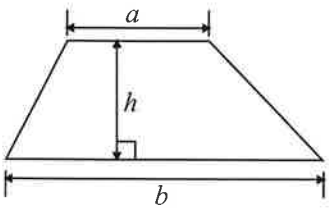

Area of parallelogram = base × vertical height

Area of trapezium $= \frac{1}{2}(a + b)h$

Exterior angle of regular polygon $= \frac{360°}{n}$

Sum of interior angles of any polygon $= (n - 2) \times 180°$

where n is the number of sides

For a circle with radius r:

Circumference $= 2\pi r$ Area $= \pi r^2$

Volume of prism = cross-sectional area × length

Volume of cylinder = area of circle × height $= \pi r^2 h$

Surface area of cylinder $= 2\pi rh + 2\pi r^2$

Compound Growth and Decay:

$$N = N_0\left(1 + \frac{r}{100}\right)^n$$

where N = total amount, N_0 = initial amount, r = percentage change and n = number of days/weeks/years etc.

Area of sector $= \frac{x°}{360°} \times$ Area of full circle

Length of Arc $= \frac{x°}{360°} \times$ Circumference of full circle

For a right-angled triangle:

Pythagoras' theorem: $a^2 + b^2 = c^2$

Trigonometry ratios:

$\sin x = \frac{O}{H}$, $\cos x = \frac{A}{H}$, $\tan x = \frac{O}{A}$

Compound Measures:

Speed $= \frac{\text{Distance}}{\text{Time}}$ Density $= \frac{\text{Mass}}{\text{Volume}}$ Pressure $= \frac{\text{Force}}{\text{Area}}$

5 Cat bakes 18 sponge cakes for an event in her village hall. The recipe on the right will make 5 sponge cakes.

Ingredients
275 g flour (plain)
275 g butter
220 g sugar
5 eggs (medium)

a) Work out how much of each ingredient she used.

Flour: ..... g

Butter: ..... g

Sugar: ..... g

Eggs: .....

[3]

The total cost of the ingredients for 18 sponge cakes was £25.30.
She cut each cake into 10 slices and sold all the slices for 50p each.

b) How much profit did she make?

£ .....

[3]

[Total 6 marks]

6 The area of wallpaper (w m^2) required to cover all the walls in a room is directly proportional to the perimeter (p m) of the room. A kitchen has a perimeter of 17 m and 42.5 m^2 of wallpaper is needed.

a) A bedroom needs 55 m^2 of wallpaper. What is the perimeter of the room?

..... m

[2]

b)

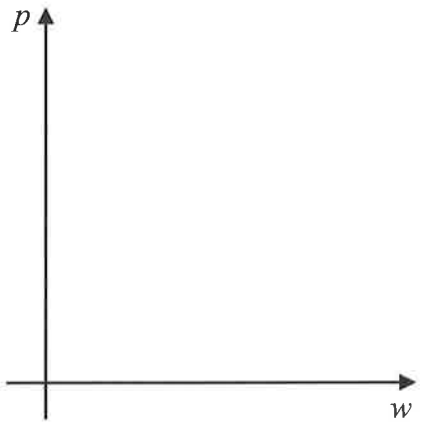

Sketch a graph on the axes below that shows the relationship between p and w.
Mark at least two points on your graph.

[3]

[Total 5 marks]

Score: ☐ / **20**

Inverse Proportion Problems

1 It takes 12 people 3 hours to harvest the crop from a field. (GRADE 3)
Estimate how long it would take 4 people to harvest the crop.

..... hours
[Total 2 marks]

2 A ship has enough food to cater for 250 people for 6 days.

a) For how many days can it cater for 300 people? (GRADE 3)

..... days
[2]

b) How many more people can it cater for on a 2-day cruise than on a 6-day cruise? (GRADE 4)

..... people
[3]

[Total 5 marks]

3 Circle the **two** equations below that show that f is inversely proportional to g. (GRADE 4)

$f = g^2$ $\quad$ $f = g + 5$ $\quad$ $fg = 7$ $\quad$ $f = \frac{g}{5}$ $\quad$ $g = \frac{3}{f}$

[Total 2 marks]

4 Elijah runs a go-kart track. It takes 12 litres of petrol to race 8 go-karts for 24 minutes. (GRADE 5)
6 go-karts used 18 litres of petrol. How many minutes did they race for?

1 litre of petrol will keep 8 go-karts going for 24 ÷ ..... = ... minutes

18 litres of petrol will keep 8 go-karts going for ..... × 18 = ... minutes

18 litres of petrol will keep 1 go-kart going for ..... × ..... = ... minutes

18 litres of petrol will keep 6 go-karts going for ..... ÷ ..... = ... minutes

..... minutes
[Total 4 marks]

Exam Practice Tip
Watch out for questions that involve a direct proportion as well as an inverse proportion — they can be tricky. If one does crop up on your exam, it's a good idea to write out your solution step-by-step. Then when you're checking your answers you can make sure each stage of your calculation makes sense.

Score ☐ / **13**

Percentages

1

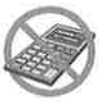

Aled wants to buy a suitcase to take on holiday. (GRADE 3)

He sees a suitcase which was £18, but today it has 10% off.

a) How much money would he get off the suitcase if he bought it today?

£ .....

[2]

He sees another suitcase which was £24, but the ticket says today the price is reduced by £6.

b) What is £6 as a percentage of £24?

..... %

[2]

[Total 4 marks]

2

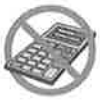

Work out 115% of 5200. (GRADE 3)

.....

[Total 2 marks]

3 Jane owns a fashion shop. (GRADE 3)

Jane sells a pair of jeans for £33.25 plus VAT at 20%.

How much does she sell the pair of jeans for?

£ .....

[Total 2 marks]

4 Franz always spends £2.40 a week on packs of football stickers.
The stickers normally cost 40p per pack but this week they are 40% cheaper. (GRADE 4)

How many more packs of stickers can he get this week than in a normal week?

.....

[Total 4 marks]

5 A school library contains 261 fiction books, 185 non-fiction books and 154 CDs. (GRADE 5)

100 books are borrowed from the library.
Now 41% of the items in the library are fiction books.
How many fiction books were borrowed from the library?

Hint: start by working out the total number of items remaining in the library.

.....

[Total 4 marks]

6 Oli and Ben each have a bank account that pays 8% simple interest per annum.
They each deposit an amount of money and don't pay in or take out any other money.

a) Oli deposits £2000 in the account. How much will be in the account after 3 years? (GRADE 3)

'Per annum' just means 'per year'.

£ .....

[2]

b) After the first year, Ben had £702 in his account.
How much money did he originally put in the account? (GRADE 4)

£ .....

[3]

[Total 5 marks]

7 A pet rescue shelter houses cats and dogs. The ratio of cats : dogs is 3 : 7.
40% of the cats are black and 50% of the dogs are black. (GRADE 5)

What percentage of the animals at the shelter are black?

..... %

[Total 5 marks]

Score: ☐ / **26**

Compound Growth and Decay

1 Mrs Burdock borrows £750 to buy a sofa.
She is charged 6% compound interest per annum.

If Mrs Burdock doesn't pay back any of the money for 3 years, how much will she owe?
Give your answer to the nearest penny.

Multiplier = 1 + ... = ...

After 3 years she will owe: ..... × (.....)^{3} = ...

£ .....

[Total 3 marks]

2 The balance of a savings account, £B, is given by the formula $B = 5000 \times 1.02^t$
where t is the number of years since the account was opened.

a) What was the balance of the account when it was first opened?

£ .....

[1]

b) How much is in the account after 7 years? Give your answer to the nearest penny.

£ .....

[2]

[Total 3 marks]

3 A car is travelling at 30 km/h. It starts to accelerate.
For every km it travels, its speed increases by 10%.

What will the car's speed be after it has travelled 5 km?
Give your answer to 3 significant figures.

..... km/h

[Total 3 marks]

Score: ☐ / **9**

Unit Conversions

1 Convert the following: GRADE 1

a) 7.5 litres into millilitres.

..... ml
[1]

b) 168 pounds into stones. (1 stone = 14 pounds)

..... stone
[2]

[Total 3 marks]

2 Which of these measurements is the same as 0.87 metres? GRADE 1

Circle around the correct answer.

87 mm 870 cm 870 mm 8.7 cm

[Total 1 mark]

3 Do the conversions below. GRADE 3

a) Write 47 cm as a percentage of 2 m.

..... %
[2]

b) Write 9 inches as a fraction of 3 feet. (1 foot = 12 inches)
Give your answer in its simplest form.

.....
[2]

[Total 4 marks]

4 1 gallon = 8 pints. 9 litres ≈ 2 gallons.
Approximately how many litres are there in 64 pints? GRADE 3

..... litres
[Total 3 marks]

5 Nicole wants to post eight books to a friend in another country.
Each book weighs 0.55 lb and postage is £0.50 per 100 g. (1 kg ≈ 2.2 lb) GRADE 3

How much will it cost her to post all the books to her friend?

£ .....

[Total 4 marks]

6 Naveed is tiling a rectangular section of wall measuring 1.6 m by 1.5 m.
The tiles he is using are square, with a side length of 20 cm. GRADE 4

How many tiles does he need to cover the wall exactly? He can cut tiles in half if he needs to.

.....

[Total 3 marks]

7

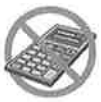

A large cube has side lengths of 3 m. It is filled up
with small cubes each with a side length of 60 mm. GRADE 4

How many of the smaller cubes will fit inside the large cube?

.....

[Total 3 marks]

Score: ☐ / **21**

Time Intervals

1 Part of the bus timetable from Coventry to Rugby is shown on the right.

Coventry	1445	1615	1745
Bubbenhall	–	1640	1810
Birdingbury	–	1704	–
Rugby	1535	1730	1840

a) Lisa arrives at Birdingbury bus stop at 1658. How long will she have to wait for the bus to Rugby?

The dashes on the timetable mean the bus doesn't stop.

..... minutes

[1]

The 1615 bus from Coventry continues to Lutterworth after Rugby. It arrives in Lutterworth at 1815.

b) If Anne catches this bus from Bubbenhall, how long will it take her to get to Lutterworth?

..... hours ..... minutes

[2]

[Total 3 marks]

2 A cake has to be baked for 2¼ hours plus 10 minutes for every 100 g the cake weighs.

Mary put a 400 g cake in the oven at 9.55 am.
What time should Mary take the cake out of the oven?

.....

[Total 3 marks]

3 Isaac and Ultan spent 13 days building a model robot.
On the first 12 days they built from 4.30 pm till 7.15 pm and on the last day they built for a total of 7 hours 10 minutes.

What is the total amount of time they spent building the robot?
Give your answer in hours and minutes.

..... hours ..... minutes

[Total 4 marks]

Score: ☐ / **10**

Speed

1 John and Alan hired a van. Their receipt gave them information about how much time they spent travelling in the van, and how fast they went. (GRADE 3)

Travelling time: 1 hour 15 minutes Average speed: 56 km/h

Calculate the distance that John and Alan travelled in the van.

..... km

[Total 2 marks]

2 A giraffe walked 36 km in 5 hours.

a) What was the average speed of the giraffe in km/h? (GRADE 3)

..... km/h

[1]

b) What was the average speed of the giraffe in m/s? (GRADE 4)

..... m/s

[2]

[Total 3 marks]

3 Adam has been caught speeding by a pair of cameras measuring average speed. The speed limit was 30 mph.

The cameras are 2.5 km apart. The time taken for his car to pass between them was 3 minutes.

a) What was Adam's average speed between the cameras? Give your answer to the nearest mph. (1 mile ≈ 1.6 km) (GRADE 4)

..... mph

[3]

b) If Adam had been travelling within the speed limit, what is the minimum time it should have taken him to pass between the cameras? Give your answer to the nearest second. (GRADE 5)

..... s

[2]

[Total 5 marks]

Exam Practice Tip

Converting between different units of speed can be tricky. Just remember that speeds are made up of two measures — a distance and a time. If the units of each measure are changing e.g. mph to m/s, then you'll need to do two conversions, one for distance and one for time.

Score ☐ / 10

Density and Pressure

1 The mass of a metal statue is 360 kg.
The density of the metal alloy from which it is made is 1800 kg/m^3.

a) Calculate the volume of the statue.

..... m^3
[2]

b) A different metal alloy is used to make a new statue.
The new statue has the same volume as the old one but has a mass of 220 kg.
Calculate the density of the new statue.

..... kg/m^3
[2]

[Total 4 marks]

2 A metal alloy is made up of 120 g of metal A and 130 g of metal B.
Metal A has a density of 6 g/cm^3 and metal B has a density of 5 g/cm^3.

a) What is the total volume of metal used in the alloy?

Hint: find the volume of each metal separately.

..... cm^3
[3]

b) What is the density of the alloy? Give your answer to 1 decimal place.

..... g/cm^3
[2]

[Total 5 marks]

3

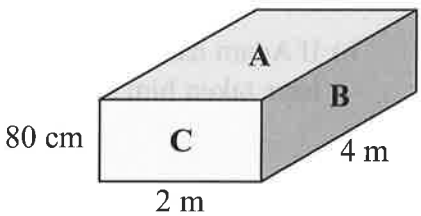

Look at the cuboid on the right. Three of its faces are labelled A, B and C. The cuboid has a weight of 40 N.

Calculate the pressure, in N/m^2, that the cuboid exerts on horizontal ground when the cuboid is resting on face A.

..... N/m^2
[Total 3 marks]

Score: ☐ / **12**

Properties of 2D Shapes

1

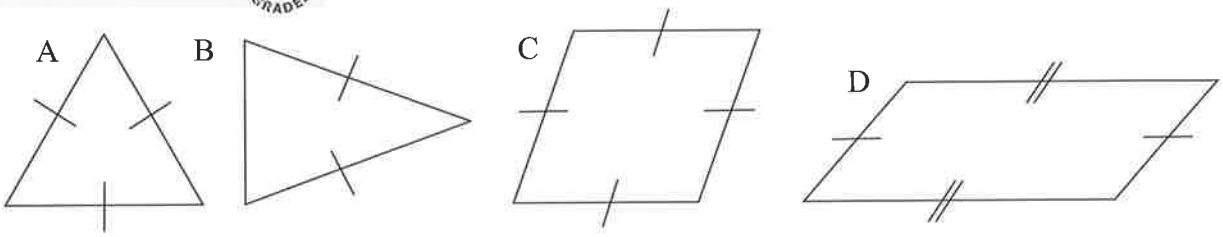

Below are four shapes. GRADE 1

a) What is the mathematical name of shape B? .....

[1]

b) Which of these shapes is a rhombus? Write down the letter.

.....

[1]

[Total 2 marks]

2

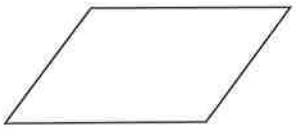

Below is a parallelogram. GRADE 2

a) How many lines of symmetry does a parallelogram have? .....

[1]

b) What order of rotational symmetry does a parallelogram have? .....

[1]

[Total 2 marks]

3

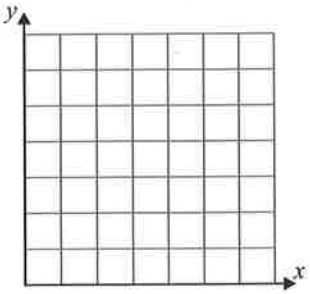

An isosceles triangle has vertices A(1, 1), B(3, 7) and C(5, 1). GRADE 2

Give the equation of its line of symmetry.

.....

[Total 1 mark]

4 One of the angles in a rhombus is 62°. GRADE 3

What are the sizes of its other three angles?

.....°, ...° and .....°

[Total 2 marks]

Score: ☐ / 7

Congruent and Similar Shapes

1

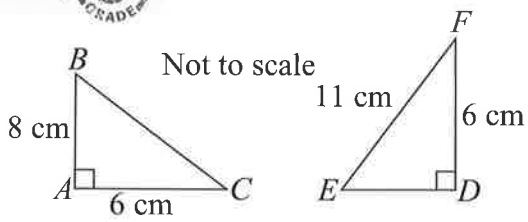

Are triangles *ABC* and *DEF* congruent? Explain your answer. (GRADE 5)

[Total 2 marks]

2

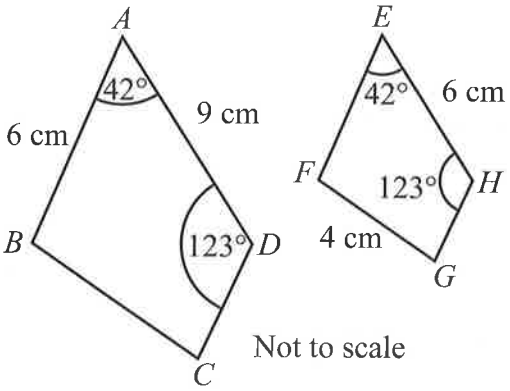

The shapes *ABCD* and *EFGH* are mathematically similar. (GRADE 4)

a) Find the length of *EF*.

..... cm
[2]

b) Find the length of *BC*.

..... cm
[1]

[Total 3 marks]

3

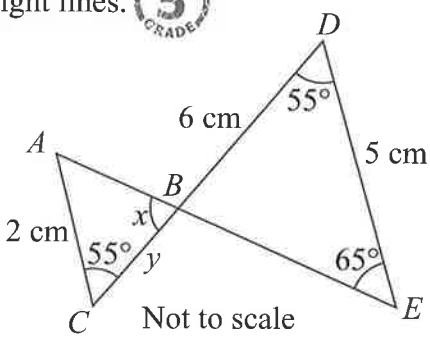

Triangles *ABC* and *DBE* are similar. *ABE* and *CBD* are both straight lines. (GRADE 5)

Find the missing values *x* and *y*.

Hint: You need to use the rule about vertically opposite angles to answer this question.

x = ...°

y = ... cm

[Total 3 marks]

Score: ____ / 8

The Four Transformations

1

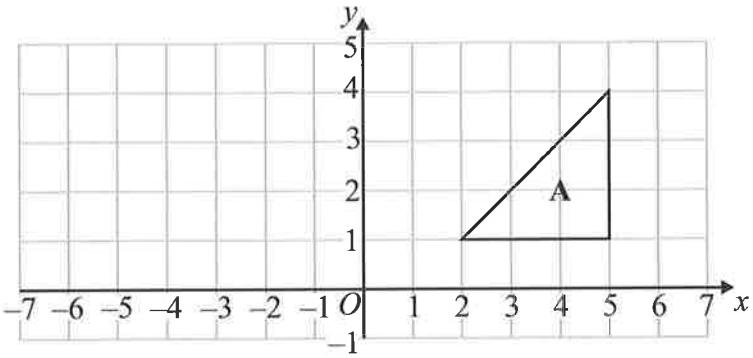

Triangle **A** has been drawn on the grid below. GRADE 3

Reflect triangle **A** in the line $x = -1$. Label your image **B**.

[Total 2 marks]

2

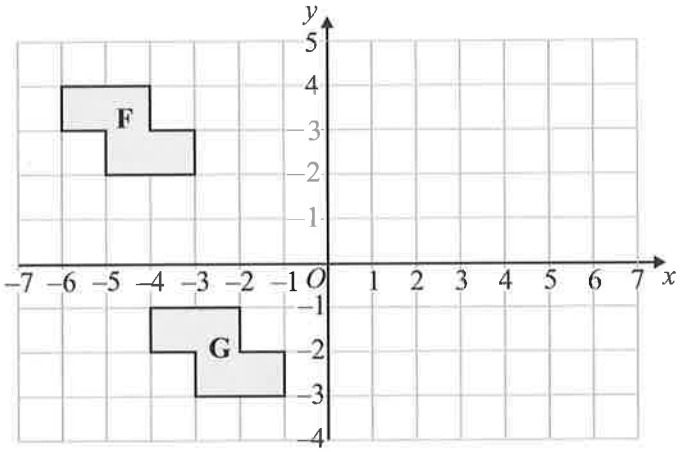

Shapes **F** and **G** have been drawn on the grid below. GRADE 3

a) Write down the vector which describes the translation that maps **F** onto **G**.

.....

[2]

b) Rotate shape **F** by 90° clockwise about the point (0, –2).
Label your image **H**.

[2]

[Total 4 marks]

3

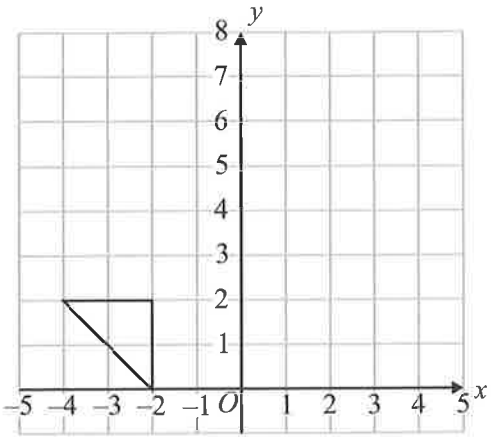

On the grid enlarge the triangle by a scale factor of 3, centre (–4, 0). GRADE 4

[Total 3 marks]

4

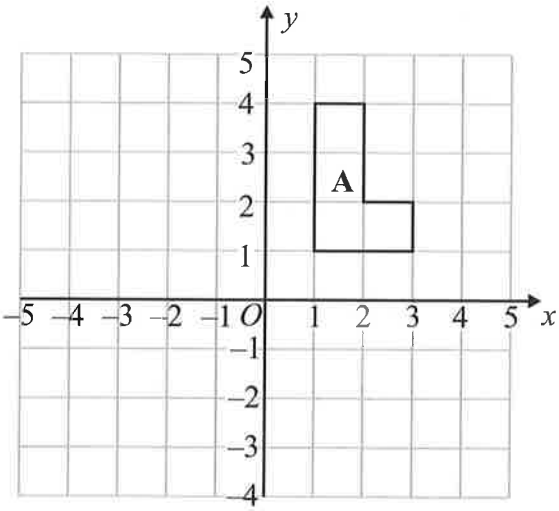

The diagram below shows shape **A**.

a) Rotate shape **A** by 180° about (–1, 0). Label your image **B**.

[2]

b) Translate shape **B** by the vector $\binom{2}{4}$. Label the image **C**.

[1]

c) Describe fully the single transformation which maps shape **A** onto shape **C**.

.....

.....

[3]

[Total 6 marks]

5

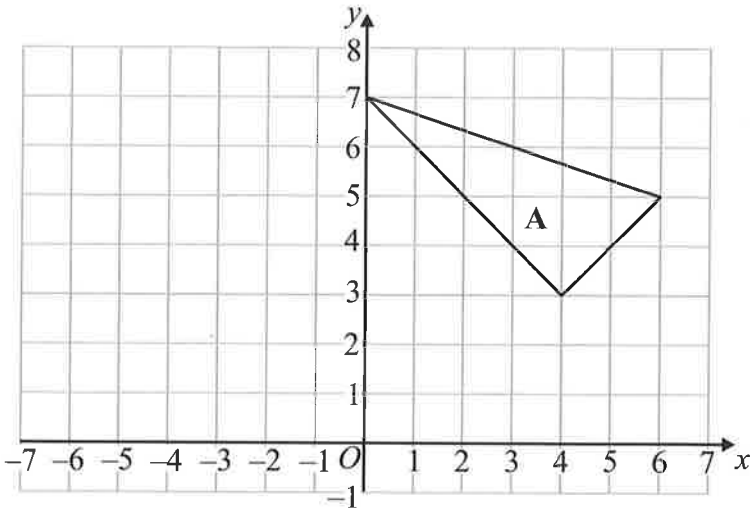

Triangle **A** has been drawn on the grid below.

Enlarge triangle **A** by a scale factor of $\frac{1}{2}$ with centre of enlargement (–6, 1). Label your image **B**.

[Total 3 marks]

Exam Practice Tip

Make sure you give all the details when you describe a transformation — if a question is worth three marks then you'll probably need to give three bits of information. For example, for enlargements give the scale factor and the centre of enlargement, and for rotations give the centre, the direction and the angle of rotation.

Score ☐ / **18**

Perimeter and Area

1

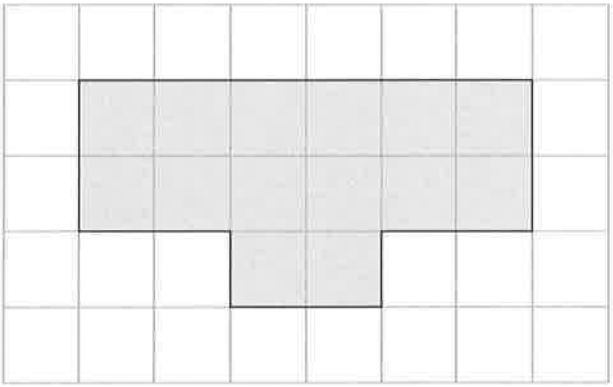

The shape below is drawn on a grid of centimetre squares. GRADE 1

a) What is the perimeter of the shape?

..... cm
[1]

b) What is the area of the shape?

..... cm^2
[1]

[Total 2 marks]

2

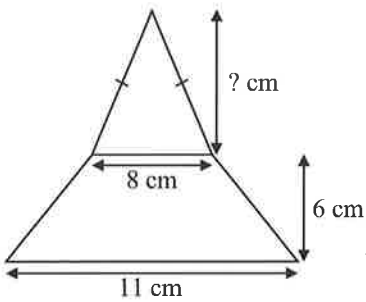

A shape is made up from an isosceles triangle and a trapezium. GRADE 3

The area of the trapezium is 3 times as big as the area of the triangle.

a) Find the total area of the shape.

..... cm^2
[3]

b) Find the height of the triangle.

..... cm
[2]

[Total 5 marks]

3 The diagram below shows a rectangle and a square. GRADE 4

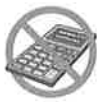

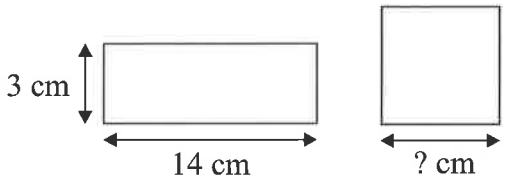

Diagram not accurately drawn

The ratio of the area of the rectangle to the area of the square is 6 : 7.
What is the area of the square?

..... cm^2
[Total 2 marks]

4

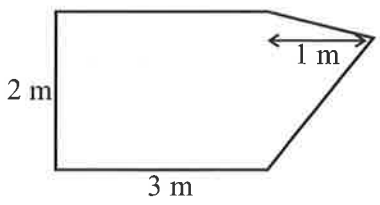

Malika is designing a logo to paint onto the front of her shop.

The background of the logo is in the shape shown on the right, and she's going to paint it pink.
1 tin of pink paint covers 3 m^2.
Work out how many tins of paint she will need.

.....

[Total 4 marks]

5

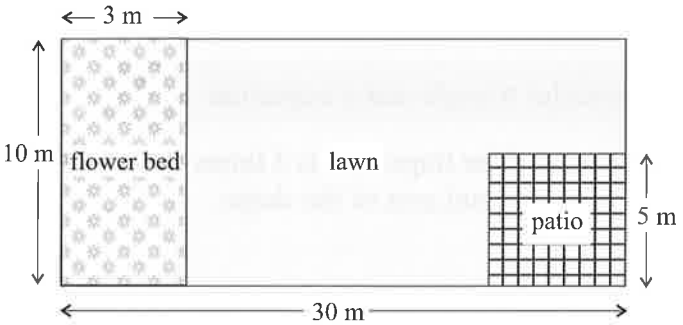

Diagram not accurately drawn

Lynn is designing a garden. The diagram shows her design.

Lynn's garden will be rectangular, with a rectangular flower bed at one end, and a square patio at the other end. The rest of the space is taken up by a lawn.

Grass seed comes in boxes that cover 10 m^2 and cost £7 each.
How much will it cost Lynn to plant the lawn?

£ .....

[Total 3 marks]

6

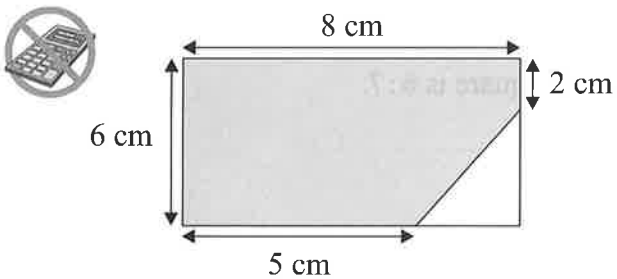

The diagram below shows a rectangle with a right-angled triangle inside.

Calculate the area of the shaded part.

..... cm^2

[Total 4 marks]

Score: ____ / **20**

Perimeter and Area — Circles

1

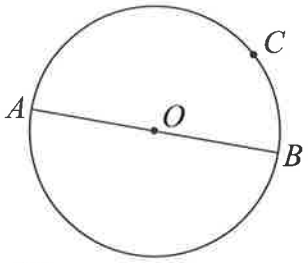

The diagram shows a circle with centre O.
A, B and C are points on the circle.

a) What is the term given to the line AB? (GRADE 1)

.....
[1]

b) Draw a straight line from the centre, O, to the edge of the circle. (GRADE 1)
What is the term given to this line?

.....
[1]

c) Draw a line connecting points B and C. (GRADE 2)
What is the term given to this line?

.....
[1]

d) At point A, draw a tangent to the circle. (GRADE 2)

[1]

[Total 4 marks]

2

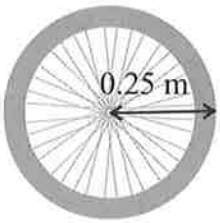

The radius of David's bicycle wheel is 0.25 m. (GRADE 3)

a) Calculate the circumference of the wheel.
Give your answer to 2 decimal places.

..... m
[2]

David's school is 500 m from his house.

b) Calculate how many complete turns the bicycle wheel makes when David rides to school from home.

.....
[2]

[Total 4 marks]

3

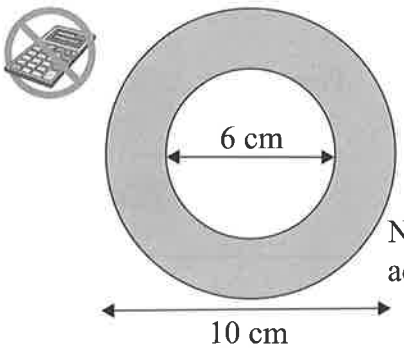

A letter "O" is formed by cutting a circular section from the centre of a circular piece of card. (GRADE 4)

Not drawn accurately

The diameter of the circle cut out is 6 cm.
The diameter of the circular card is 10 cm.

Calculate the exact area of the shaded region of the letter "O".
Give your answer in terms of π.

..... cm^2
[Total 3 marks]

4

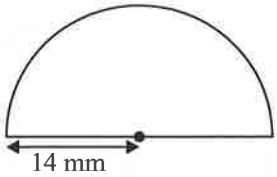

For the semicircle on the right, find to 3 significant figures: GRADE 4

a) its area,

..... mm^2
[2]

b) its perimeter.

..... mm
[2]

[Total 4 marks]

5

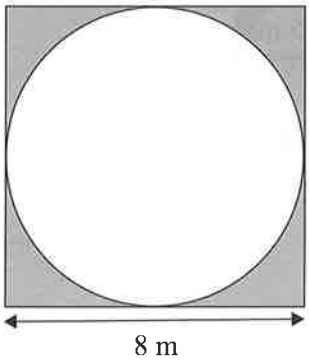

The diagram below shows a square with a circle inside. The circle touches each of the four sides of the square. GRADE 4

Calculate the shaded area. Give your answer to 2 d.p.

..... m^2
[Total 3 marks]

6

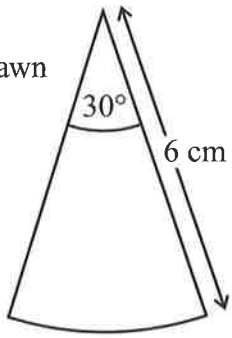

Diagram not accurately drawn

Look at the sector shown in the diagram below. GRADE 5

Find the perimeter and the area of the sector. Give your answers to 3 significant figures.

Don't forget to add the two radii to the arc length when finding the perimeter.

Perimeter = ... cm

Area = ... cm^2

[Total 5 marks]

Exam Practice Tip

Don't mix up radius and diameter — it seems obvious, but lots of people muddle them up in exams. The radius of a circle is half of its diameter. Think carefully about which one you're being given, and which one you need for a formula. You won't be given the formulas in the exam, so make sure you know them off by heart.

Score

23

3D Shapes

1

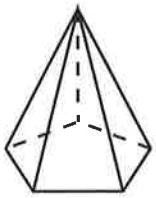

Look at the table below.

Pentagon-based pyramid

	Triangle-based pyramid	Square-based pyramid	Pentagon-based pyramid
Number of Faces	4	.....	6
Number of Vertices	.....	5	.....
Number of Edges	6	.....	10

a) Fill in the entries missing from the table. GRADE 1

[2]

b) Find a formula connecting E, the number of edges of a pyramid, and x, the number of sides of its base. GRADE 3

.....

[2]

c) Use your formula to find the number of edges of a pyramid with an octagonal base. GRADE 3

.....

[1]

[Total 5 marks]

2

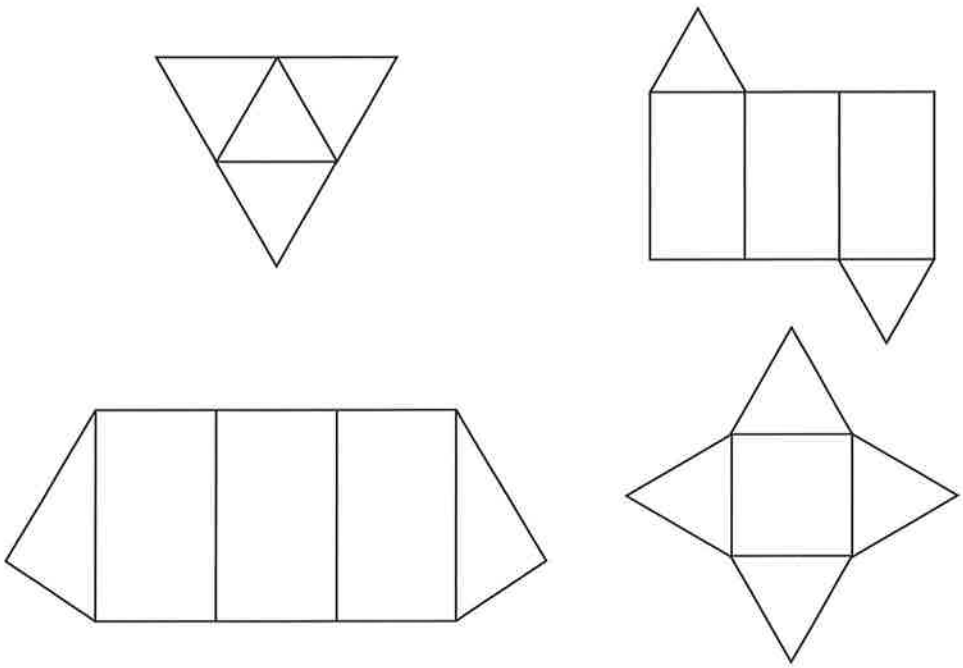

Circle the net that makes a triangular prism. GRADE 2

[Total 1 mark]

3

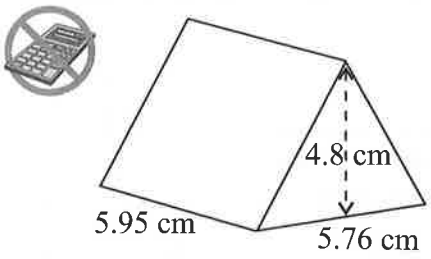

The diagram below shows the dimensions of a triangular prism. (GRADE 4)

Not drawn accurately

a) Estimate the volume of the triangular prism.

..... cm^3

[2]

b) Does your estimate give an overestimate or an underestimate of the volume of the prism? Give reasons for your answer.

.....

.....

[1]

[Total 3 marks]

4

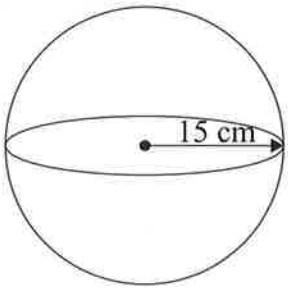

Volume of sphere = $\frac{4}{3}\pi r^3$. (GRADE 4)

Find the volume of the sphere on the right.
Give your answer to 3 significant figures.

..... cm^3

[Total 2 marks]

5

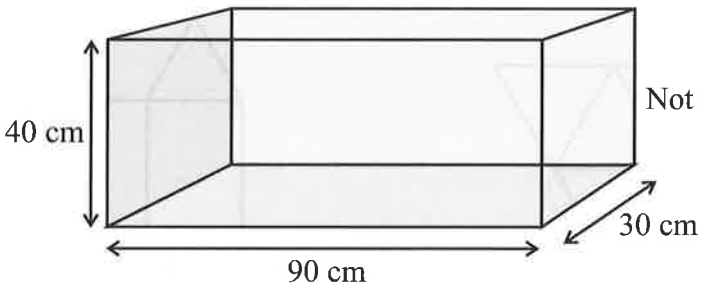

The tank shown in the diagram below is completely filled with water.

Not drawn accurately

a) Calculate the volume of water in the tank. (GRADE 2)

..... cm^3

[2]

b) The water from this tank is then poured into a second tank with length 120 cm. The depth of the water is 18 cm. What is the width of the second tank? (GRADE 4)

..... cm

[2]

[Total 4 marks]

6

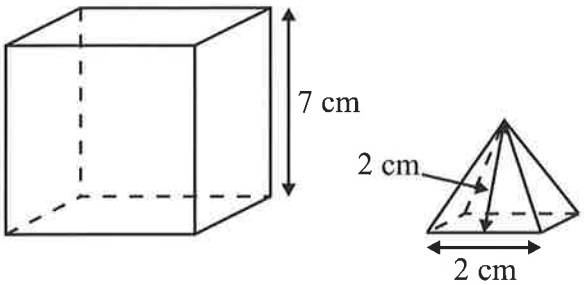

The dimensions of a cube and a square-based pyramid are shown in the diagram below. (GRADE 4)

The side length of the cube is 7 cm. The side length of the pyramid's base is 2 cm and the slant height of the pyramid is 2 cm.

Not drawn accurately

Find the ratio of the surface area of the cube to the surface area of the pyramid in the form $n : 1$.

.....

[Total 4 marks]

7

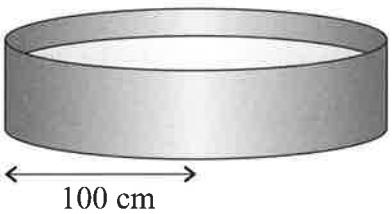

The diagram below shows a paddling pool with a radius of 100 cm. (GRADE 5)

Not drawn accurately

The paddling pool is filled at a rate of 300 cm^3 per second.
How long does it take to fill the pool to a depth of 40 cm?
Give your answer to the nearest minute.

Volume of water in paddling pool = ... × ..... × h

= ..... × 100^2 × .....

= .....

Time it will take to fill to depth of 40 cm = ... ÷ 300

= ..... seconds

Convert to minutes = ... ÷ .....

= .... minutes

[Total 3 marks]

Exam Practice Tip

Be careful with the units in volume questions — you might be asked for a volume in m^3, but given measurements in cm. Look out for this in rates of flow questions and don't let different units put you off. Just convert some of the units you're dealing with so they're all consistent — e.g. cm, cm^3 and cm^3 per second.

Score ☐ / **22**

Projections

1

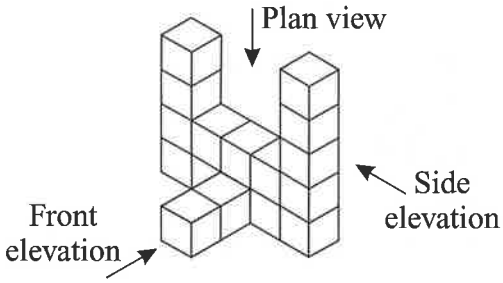

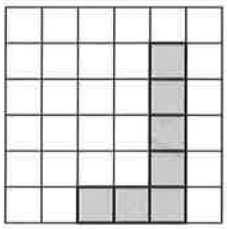

The diagram below shows a solid made from identical cubes. The side elevation of the solid is drawn on the adjacent grid.

Side elevation

On the grids below, draw the front elevation and plan view of the solid.

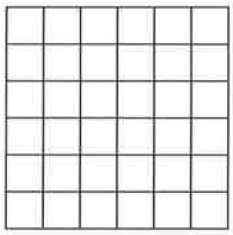

Front elevation

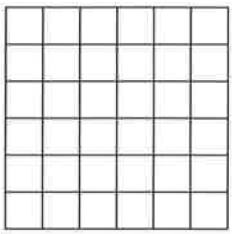

Plan view

[Total 2 marks]

2

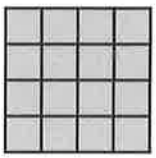

The diagram below shows the plan view, and the front and side elevations of a prism made from identical cubes.

Plan view

How many cubes make up the shape?

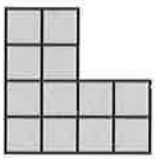

Front elevation

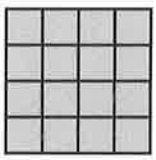

Side elevation

.....

[Total 2 marks]

3

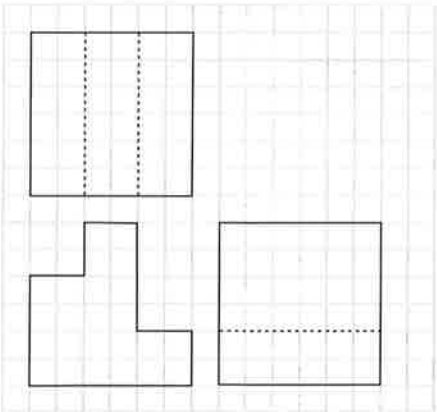

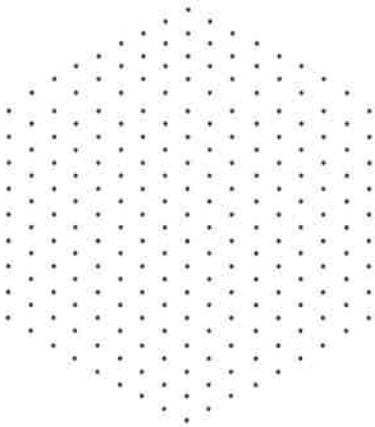

The diagram below shows the plan, the front elevation and the side elevation of a prism.

Plan view

Front elevation Side elevation

Draw a sketch of the solid prism on the grid below.

[Total 2 marks]

Score: ☐ / 6

Five Angle Rules

1

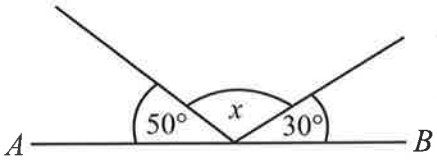

Diagram not accurately drawn

AB is a straight line. (GRADE 3)

Work out the size of the angle marked x.

If you're asked to **work out** the size of an angle, don't just measure it — the diagrams aren't drawn accurately.

.....°

[Total 2 marks]

2

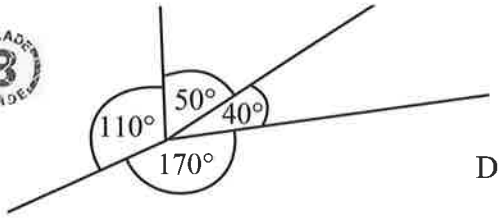

Diagram not accurately drawn

This diagram is wrong. (GRADE 3)

Explain why.

.....

[Total 2 marks]

3

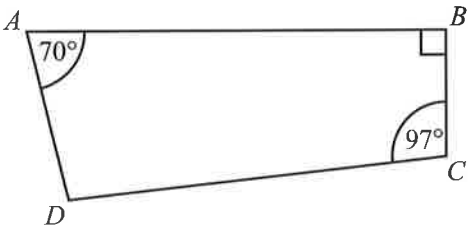

Diagram not accurately drawn

ABCD is a quadrilateral. (GRADE 3)

Work out the size of angle *ADC*.

.....°

[Total 2 marks]

4

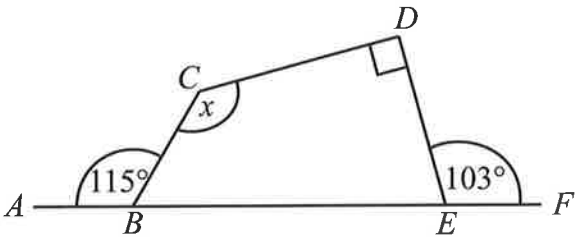

Diagram not accurately drawn

BCDE is a quadrilateral. Angle *CDE* is a right angle. *AF* is a straight line. (GRADE 3)

Work out the size of the angle marked x.
Give reasons for each stage of your working.

.....°

[Total 3 marks]

5

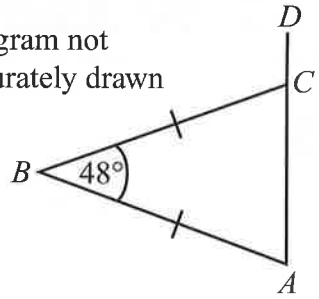

Diagram not accurately drawn

ABC is an isosceles triangle.
$AB = BC$.
AD is a straight line.

Work out the size of angle *BCD*.

The dashes on the diagram mean that *AB* is the same length as *BC*.

.....°

[Total 3 marks]

6

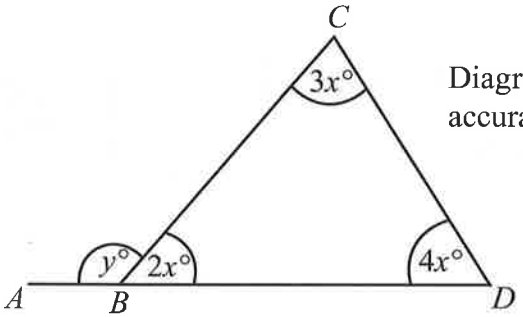

Diagram not accurately drawn

BCD is a triangle.
AD is a straight line.

a) Find the value of x.

.....

[2]

b) Find the value of y.

.....

[2]

[Total 4 marks]

7

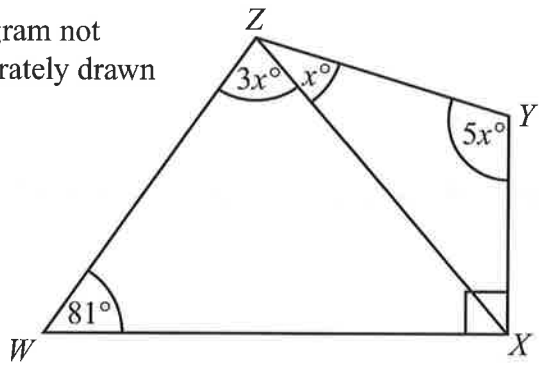

Diagram not accurately drawn

WXYZ is a quadrilateral.
Angle *WXY* is a right angle.
WXZ and *XYZ* are triangles.

Work out the size of angle *ZXY*.

.....°

[Total 4 marks]

Exam Practice Tip

If you can't see how to find the angle you've been asked for, try finding other angles in the diagram first — chances are you'll be able to use them to find the one you need. You'll probably have to use a few of the angle rules to get to the answer — if you get stuck just try each rule until you get to one that you can use.

Score ☐ / **20**

Parallel Lines

1

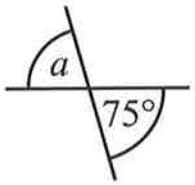

Find the size of the angle marked a.
Give a reason for your answer.

.....

[Total 2 marks]

2

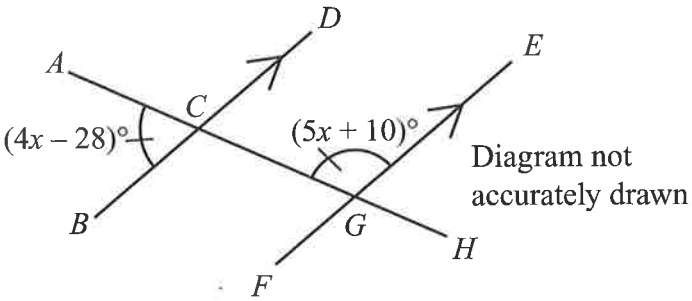

BD and EF are parallel straight lines.
AH is a straight line.

Work out the value of x.

.....

[Total 3 marks]

3

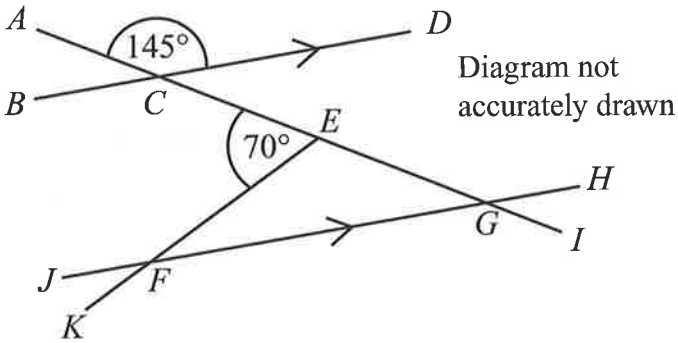

BD and JH are parallel straight lines.
AI and EK are straight lines.

Prove that triangle EFG is isosceles.

[Total 3 marks]

Score: ☐ / **8**

Angles in Polygons

1 Find the size of the exterior angle of a regular pentagon. (GRADE 3)

.....°

[Total 2 marks]

2

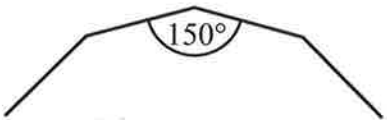

Diagram not accurately drawn

Part of a regular polygon is on the right. Each interior angle is 150°. (GRADE 3)

Calculate the number of sides of the polygon.

.....

[Total 3 marks]

3

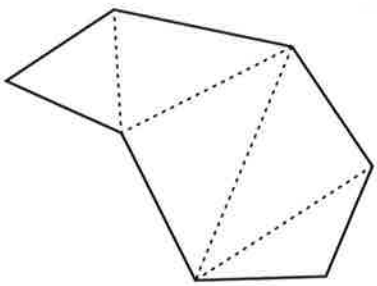

The irregular polygon below has been divided into triangles as shown. (GRADE 4)

Use the triangles to show that the sum of the interior angles of the polygon is 900°.

[Total 3 marks]

Score: ____ / **8**

Triangle Construction

1

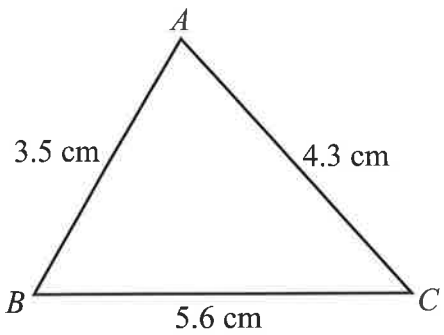

Diagram not accurately drawn

The diagram below is a sketch of triangle *ABC*. GRADE 3

Use a ruler and compasses to make an accurate drawing of triangle *ABC* in the space below.
You must show all your construction lines.

[Total 3 marks]

2

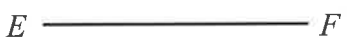

EFG is an isosceles triangle. Sides *EG* and *FG* are both 4.5 cm long. GRADE 3

Side *EF* has been drawn here.

a) Complete the construction of triangle *EFG* by drawing sides *EG* and *FG*.

[2]

b) Construct the bisector of angle *EGF*.

[2]

[Total 4 marks]

Score: ☐ / 7

Loci and Construction

1

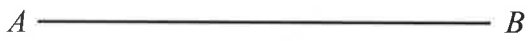

A dog is tied to a beam *AB* by a lead which allows it to run a maximum of 2 m from the beam. GRADE 4

Find and shade the region on the diagram where the dog may run, using the scale shown.

Scale: 1 cm represents 1 m

[Total 2 marks]

2

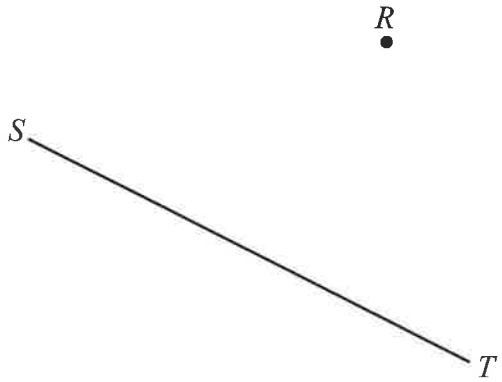

Using compasses and a ruler, draw an accurate perpendicular line from point R to line *ST*. GRADE 4

[Total 2 marks]

3

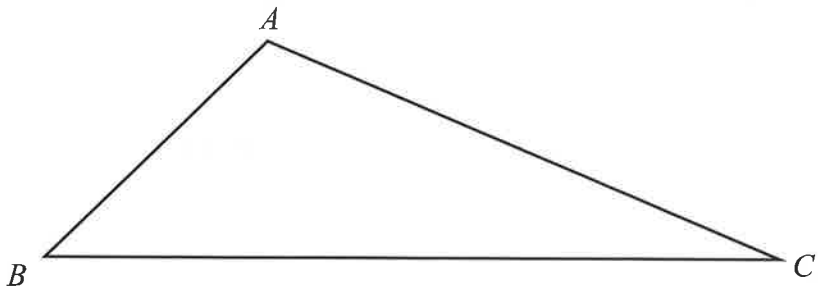

ABC is a triangle. GRADE 4

Find and shade the region inside the triangle which is **both** closer to the line *AB* than the line *BC*, **and** more than 6.5 cm from the point *C*.

[Total 4 marks]

4

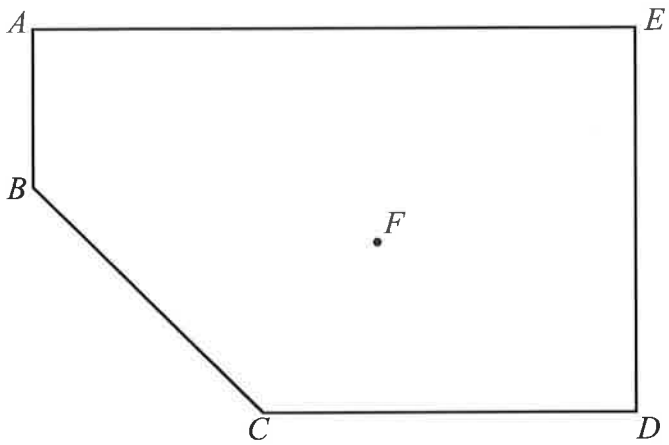

Hilary and Tony are deciding where they would like to put a pond in their garden. Hilary wants the centre of the pond to be exactly 1 m from the garden wall *BC*. Tony wants the centre of the pond to be exactly 2 m from the tree *F*.

Accurately complete the plan of the garden below by placing crosses in the positions that Hilary and Tony would both be happy for the centre of the pond to be.

Scale: 1 cm represents 1 m

[Total 4 marks]

5

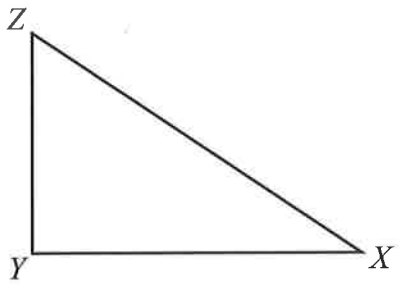

Triangle *XYZ* is shown below. It is rotated 180° clockwise about vertex *X* and then 90° clockwise about vertex *Z*.

Draw the locus of vertex *Y*.

Keep an eye on how vertex *Y* moves during each rotation.

[Total 3 marks]

Score: ☐

15

Bearings

1

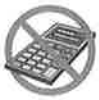

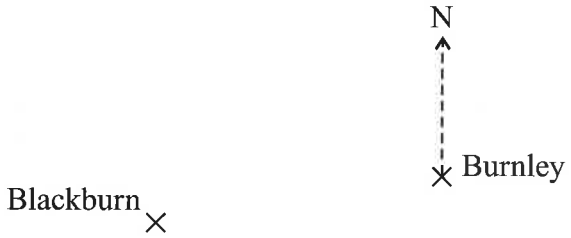

Using the diagram below, find the three-figure bearing of Blackburn from Burnley.

.....°

[Total 1 mark]

2 Ruth cycles in a straight line from V to U.

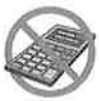

Find the bearing on which she travels to get from V to U.

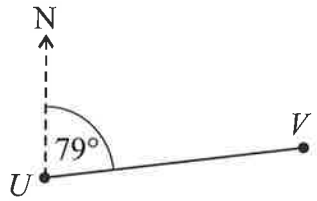

Diagram not accurately drawn

.....°

[Total 2 marks]

3

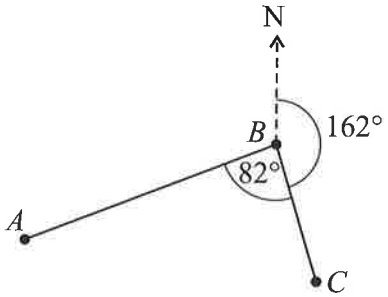

Diagram not accurately drawn

Find the bearing of B from A.

.....°

[Total 2 marks]

Score: ____ / 5

Maps and Scale Drawings

1

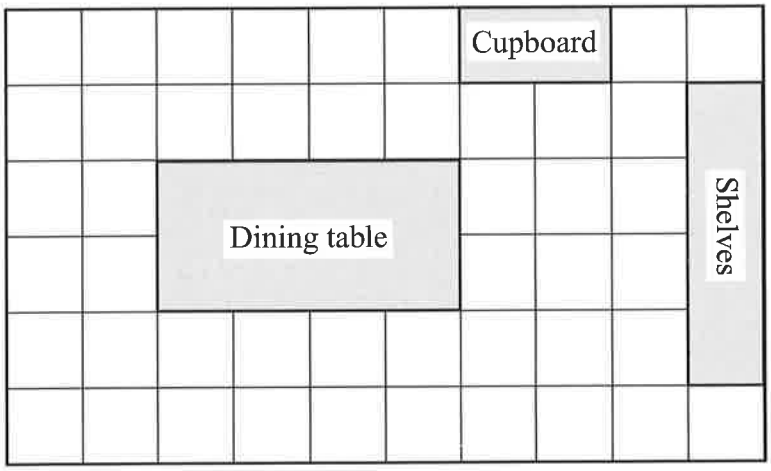

Douglas drew a scale drawing of one of the rooms in his house. (GRADE 2)

a) His dining table is 2 m long.
What is the scale of this drawing?

1 cm to ..... m
[1]

b) Work out the real distance from the dining table to the shelves.

..... m
[1]

c) Douglas wants to put a chair measuring 1 m × 1.5 m in the room so that there is a space of at least 0.5 m around it. Is this possible? Give a reason for your answer.

.....

[2]

[Total 4 marks]

2

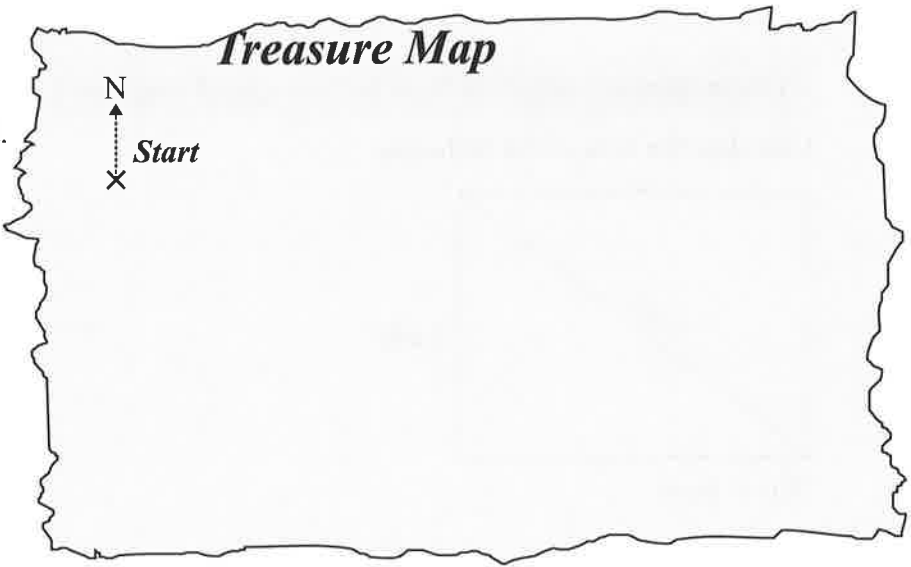

The instructions on a treasure map say "start at the cross and walk 400 metres on a bearing of 150°. Then walk 500 metres on a bearing of 090° to find the treasure." (GRADE 3)

Using a scale of 1 cm = 100 m, accurately draw the path that must be taken to find the treasure on the map to the right.

Make sure you draw the north line accurately for the second bearing.

[Total 3 marks]

Score: ☐ / 7

Pythagoras' Theorem

1

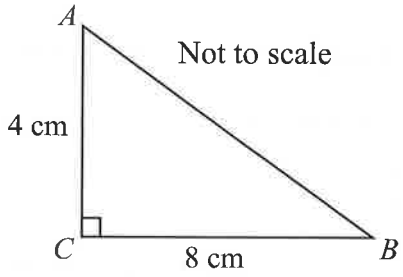

The diagram shows a right-angled triangle *ABC*. *AC* is 4 cm long. *BC* is 8 cm long.

Calculate the length of *AB*.
Give your answer to 2 decimal places.

..... cm
[Total 3 marks]

2

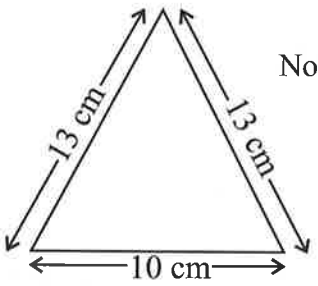

An isosceles triangle has a base of 10 cm. Its other two sides are both 13 cm long.

Calculate the height of the triangle.

Not to scale

Think about whether you're trying to find the hypotenuse or one of the shorter sides before using Pythagoras' Theorem

..... cm
[Total 3 marks]

3

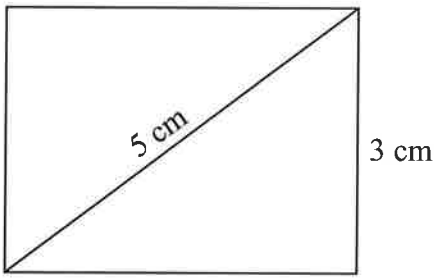

A rectangle has a height of 3 cm and a diagonal length of 5 cm.

Calculate the area of the rectangle.

Not to scale

..... cm^2
[Total 4 marks]

Score: ____ / **10**

Trigonometry

1

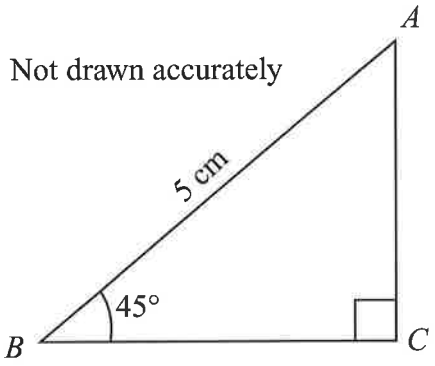

The diagram shows triangle *ABC*. GRADE 5

Work out the length of *BC*.
Give your answer to 1 decimal place.

cos *x* = ... / .....

cos ..... = ... / .....

..... × cos ..... = ...

BC = ... cm

[Total 3 marks]

2

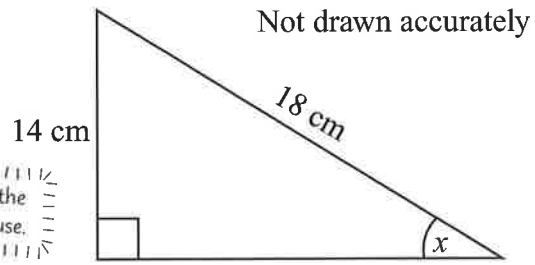

The diagram shows a right-angled triangle. GRADE 5

Work out the size of the angle marked *x*.
Give your answer to 1 decimal place.

The sides involved here are the Opposite and the Hypotenuse.

..... °

[Total 3 marks]

3

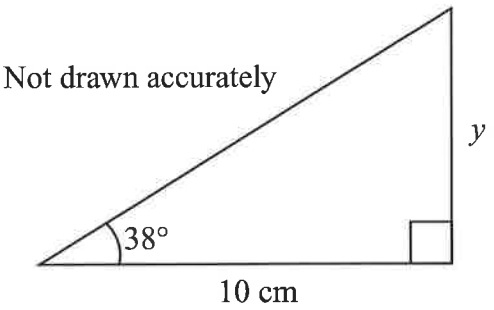

The diagram shows a right-angled triangle. GRADE 5

Find *y*, giving your answer to 1 decimal place.

..... cm

[Total 3 marks]

4 Circle the correct value of: GRADE 5

a) $\sin 45°$

$\frac{\sqrt{5}}{3}$ $\frac{1}{\sqrt{2}}$ $\frac{1}{2}$ $\frac{\sqrt{3}}{2}$ 2

[1]

b) $\cos 60°$

$\frac{4}{\sqrt{3}}$ 1 $\sqrt{2}$ $\frac{1}{2}$ $\frac{2}{3}$

[1]

[Total 2 marks]

5 Two right-angled triangles are shown below. GRADE 5

a)

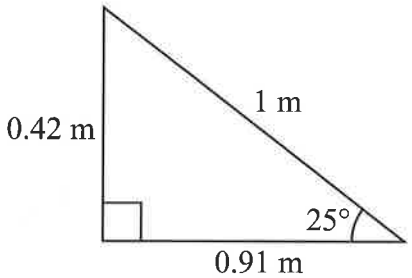

In this triangle, the longest side is exactly 1 m, and the lengths of the two shorter sides are given to 2 decimal places. Use this triangle to find sin 25° to 2 d.p.

Not drawn accurately

.....

[1]

b)

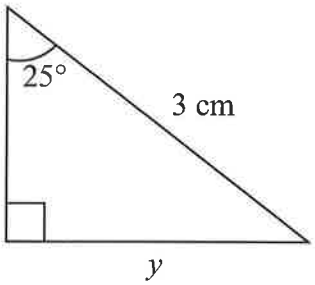

Use your answer to a) to work out the length of the side marked y to 1 decimal place.

Not drawn accurately

..... cm

[2]

[Total 3 marks]

Score: ____ / **14**

Vectors

1

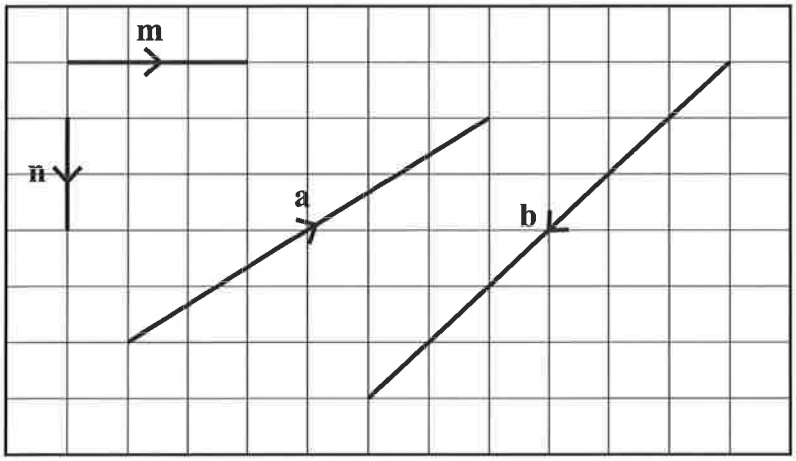

The diagram below shows a grid of unit squares. Find, in terms of vectors **m** and **n**:

a) **a**

.....

[1]

b) **b**

.....

[1]

[Total 2 marks]

2 **a**, **b** and **c** are column vectors, where $\mathbf{a} = \begin{pmatrix} -3 \\ 5 \end{pmatrix}$, $\mathbf{b} = \begin{pmatrix} 5 \\ 4 \end{pmatrix}$ and $\mathbf{c} = \begin{pmatrix} -4 \\ -6 \end{pmatrix}$.

Calculate:

a) $\mathbf{a} - \mathbf{b}$

.....

[1]

b) $4\mathbf{b} - \mathbf{c}$

.....

[1]

c) $2\mathbf{a} + \mathbf{b} + 3\mathbf{c}$

.....

[1]

[Total 3 marks]

3

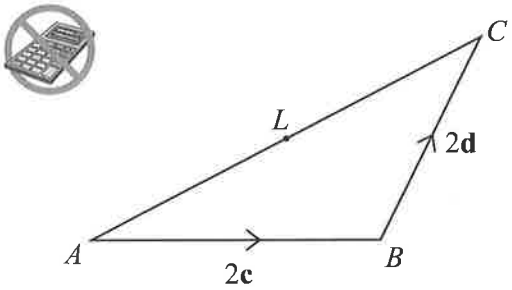

ABC is a triangle. $\overrightarrow{AB} = 2\mathbf{c}$ and $\overrightarrow{BC} = 2\mathbf{d}$. L is the midpoint of AC.

Not drawn accurately

Write in terms of **c** and **d**:

a) $\overrightarrow{AC}$

.....

[2]

b) $\overrightarrow{AL}$

$\frac{1}{2} \times \overrightarrow{\quad\quad} = \frac{1}{2} \times$ ..... $+ \frac{1}{2} \times$ .....

$=$ ..... $+$ .....

.....

[2]

c) $\overrightarrow{BL}$

.....

[2]

[Total 6 marks]

4

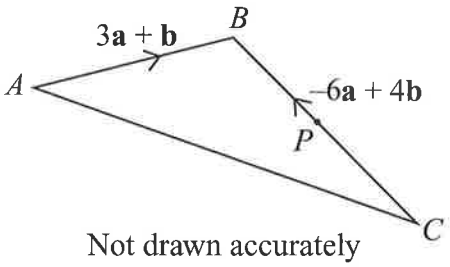

ABC is a triangle where $\overrightarrow{AB} = 3\mathbf{a} + \mathbf{b}$ and $\overrightarrow{CB} = -6\mathbf{a} + 4\mathbf{b}$. P is the midpoint of BC.

Not drawn accurately

a) Write $\overrightarrow{AC}$ in terms of **a** and **b**.

.....

[2]

b) Write $\overrightarrow{AP}$ in terms of **a** and **b**.

.....

[2]

[Total 4 marks]

Score: ☐ / **15**

Probability Basics

1

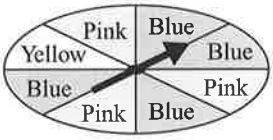

Becky has a fair spinner with 8 equal sections as shown on the right.

a) Which colour is the spinner most likely to land on? (GRADE 1)
Circle your answer.

Pink Blue Yellow

[1]

b) What is the probability of the spinner landing on a pink section? (GRADE 2)

.....

[1]

[Total 2 marks]

2

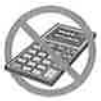

There are 10 counters in a bag. 4 of the counters are blue and the rest are red. (GRADE 2)

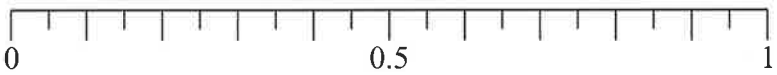

One counter is picked out at random. On the scale below, mark with an arrow (↓) the probability that a red counter is picked.

[Total 2 marks]

3 Steven records the positions of all the members of his football team. The table on the right shows his results. (GRADE 2)

A member of the team is chosen at random. What is the probability they're a midfielder? Give your answer as a decimal.

Position	Frequency
Attacker	6
Midfielder	9
Defender	4
Goalkeeper	1

.....

[Total 2 marks]

4

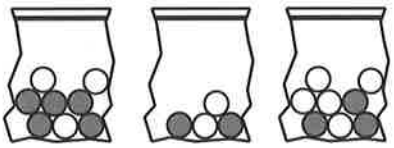

A game involves picking a ball at random out of one of the three bags shown on the right.
You win if the ball is black and lose if it's white. (GRADE 3)

Which bag would give you the greatest chance of winning?
Explain your answer.

.....

.....

[Total 2 marks]

Score: ☐ / 8

More Probability

1

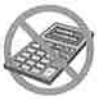

Sarah has stripy, spotty and plain socks in her drawer. She picks out a sock from the drawer at random. This table shows the probability of her picking a spotty sock.

Sock	Stripy	Spotty	Plain
Probability	$2x$	0.25	x

a) What is the probability that she picks a sock that is **not** spotty?

.....

[1]

b) What is the probability of her picking a stripy sock?

.....

[2]

[Total 3 marks]

2 Katie decides to attend two new after-school activities. She can do one on Monday and one on Thursday. Below are lists of the activities she could do on these days.

Monday
Hockey
Orchestra
Drama

Thursday
Netball
Choir
Orienteering

a) List all nine possible combinations of two activities Katie could try in one week.

[2]

Katie randomly picks an activity to do on each day.
Use your answer to part a) to find:

b) the probability that she does hockey on Monday and netball on Thursday,

.....

[1]

c) the probability that she does drama on Monday.

.....

[1]

[Total 4 marks]

3 Sammi has 3 pieces of homework, English (E), History (H) and Maths (M). She has to do all 3 pieces tonight but she can do them in any order.

a) List all the different orders in which she could do her pieces of homework.

.....

.....

[2]

Sammi randomly chooses the order in which to do her pieces of homework.

b) Use your answer to part a) to find the probability that she does her Maths homework before her English homework. Give your answer as a fraction in its simplest form.

.....

[1]

[Total 3 marks]

4 Alvar has a fair 6-sided dice and a set of five cards numbered 2, 4, 6, 8 and 10. He rolls the dice and chooses a card at random. Alvar adds the number on the dice to the number on the card to calculate his total score.

a) Complete the table below to show all of the possible scores.

		Cards				
		2	**4**	**6**	**8**	**10**
Dice	**1**					
	2					12
	3				11	13
	4			10	12	14
	5		9	11	13	15
	6	8	10	12	14	16

[2]

b) Find the probability that Alvar will score 12 or more. Give your answer as a fraction in its simplest form.

.....

[2]

c) Alvar says "All the cards are even numbers so I am more likely to get an even-numbered score than an odd-numbered score." Is he correct? Explain your answer.

.....

.....

[2]

[Total 6 marks]

Exam Practice Tip

When listing all the possible outcomes, it's easy to either miss some out or repeat yourself — so try to go through them in a sensible way. If each outcome is equally likely, you can find the probability of something by counting how many outcomes fit what you're being asked and dividing that by the total number of outcomes.

Score ☐ / **16**

Probability Experiments

1 The probability of a train arriving in Udderston on time is 0.64. GRADE 2

Hester will get the train to Udderston 200 times this year.
Estimate the number of times Hester will arrive in Udderston on time.

.....

[Total 1 mark]

2 Georgie has a biased 5-sided spinner numbered 1-5.
The table below shows the probabilities of the spinner landing on numbers 1-4. GRADE 3

Number	1	2	3	4	5
Probability	0.3	0.15	0.2	0.25	

She spins the spinner 100 times. Estimate the number of times it will land on 5.

.....

[Total 2 marks]

3 Suda has a 6-sided dice. The sides are numbered 1 to 6.
Suda rolls the dice 50 times. Her results are shown in the table below. GRADE 4

Number	1	2	3	4	5	6
Frequency	16	6	12	7	3	6
Relative frequency						

a) Complete the table above.

[2]

b) Suda says, "The dice has 6 sides so the probability of it landing on a 1 is $\frac{1}{6}$."
Criticise Suda's statement.

.....

.....

[2]

Suda rolls the dice another 200 times and records her results.

c) Which set of results will give more reliable estimates for the probabilities of the dice landing on each number, the first set or the second? Explain your answer.

.....

.....

[1]

[Total 5 marks]

4 Danielle flipped a coin 100 times, and predicted the outcome before each flip. She predicted it would land showing heads 47 times and got 25 correct. Of the times she predicted it would land on tails, she got 26 correct.

a)

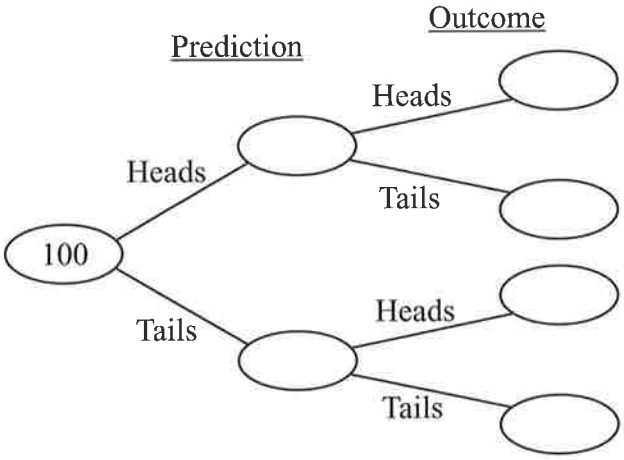

Complete the frequency tree below to show these results.

[2]

b) Work out the relative frequency of Danielle predicting the outcome correctly.

.....

[2]

[Total 4 marks]

5 John throws a ball at a target using his left and right hands. His results are shown in the table on the right.

	Left Hand	Right Hand
Throws	20	100
Hit target	12	30

a) Estimate the probability that John will hit the target with his next throw if he uses his left hand.

.....

[2]

b) John uses his results to estimate the probabilities of him hitting the target using each hand. Explain which of his estimated probabilities will be more reliable.

.....

.....

[1]

[Total 3 marks]

Score: ☐ / **15**

The AND/OR Rules

1 A biased 5-sided spinner is numbered 1-5. GRADE 4

The probability that the spinner will land on each of the numbers 1 to 5 is given in this table.

Number	1	2	3	4	5
Probability	0.3	0.15	0.2	0.25	0.1

a) What is the probability of the spinner landing on a 4 or a 5?

.....

[2]

b) The spinner is spun twice. What is the probability that it will land on a 1 on the first spin and a 3 on the second spin?

.....

[2]

[Total 4 marks]

2 Shaun is playing the game 'hook-a-duck'. The probability that he wins a prize is 0.3. GRADE 4

a) What is the probability that he does not win a prize?

.....

[1]

b) If he plays two games, what is the probability that he doesn't win a prize in either game?

.....

[2]

[Total 3 marks]

3 Alisha and Anton are often late for dance class. The probability that Alisha is late is 0.9. The probability that Anton is late is 0.8. GRADE 5

What is the probability that at least 1 of them is late to the next dance class?

P(at least 1 is late) = 1 – P(neither is late)

P(Alisha isn't late) = 1 – ..... = ... P(Anton isn't late) = 1 – ..... = ...

P(neither is late) = ... × ..... = ...

P(at least 1 is late) = 1 – ..... = ...

.....

[Total 4 marks]

Score: ☐ / **11**

Tree Diagrams

1 Jo and Heather are meeting for coffee.
The probability that Jo will wear burgundy trousers is 0.4.
The probability that Heather will wear burgundy trousers is 0.25.

a)

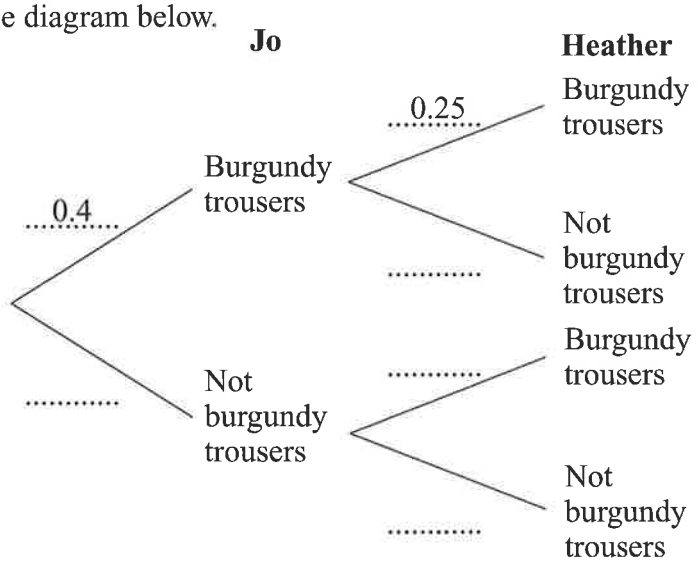

Complete the tree diagram below.

[2]

b) What is the probability that neither of them wear burgundy trousers?

.....

[2]

[Total 4 marks]

2 A couple are both carriers of a gene that causes a disease.
If they have a child, the probability that the child will carry the gene is 0.25.

a)

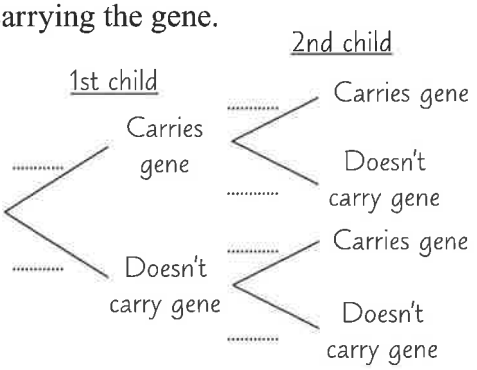

The couple have two children. Draw a tree diagram to show the probabilities of each child carrying or not carrying the gene.

[2]

b) Find the probability that both children will carry the gene.

.....

[2]

[Total 4 marks]

Score: ☐ / **8**

Sets and Venn Diagrams

1

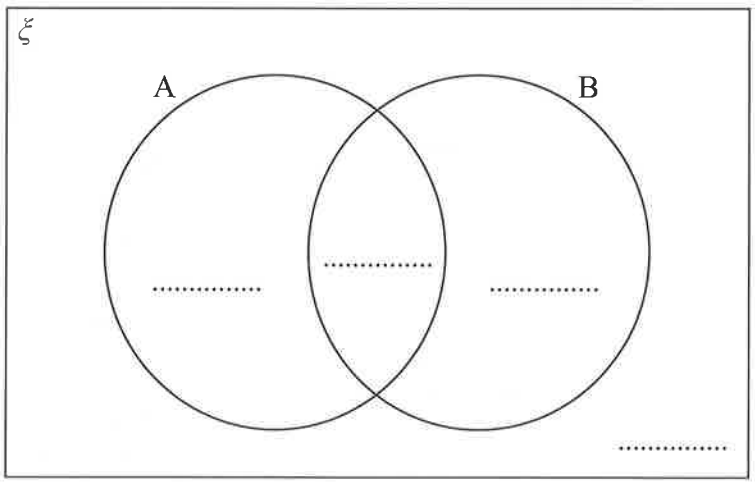

The Venn diagram below represents 60 elements.
39 elements are in set A. 45 elements are in set B.
21 elements are in set B but not in set A.

Complete the diagram.

[Total 3 marks]

2 100 Year 7 students were asked if they like apples (A) or bananas (B).
70 like apples, 40 like bananas and 20 like apples and bananas.

a)

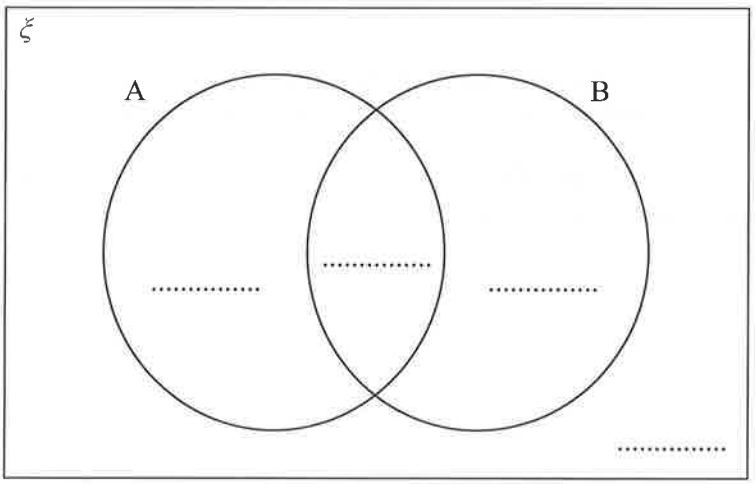

Complete the Venn diagram below showing this information.

It's a good idea to start by filling in the intersection.

[3]

b) One of the students is selected at random.
Find P(A ∪ B).

.....

[2]

[Total 5 marks]

Score: ☐ / **8**

Sampling and Data Collection

1 Faye is investigating how many chocolate bars teenagers buy each week. She is going to collect data by asking her teenage friends how many they buy.

a) Design a table that Faye could use to record her data. (3)

[2]

b) Comment on whether she can use her results to draw conclusions about teenagers in the UK. (4)

.....

.....

.....

[2]

[Total 4 marks]

2 Mario asked 50 people at a football match how they travelled there. He found that 22 of them travelled by car. There were 5000 people at the match altogether. (4)

a) Use the information above to estimate the number of people who travelled to the match by car.

.....

[3]

Remember, to get reliable estimates, a sample needs to fairly represent the population.

b) Comment on the reliability of your estimate in part a).

.....

.....

.....

[1]

[Total 4 marks]

Score: ____ / **8**

Mean, Median, Mode and Range

1 One evening Preya makes 10 phone calls. When the bill comes it shows how long each call was, in minutes. The call lengths are listed below. GRADE 2

10 12 25 3 37 13 12 18 41 33

a) Work out the median length of Preya's calls.

..... minutes
[2]

b) Calculate the mean phone call length.
Give your answer to the nearest minute.

..... minutes
[2]

c) What is the range?

..... minutes
[1]

[Total 5 marks]

2 Sam thinks of three different whole numbers. GRADE 2

The numbers have a range of 6 and a mean of 4.
What are the three numbers?

....., ..., ...
[Total 2 marks]

3 Lee has 6 pygmy goats. Their weights, in kg, are listed below.

32 23 31 28 36 26

a) Which three weights from the list above would have a range which is half the value of the median of the three weights? Also write the range and median of the three weights. GRADE 3

....., ..., ...

range = ..., median = ...
[2]

b) Two of the goats wander off and don't return. The mean weight of the herd is now 27.25 kg. Find the weights of the two goats who wandered off. GRADE 4

..... kg and ..... kg
[3]

[Total 5 marks]

4

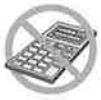

A bakery records the number of cookies it sells each day for ten days. The mean number is 17 and the median number is 15. (GRADE 4)

The next day the bakery sells 18 cookies.

a) Is the mean number sold over all eleven days higher than 17? Explain your answer.

.....

[1]

b) Is the median number sold over all eleven days higher than 15? Explain your answer.

.....

[1]

[Total 2 marks]

5

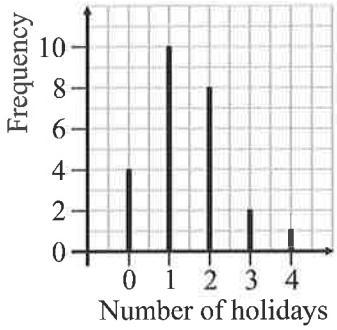

25 people were asked how many holidays they went on last year. The vertical line graph below shows the results.

a) Write down the modal number of holidays. (GRADE 3)

.....

[1]

b) Find the median number of holidays. (GRADE 4)

.....

[2]

[Total 3 marks]

> Imagine the data in a list – 0, 0, 0, 0, 1... Find the position of the median and count up through the bars till you get there.

6 This data shows the amount of rainfall in mm that fell on an island during a 12-day period in June. (GRADE 5)

0	8
1	7 9
2	3 6 9
3	0 1 4 7 8
6	3

Key
0 | 8 means
8 mm of rain

a) Work out the range of the rainfall and comment on this value as a measure of the spread of the data.

.....

.....

[3]

In November the median amount of rainfall was 22 mm and the range was 20 mm.

b) Compare the rainfall in June with the rainfall in November.

.....

.....

.....

[3]

[Total 6 marks]

> Don't be put off by the way the data is displayed — look at the key to work out how to read off the values.

Exam Practice Tip

You've been treated to two pages on averages and range, because as well as knowing the basics, you need to be able to apply your knowledge to trickier questions. When you're comparing data sets using averages and range, remember to explain what the values mean for those particular data sets.

Score ☐ / **23**

Simple Charts and Graphs

1

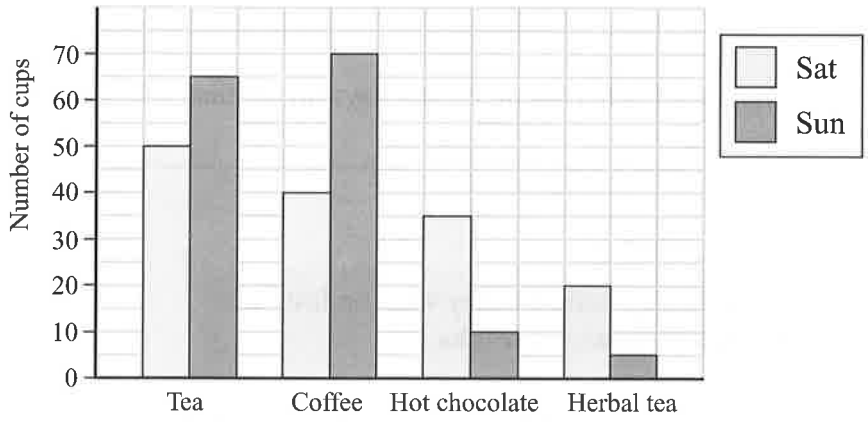

The dual bar chart below shows the number of cups of different hot drinks sold in a cafe last Saturday and Sunday.

a) How many more cups of coffee than tea were sold on Sunday?

.....

[1]

b) Which drink did the cafe sell 25 more cups of on Saturday than Sunday?

.....

[1]

c) On which day were most hot drinks sold in total?

.....

[2]

d) What fraction of the cups of herbal tea were sold on Saturday?
Give your answer in its simplest form.

.....

[1]

[Total 5 marks]

2

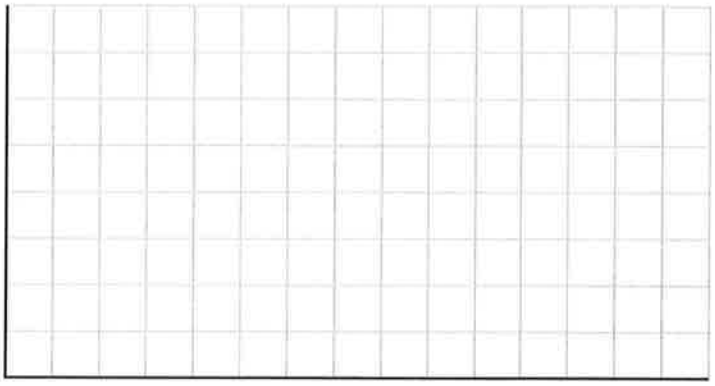

This table shows some information about the favourite sports of some students.

Sport	Students
Football	14
Swimming	5
Athletics	9
Netball	1
Hockey	6

Show this information as a bar chart on the grid below.

[Total 4 marks]

3 This pictogram shows the number of jars of jam sold in a campsite shop in one month. (GRADE 1)

a) Write down one problem with the pictogram.

.....

.....

[1]

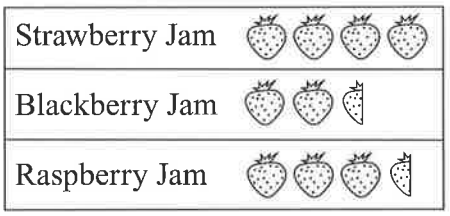

The shop sold 100 jars of jam altogether.

b) How many jars of raspberry jam did it sell?

.....

[4]

[Total 5 marks]

4

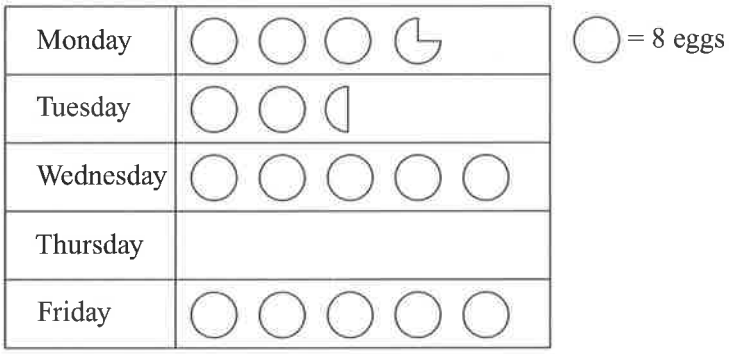

This pictogram shows the number of eggs laid by some chickens at a farm on Monday, Tuesday, Wednesday and Friday.

a) How many eggs were laid on Monday? (GRADE 1)

.....

[1]

b) How many more eggs were laid on Wednesday than Tuesday? (GRADE 1)

.....

[1]

c) 24 eggs were laid on Thursday. Show this information on the pictogram. (GRADE 1)

[1]

The farmer is going to use 40% of the eggs laid on Friday to make sponge cakes.

d) How many eggs is this? (GRADE 3)

.....

[2]

[Total 5 marks]

5 50 people were asked if they've ever been skiing. The table below shows the results.

	Have been skiing	Have not been skiing
Male	15	20
Female	5	10

a) Write down the number of males who have been skiing to the number of males who have not been skiing as a ratio in its simplest form.

.....

[1]

b) What percentage of all the people asked have been skiing?

..... %

[2]

[Total 3 marks]

6

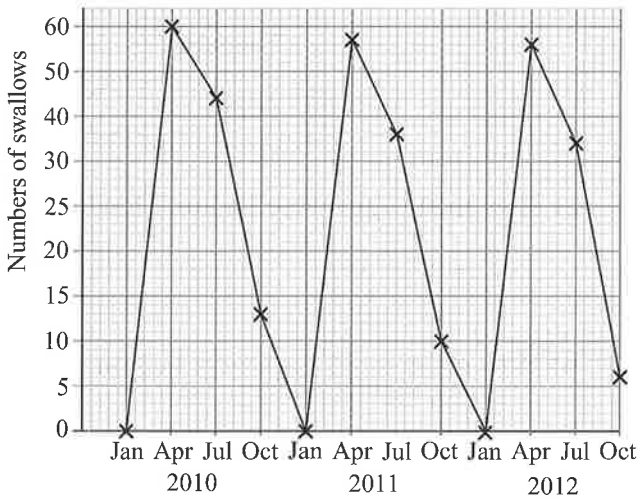

The numbers of swallows seen in Bluebell Wood over three years are shown in the table.

Year	2010				2011				2012			
Month	Jan	Apr	Jul	Oct	Jan	Apr	Jul	Oct	Jan	Apr	Jul	Oct
No. of swallows	0	60	44	13	0	57	36	10	0	56	34	6

This line graph has been drawn to show the data.

a) Write down one reason why this graph is misleading.

.....

.....

.....

[1]

b) Use the table above to describe the repeating pattern in the data.

.....

.....

.....

[1]

[Total 2 marks]

Score: ☐ / **24**

Pie Charts

1

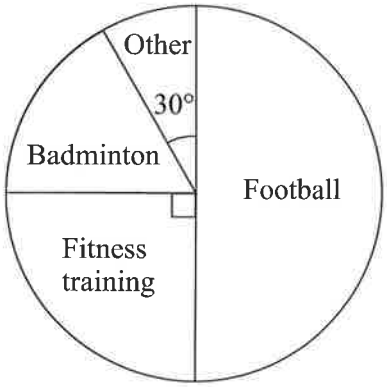

A survey was carried out at a leisure centre to find out which sport people prefer to do. The results are shown in the pie chart.

a) What fraction of people prefer to do fitness training?

.....

[1]

60 people said they prefer to play football.

b) How many people prefer to play badminton?

.....

[2]

[Total 3 marks]

2 A survey was carried out in a local cinema to find out which flavour of popcorn people bought. The results are in the table below.

a)

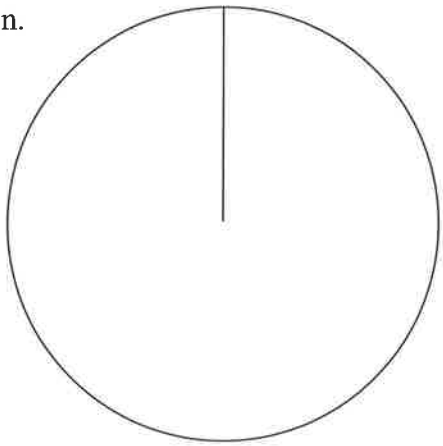

Draw and label a pie chart to represent the information.

Type of popcorn	Number sold
Plain	12
Salted	18
Sugared	9
Toffee	21

[4]

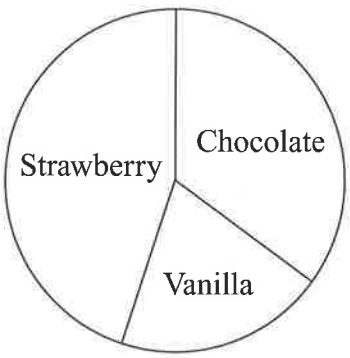

Another survey was carried out to find out which flavour of ice cream people bought. The results are shown in the pie chart below.

Chris compares the two pie charts and says,

> "The results show that more people chose strawberry ice cream than toffee popcorn."

b) Explain whether or not Chris is right.

.....

.....

.....

.....

[1]

[Total 5 marks]

Score: ☐ / **8**

Scatter Graphs

1

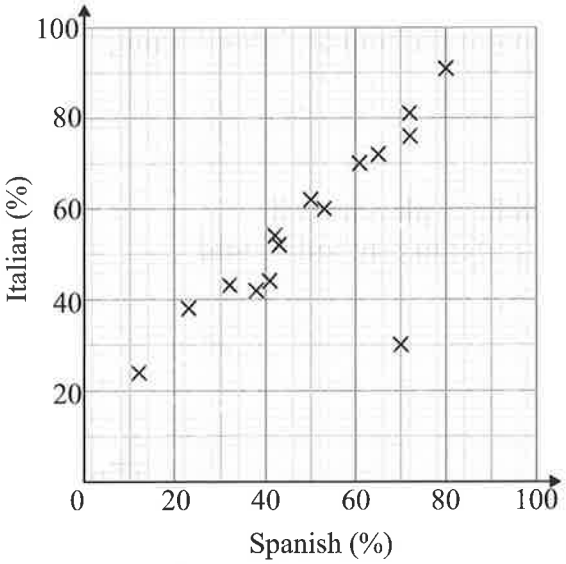

15 pupils in a class study both Spanish and Italian.
Their end of year exam results are shown on the scatter graph below.

a) Circle the point that doesn't follow the trend.

[1]

b) Describe the strength and type of correlation shown by the points that do follow the trend.

.....

.....

[1]

c) Draw a line of best fit for the data.

[1]

[Total 3 marks]

2

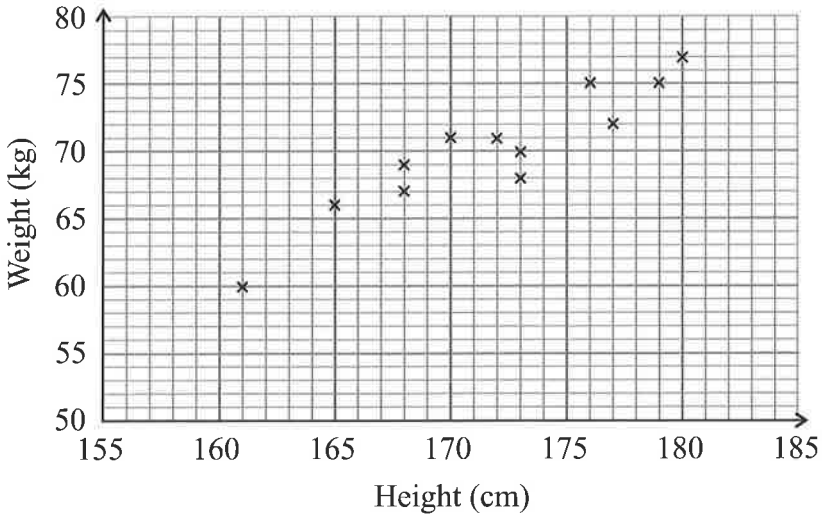

The scatter graph below shows the heights and weights of boys playing in a rugby team.

Two more boys join the team. Their heights and weights are shown in this table.

Player	Height (cm)	Weight (kg)
13	169	70
14	183	76

a) Add the information in the table to the scatter graph.

[1]

b) What fraction of the players have a height of less than 170 cm?

.....

[1]

c) Describe the relationship between the height and weight of the players.

.....

.....

[1]

[Total 3 marks]

3

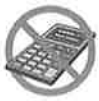

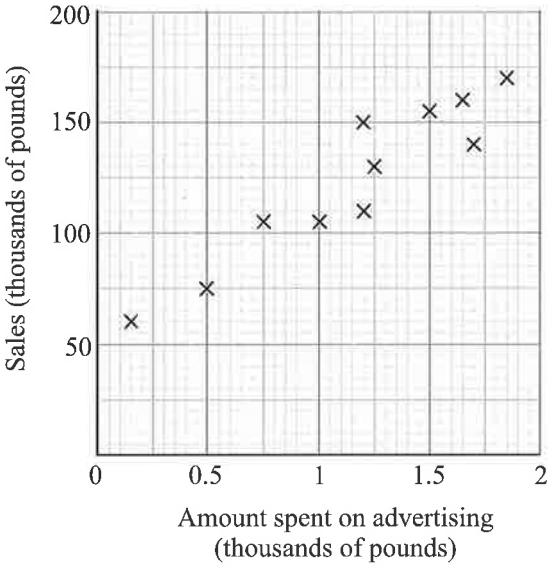

A furniture company is looking at how effective their advertising is.
They are comparing how much they spent on advertising in random months with their total sales value for that month. This information is shown on the graph below.

Make sure you read off the values correctly — the numbers represent thousands of pounds, e.g. 0.5 = £500.

a) Use a line of best fit to estimate how much the company would be likely to spend on advertising in a month where they sold £125 000 worth of furniture.

£ .....

[2]

b) Estimate the monthly sales value if the company spends £600 on advertising.

£ .....

[1]

c) Comment on the reliability of your estimates in parts a) and b).

.....

[1]

d) Next month the company plans to spend £3000 on advertising.
They will use the trend in the data above to predict the sales value for next month.

Explain why this prediction might not be reliable.

.....

.....

[1]

e) An employee says that 'increasing the amount spent on advertising causes sales to increase'.

Explain whether the graph above proves this statement.

.....

.....

[2]

[Total 7 marks]

Score: ☐ / **13**

Grouped Frequency Tables

1 For a science experiment, Bill planted 10 seeds and measured their growth to the nearest cm after 12 days. His results are shown in the table below. GRADE 4

Growth in cm	Number of plants
$0 \le x \le 2$	2
$3 \le x \le 5$	4
$6 \le x \le 8$	3
$9 \le x \le 11$	1

a) Find the modal class.

.....

[1]

b) Find the class which contains the median.

.....

[1]

c) Bill works out that the mean height after 12 days is 12 cm.
Explain why Bill must have made a mistake.

.....

[1]

[Total 3 marks]

2 The table shows the times it took 32 pupils at a school to run a 200 m sprint. GRADE 5

a) Calculate an estimate for the mean time taken.

Time (t seconds)	Frequency	Mid-interval value	Frequency × Mid-interval value
$22 < t \le 26$	4	(22 + 26) ÷ 2 = 24	4 × 24 = ...
$26 < t \le 30$	8		
$30 < t \le 34$	13		
$34 < t \le 38$	6		
$38 < t \le 42$	1		
Total			

Estimate of mean = ... ÷ ..... = ...

..... seconds

[4]

All pupils with a time of 34 seconds or less qualified for the next round.

b) Anya says that fewer than 20% of the pupils failed to qualify for the next round.
Comment on Anya's statement and show working to support your answer.

.....

.....

[2]

[Total 6 marks]

Score: ☐ / 9

Candidate Surname	Candidate Forename(s)

Centre Number	Candidate Number	Candidate Signature

GCSE

Mathematics — Foundation Tier

Paper 1 (Non-Calculator)

Practice Paper

Time allowed: 1 hour 30 minutes

You must have:
Pen, pencil, eraser, ruler, protractor, pair of compasses.
You may use tracing paper.

You are **not allowed** to use a calculator.

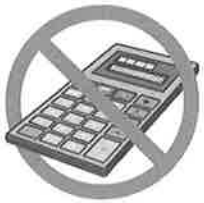

Instructions to candidates

- Use **black** ink to write your answers.
- Write your name and other details in the spaces provided above.
- Answer **all** questions in the spaces provided.
- In calculations show clearly how you worked out your answers.
- Do all rough work on the paper.

Information for candidates

- The marks available are given in brackets at the end of each question.
- You may get marks for method, even if your answer is incorrect.
- There are 26 questions in this paper. There are no blank pages.
- There are 80 marks available for this paper.

Get the answers online

Worked solutions to this practice paper are available online for you to download or print.
Go to **www.cgpbooks.co.uk/gcsemathsanswers** to get them.

Answer ALL the questions.

Write your answers in the spaces provided.

You must show all of your working.

1 Write 0.113 as a fraction.
Circle your answer.

$\frac{113}{100}$ $\frac{113}{10\,000}$ $\frac{113}{1000}$ $\frac{13}{100}$

[Total 1 mark]

2 Write the ratio 40 : 25 in its simplest form.

.....

[Total 1 mark]

3

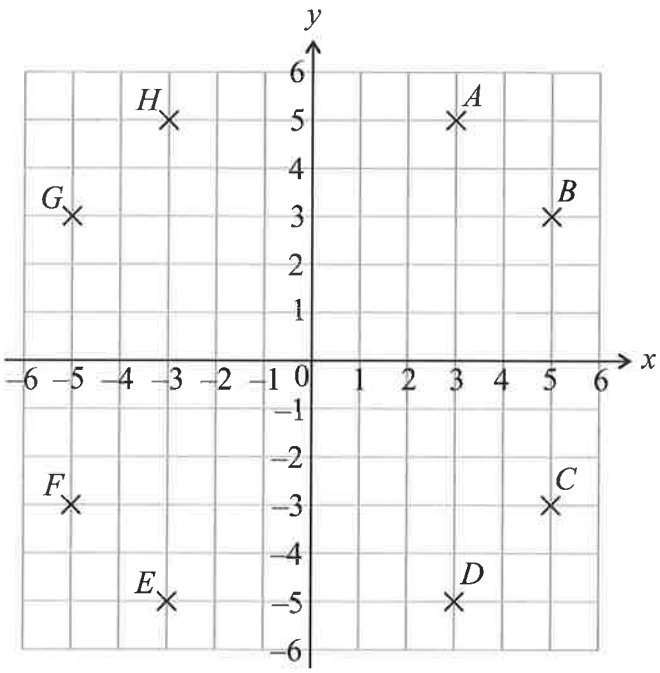

Eight points are shown plotted on the grid.

(a) Circle the point that has coordinates (–5, –3).

C *E* *F* *G*

[1]

(b) Circle the equation of the straight line that passes through points *A* and *D*.

$x = 3$ $x + y = 3$ $y = 3x$ $y = 3$

[1]

[Total 2 marks]

4 Convert 3.97 km into m.

..... m

[Total 1 mark]

---

5 Karl has five number cards.

–6	6	–8	–12	2

(a) Write Karl's number cards in order, starting with the lowest.

lowest ....., ..., ..., ..., ... highest

[1]

(b) Use two of Karl's number cards to make this calculation correct.

..... – ..... = 10

[1]

[Total 2 marks]

---

6 Beth has some 5p and 10p coins.

Coin	Number
5p	28
10p	41

She changes her coins for 50p coins at the bank.

How many 50p coins does she receive?

.....

[Total 3 marks]

---

7 Calculate

$$\frac{1.2 - 0.2 \times 4}{0.05}$$

.....

[Total 2 marks]

8

If you add a multiple of 3 to a multiple of 6, you always get a multiple of 9.

Give an example to show that this statement is not true.

.....

.....

[Total 1 mark]

---

9 (a) Simplify $11a + 5b - 2a + 2b$
Circle your answer.

$13a + 3b$ $\quad$ $9a + 7b$ $\quad$ $13a + 7b$ $\quad$ $16ab$

[1]

(b) Simplify $2a \times 3a$
Circle your answer.

$5a$ $\quad$ $6a$ $\quad$ $5a^2$ $\quad$ $6a^2$

[1]

[Total 2 marks]

---

10 Chloe invests £300 in a bank account.
The account pays 2% simple interest each year.

Work out how much money she has in her account after 4 years.

£ .....

[Total 3 marks]

11

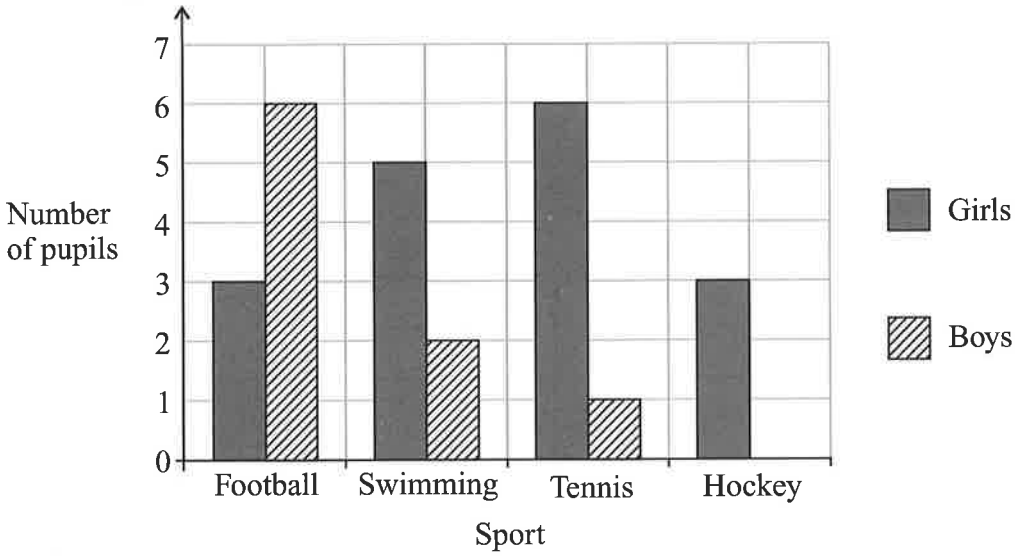

The dual bar chart below shows the favourite sports of the pupils in a class.

One bar is missing.

There are 30 children in the class.

(a) Draw the missing bar to show the number of boys whose favourite sport is Hockey.

[2]

(b) One child is chosen at random from the class.
Find the probability that their favourite sport is swimming.

.....

[2]

(c) What is the ratio of the number of boys who chose swimming to the number of girls who chose tennis? Give your answer in its simplest form.

.....

[2]

[Total 6 marks]

---

12 Decide whether the sequence is an arithmetic or geometric progression, and write down in words the rule to get from one term to the next.

2, 8, 32, 128...

Arithmetic ☐ Geometric ☐

Rule: .....

.....

[Total 2 marks]

13

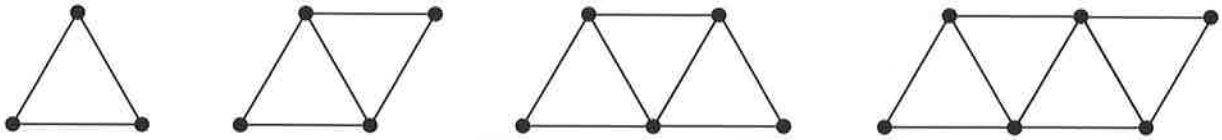

The diagram shows the first four patterns in a sequence.

Pattern 1 Pattern 2 Pattern 3 Pattern 4

(a) Complete the table.

	Number of triangles	Number of dots	Number of lines
Pattern 1	1	3	3
Pattern 2	2	.....	5
Pattern 3	.....	5	.....
Pattern 4	4	.....	.....

[1]

(b) Work out the number of lines in pattern 10.

.....

[2]

(c) (i) Find a formula for the number of dots D in Pattern n.

.....

[2]

(ii) Find the number of dots in pattern 200.

.....

[1]

[Total 6 marks]

14

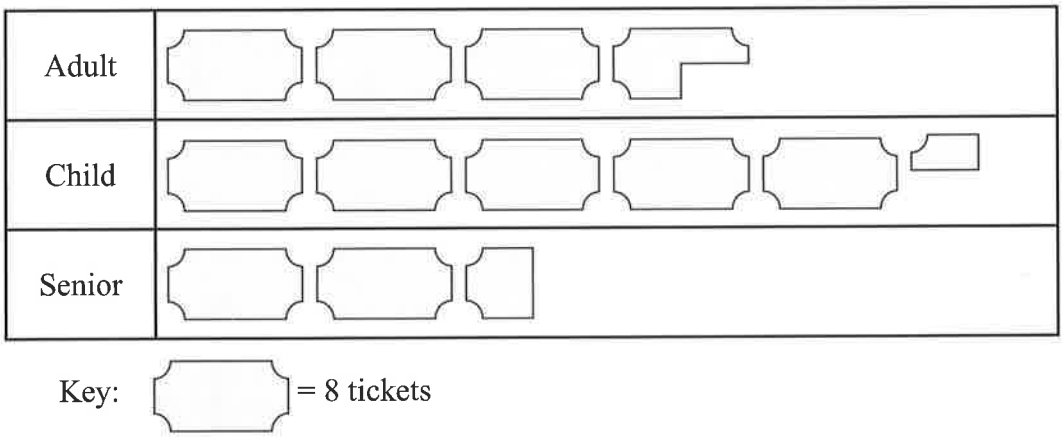

A theatre sells three types of tickets.

Ticket type	Cost
Adult	£9
Child	£5
Senior	£6.50

The pictogram shows the number of tickets of each type sold for one performance.

How much money did the theatre make from all the ticket sales for this performance?

£ .....

[Total 6 marks]

15

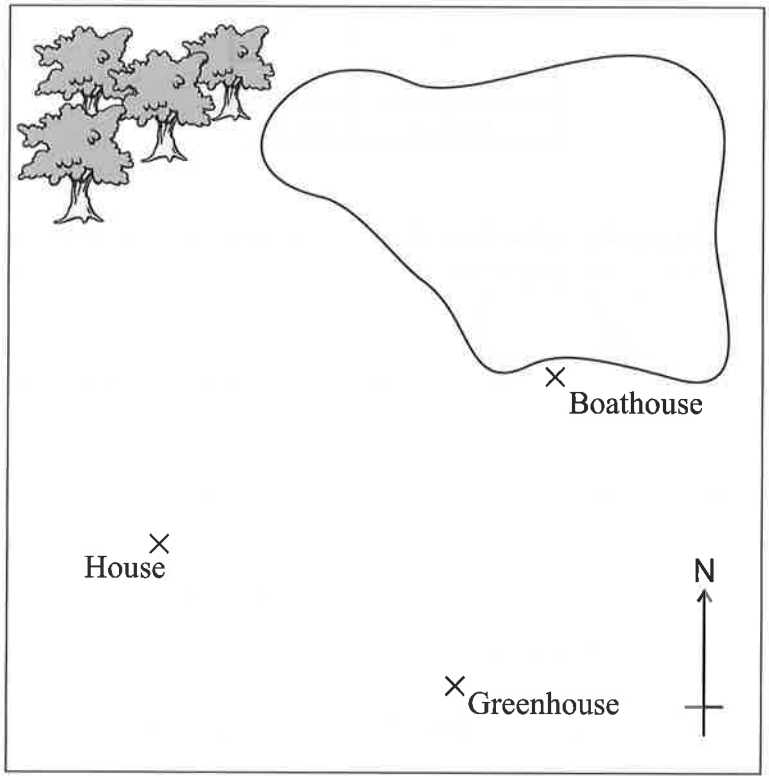

The scale drawing shows the gardens of a country house.

Scale: 1 cm = 100 metres

(a) Find the three-figure bearing of the boathouse from the house.

..... °

[1]

(b) Find the actual distance from the boathouse to the greenhouse.

..... metres

[2]

(c) A summerhouse is

450 metres from the house
700 metres from the greenhouse

Plot with a cross (×) the position of the summerhouse on the map.
Do not rub out your construction lines.

[2]

[Total 5 marks]

16 Angie makes wedding cakes with three tiers.

She needs 800 grams of sultanas to make the bottom tier of a cake.
The middle tier needs 75% of the ingredients required for the bottom tier.
The top tier needs 50% of the ingredients of the bottom tier.

Angie needs to make five wedding cakes. She has 8 kilograms of sultanas.

Does Angie have enough sultanas to make five cakes? Show your working.

[Total 5 marks]

---

17 Carrots cost 69p per kilogram.
Ahmed buys 2.785 kilograms of carrots.

(a) Estimate the cost, in pence, of his carrots.
Show the numbers you use to work out your estimate.

..... p
[2]

(b) Is your estimate in (a) bigger or smaller than the actual cost?
Tick the correct answer.

Bigger ☐ Smaller ☐

Explain your answer.

.....

.....

[1]

[Total 3 marks]

18

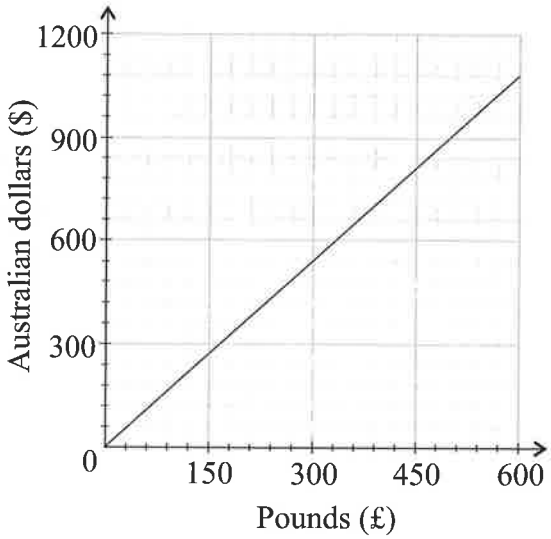

The graph can be used to convert between pounds (£) and Australian dollars ($).

Jack goes on holiday to Australia and China.

(a) He changes £300 into Australian dollars ($).
How many Australian dollars does he get for £300?

$ .....

[1]

(b) He spends $390 of his money while in Australia.
He converts the rest of his Australian dollars into Chinese yuan using the exchange rate

1 Australian dollar = 6 Chinese yuan

How many Chinese yuan does Jack get?

..... yuan

[2]

[Total 3 marks]

---

19 Work out the value of k if

$$k \times 3^{-2} = 4$$

k = ...

[Total 2 marks]

---

20 The diagram shows an isosceles triangle.

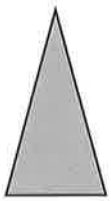

Three of these isosceles triangles fit together with three squares around a point O.

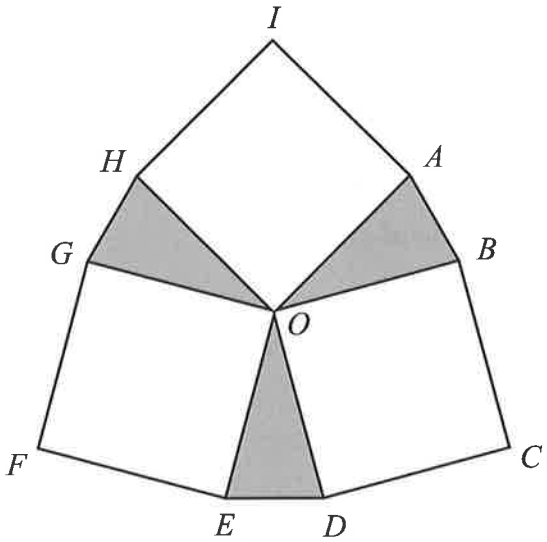

Show clearly that angle $OAB = 75°$.

[Total 4 marks]

21 Work out $1\frac{2}{3} \times 1\frac{5}{8}$. Give your answer as a mixed number.

.....

[Total 3 marks]

22 Write 594 000 000 000 in standard form.

.....

[Total 1 mark]

23 A school records the proportion of boys and girls in three different year groups.

In Year 9, $\frac{9}{20}$ of the pupils are girls.

In Year 10, 49% of the pupils are girls.

In Year 11, the ratio of girls : boys is 12 : 13.

Which year has the largest proportion of girls?

.....

[Total 3 marks]

24

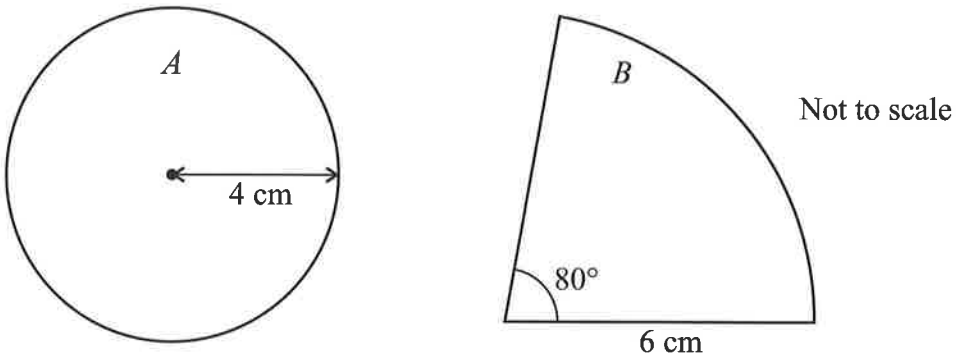

The diagram shows a circle A and a sector B.

Show that the area of A is twice the area of B.

[Total 4 marks]

25

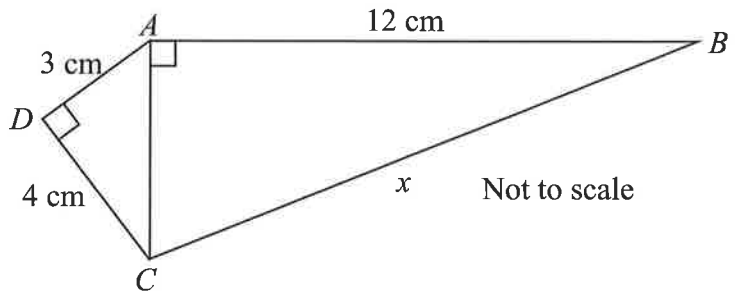

Quadrilateral *ABCD* is made up of two right-angled triangles, *ABC* and *ACD*.

(a) Find the length of the side labelled x.

..... cm
[4]

(b) Find the area of quadrilateral *ABCD*.

..... cm^2
[2]
[Total 6 marks]

26 Solve the simultaneous equations

$$3x + 2y = 17$$
$$2x + y = 10$$

$x =$ .....

$y =$ .....
[Total 3 marks]

[TOTAL FOR PAPER = 80 MARKS]

Candidate Surname	Candidate Forename(s)

Centre Number	Candidate Number	Candidate Signature

GCSE

Mathematics — Foundation Tier

Paper 2 (Calculator)

Practice Paper

Time allowed: 1 hour 30 minutes

You must have:
Pen, pencil, eraser, ruler, protractor, pair of compasses.
You may use tracing paper.

You **may use** a calculator.

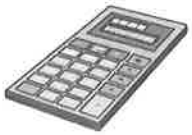

Instructions to candidates

- Use **black** ink to write your answers.
- Write your name and other details in the spaces provided above.
- Answer **all** questions in the spaces provided.
- In calculations show clearly how you worked out your answers.
- Do all rough work on the paper.
- Unless a question tells you otherwise, take the value of π to be 3.142, or use the π button on your calculator.

Information for candidates

- The marks available are given in brackets at the end of each question.
- You may get marks for method, even if your answer is incorrect.
- There are 28 questions in this paper. There are no blank pages.
- There are 80 marks available for this paper.

Get the answers online

Worked solutions to this practice paper are available online for you to download or print.
Go to **www.cgpbooks.co.uk/gcsemathsanswers** to get them.

Answer ALL the questions.

Write your answers in the spaces provided.

You must show all of your working.

1 Write $\frac{3}{5}$ as a percentage.
Circle your answer.

6% 30% 15% 60%

[Total 1 mark]

2

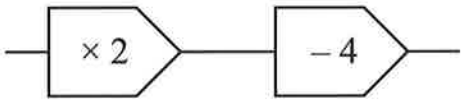

A function is represented by this number machine.

The **output** of the machine is 20. Circle the input.

8 12 14 36

[Total 1 mark]

3 Complete this bill.

Barbara's Café

Menu Item	Number Ordered	Cost per Item	Total
Tea	2	£1.25	£2.50
Coffee	.....	£1.60	£9.60
Cake	4	£.....	£5.20
Tip			£2.50
		Total cost	£.....

[Total 3 marks]

4 (a) Draw a line to match each shape to its number of **surfaces**.

cone	4
	3
sphere	
	2
cylinder	1

[2]

(b) Write down the number of **vertices** for a triangular prism.

.....

[1]

[Total 3 marks]

---

5 (a) Calculate

$$\sqrt{12.2} + (1.1 + 3.6)^3$$

Write down all the digits on your calculator.

.....

[1]

(b) Round your answer to (a) to two decimal places.

.....

[1]

[Total 2 marks]

6

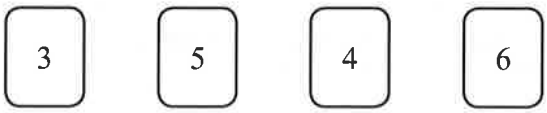

Kamil has these four number cards.

List the eight even numbers greater than 4000 Kamil can make by rearranging all four cards.

[Total 2 marks]

7 Circle the number below that is both a square number and a cube number.

16 27 64 25 8 100

[Total 1 mark]

---

8 (a) Expand

$$4(a + 2)$$

.....

[1]

(b) Factorise

$$y^2 + 5y$$

.....

[1]

[Total 2 marks]

---

9 The ages (in years) of seven children are

6 12 9 6 5 7 11

(a) Find the median age.

.....

[1]

(b) Find the mean age.

.....

[2]

[Total 3 marks]

10

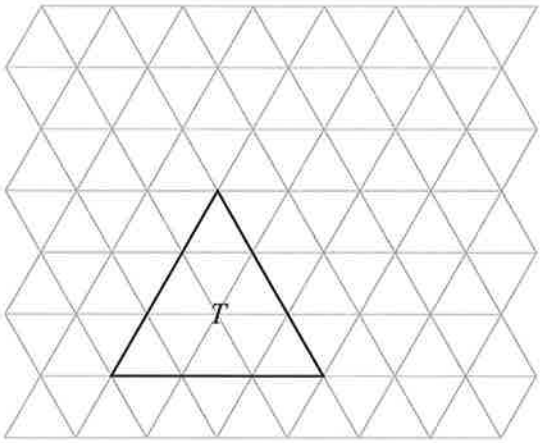

An equilateral triangle T is shown on the grid.

(a) Another triangle congruent to T is joined to T to form a quadrilateral.
Write down the number of lines of symmetry of the quadrilateral.

.....
[1]

(b)

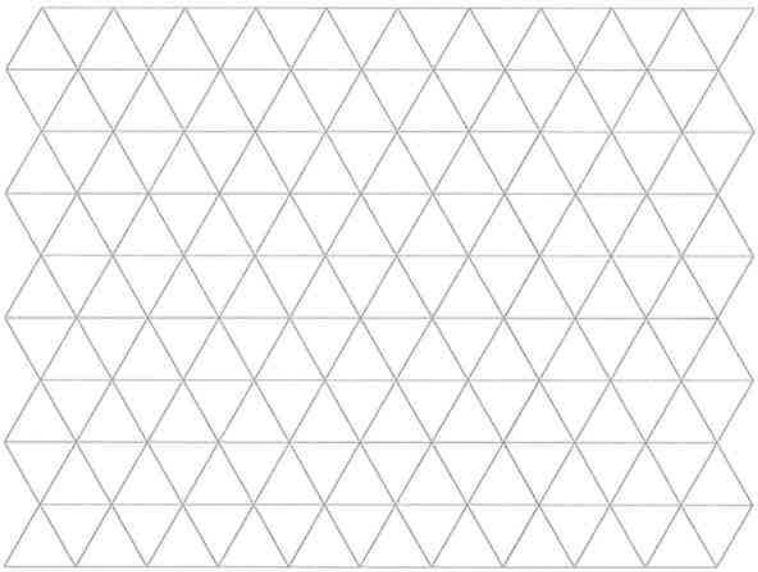

Show on the grid how four triangles congruent to T can be joined together to form a shape with rotational symmetry of order 3.

[1]
[Total 2 marks]

11 Work out 185% of £3500.

£ .....
[Total 2 marks]

12 Sandra attends a job interview at a school.
The school refunds her travelling expenses if she uses the cheapest possible method of transport.

There are two methods of transport that Sandra can use to attend the interview.

Method 1: By car	**Method 2: By car and train**
Sandra lives 27 miles from the school.	Sandra lives 4 miles from the station. The cost of a return train ticket is £17.60.

The school refunds car travel at a rate of 40p per mile.

Which method should Sandra use to travel to her interview and home again if she wants a refund for her expenses?

Show how you work out your answer.

[Total 3 marks]

---

13 A car park contains 28 cars and 16 motorbikes.

$\frac{3}{4}$ of the cars and $\frac{3}{8}$ of the motorbikes are red.
A red vehicle is chosen at random.

What is the probability that it is a car? Give your answer as a fraction in its simplest form.

.....

[Total 3 marks]

---

14 (a) Complete the table of values for $y = 7 - 2x$.

x	–2	–1	0	1	2	3	4
y		9	7			1	

[2]

(b)

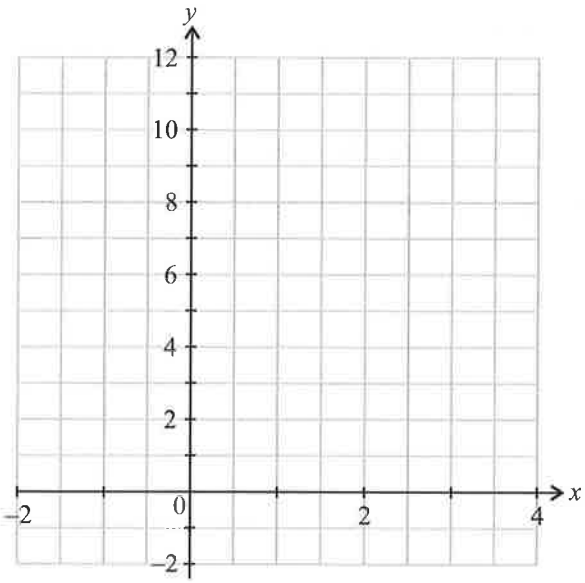

Draw the graph of $y = 7 - 2x$ for values of x between –2 and 4.

[2]

(c) What is the gradient of the line $y = 7 - 2x$?
Circle your answer.

–2 –1 2 7

[1]

[Total 5 marks]

---

15 Solve the equation $3(2x - 4) = 2x + 8$

$x =$ .....

[Total 3 marks]

---

16 Kieron works out $5 \times \frac{2}{3}$ and gets the answer $\frac{10}{15}$.
Explain what mistake Kieron has made in calculating his answer.

.....

.....

[Total 1 mark]

17

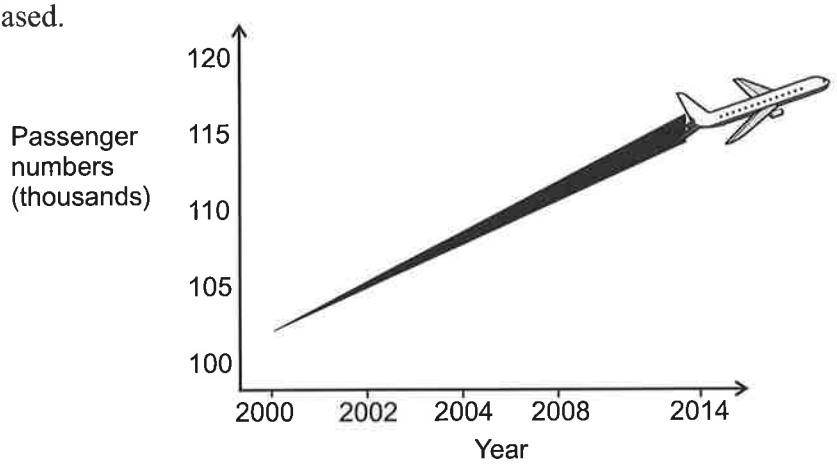

The budget airline 'Fly By Us' produces this graph to show how their passenger numbers have increased.

Give three different criticisms of the graph.

Criticism 1 .....

.....

Criticism 2 .....

.....

Criticism 3 .....

.....

[Total 3 marks]

18

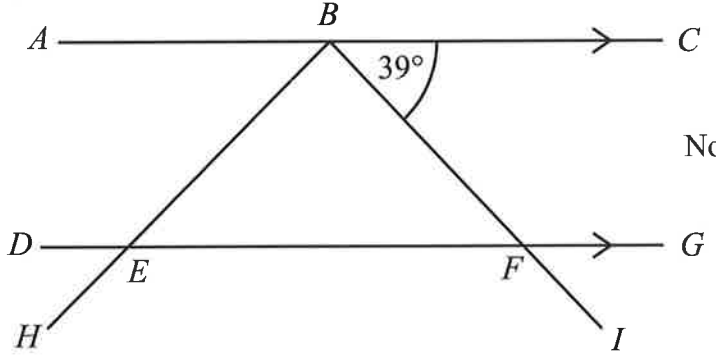

AC and *DG* are straight lines.

Not to scale

BH is perpendicular to *BI*.

Work out the size of angle *DEH*.
Show how you work out your answer.

.....°

[Total 3 marks]

19

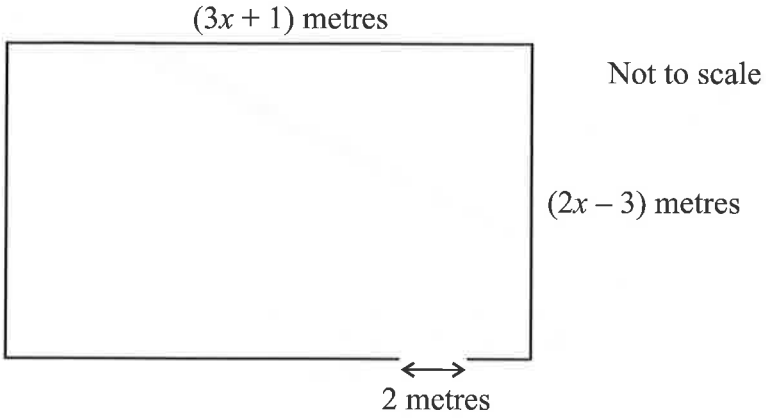

Jimmy has a rectangular vegetable garden measuring $(3x + 1)$ metres by $(2x - 3)$ metres.

Jimmy wants to put a fence around the outside of the garden.

He needs a 2 metre gap along one edge so that he can get in and out.

(a) Show that the length of the fence, L m, is given by the formula $L = 10x - 6$.

[2]

(b) Show that L is always an even number when x is a whole number.

[2]

[Total 4 marks]

20

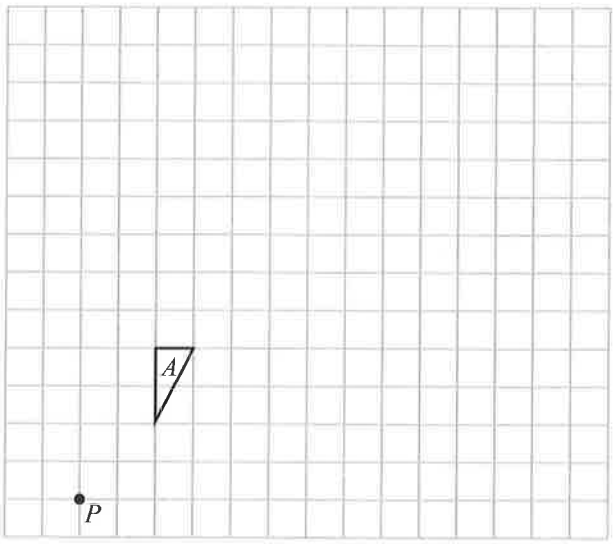

Enlarge triangle A by scale factor 3, centre P.

Label the image B.

[Total 2 marks]

21

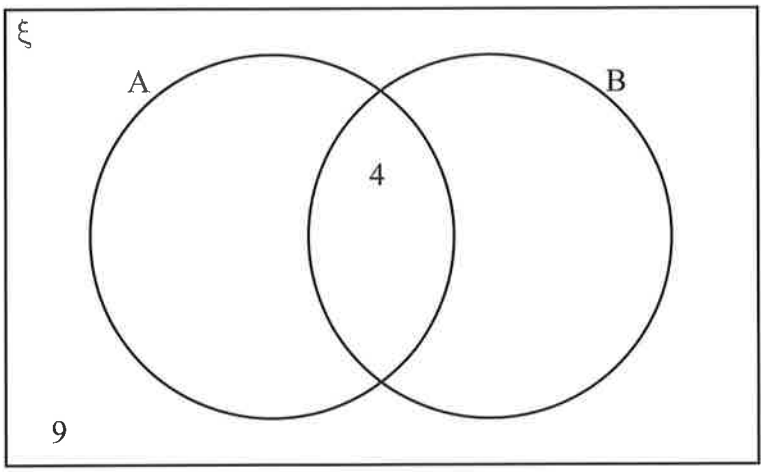

$\xi = \{1, 2, 3, \ldots, 10\}$
$A = \{x : 2 < x \leq 6\}$
$B = \{x : x \text{ is a factor of } 12\}$

Complete the Venn diagram to show the elements of each set.

[Total 3 marks]

---

22 Orange juice and lemonade are mixed in the ratio 3 : 5 to make orangeade.

Orange juice costs £1.60 per litre.
Lemonade costs £1.20 per litre.

What is the cost of making 18 litres of orangeade?

£ .....

[Total 4 marks]

---

23 Make x the subject of the formula

$$y = \frac{x^2 - 2}{5}$$

.....

[Total 2 marks]

24

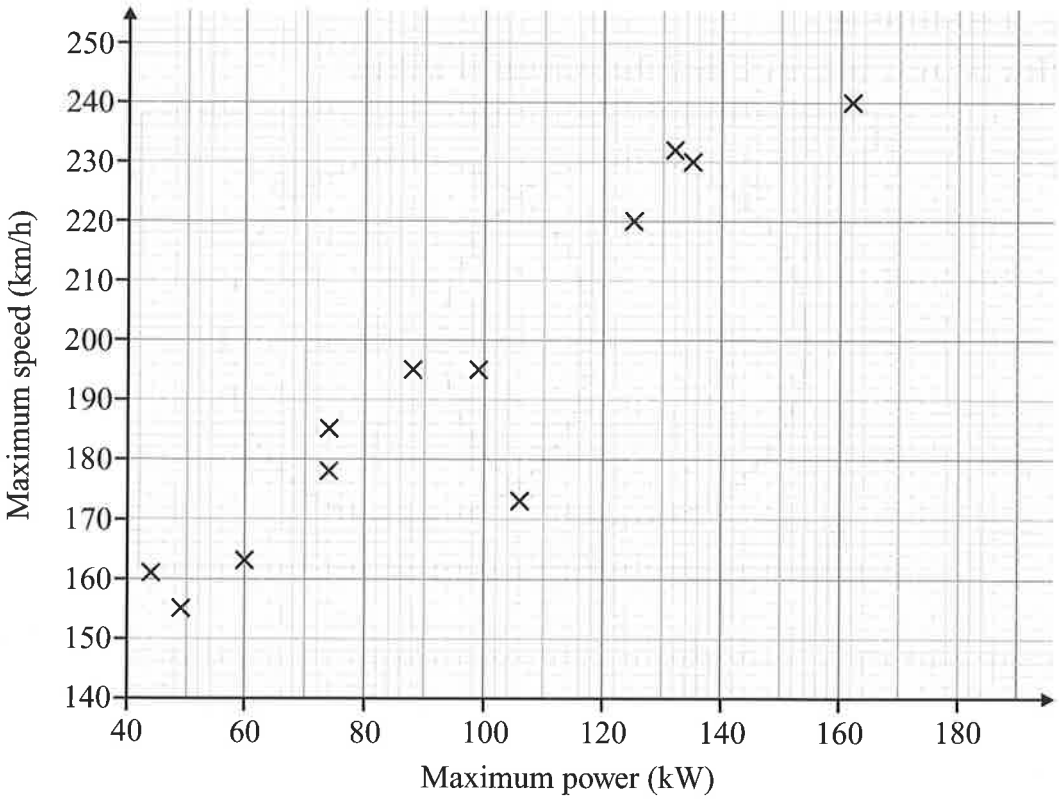

The scatter graph shows the maximum power (in kW) and the maximum speed (in km/h) of a sample of cars.

(a) One of the cars has a maximum speed of 220 km/h.
Write down the maximum power of this car.

..... kW
[1]

(b) One of the points is an outlier as it does not fit in with the trend.
Draw a ring around this point on the graph.

[1]

(c) Ignoring the outlier, describe the correlation shown on the scatter graph.

..... correlation
[1]

(d) A different car has a maximum power of 104 kW.
By drawing a suitable line on your scatter graph, estimate the maximum speed of this car.

..... km/h
[2]

(e) Explain why it may not be reliable to use the scatter graph to estimate the maximum speed of a car with a maximum power of 190 kW.

.....

.....

[1]
[Total 6 marks]

25 Ollie and Amie each have an expression.

Ollie	Amie
$(x + 4)^2 - 1$	$(x + 5)(x + 3)$

Show clearly that Ollie's expression is equivalent to Amie's expression.

[Total 3 marks]

26

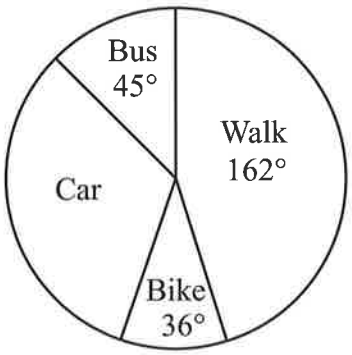

A company consists of 80 office assistants and a number of managers.

The pie chart shows how the 80 office assistants travel to work.

Office Assistants

(a) How many office assistants travel to work by car?

.....
[2]

18 of the managers travel by car.
Overall, 40% of the people in the company travel by car.

(b) Work out how many people there are in the company.

.....
[2]

[Total 4 marks]

27

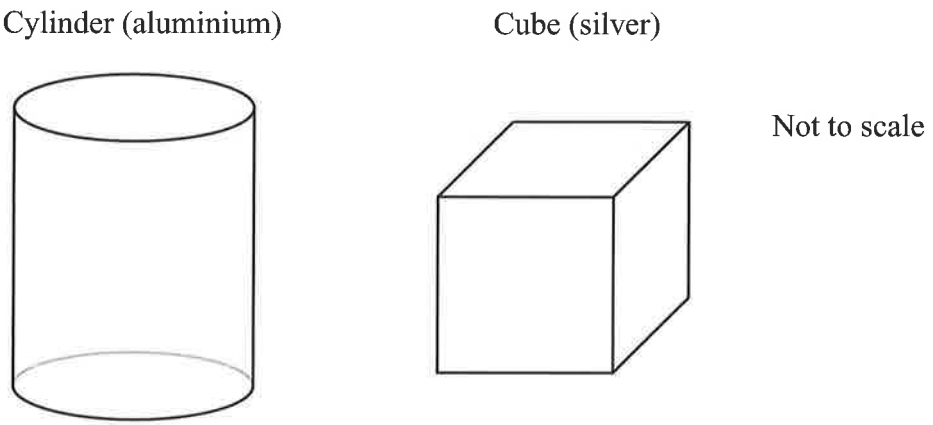

The diagram shows a solid aluminium cylinder and a solid silver cube.

- The volume of the cylinder is 1180 cm^3.
- The cylinder and the cube have the same mass.
- The density of aluminium is 2.7 g/cm^3 and the density of silver is 10.5 g/cm^3.

(a) Calculate the mass of the cylinder.

..... g
[2]

(b) Calculate the side length of the cube. Give your answer correct to two significant figures.

..... cm
[4]

[Total 6 marks]

28

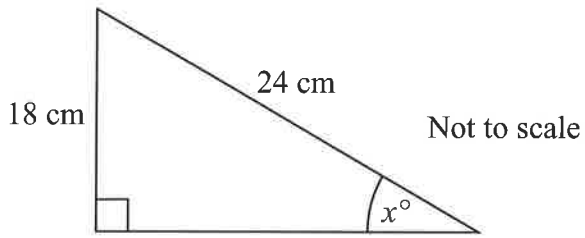

The diagram shows a right-angled triangle.

Calculate the value of x. Give your answer correct to 1 decimal place.

x = ...
[Total 3 marks]

[TOTAL FOR PAPER = 80 MARKS]

Candidate Surname	Candidate Forename(s)

Centre Number	Candidate Number	Candidate Signature

GCSE

Mathematics — Foundation Tier

Paper 3 (Calculator)

Practice Paper

Time allowed: 1 hour 30 minutes

You must have:
Pen, pencil, eraser, ruler, protractor, pair of compasses.
You may use tracing paper.

You may use a calculator.

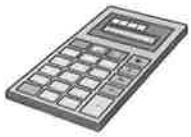

Instructions to candidates

- Use **black** ink to write your answers.
- Write your name and other details in the spaces provided above.
- Answer **all** questions in the spaces provided.
- In calculations show clearly how you worked out your answers.
- Do all rough work on the paper.
- Unless a question tells you otherwise, take the value of π to be 3.142, or use the π button on your calculator.

Information for candidates

- The marks available are given in brackets at the end of each question.
- You may get marks for method, even if your answer is incorrect.
- There are 28 questions in this paper. There are no blank pages.
- There are 80 marks available for this paper.

Get the answers online

Worked solutions to this practice paper are available online for you to download or print.
Go to **www.cgpbooks.co.uk/gcsemathsanswers** to get them.

Answer ALL the questions.

Write your answers in the spaces provided.

You must show all of your working.

1 Write one of the signs <, =, or > on each answer line to make a true statement.

0.4 ..... 0.34

$\frac{3}{4}$ 0.75

7% 0.7

[Total 2 marks]

2

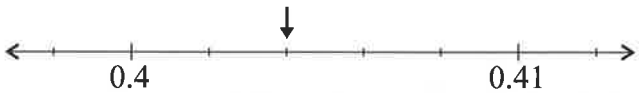

The diagram shows part of a number line.

Circle the number the arrow points to.

0.42 0.44 0.402 0.404

[Total 1 mark]

---

3 Round 20 758 to the nearest 100.

.....

[Total 1 mark]

---

4 What number is 12 less than –4.2?

.....

[Total 1 mark]

---

5 Circle the number below that has exactly four factors.

2 3 5 8 9 12

[Total 1 mark]

---

6 24 pupils take a violin exam. Their marks are shown below.

110	103	115	134	121	98
128	112	107	112	125	132
114	102	125	93	120	120
106	111	99	98	127	115

The certificate each pupil receives depends upon their mark.

Result of exam	**Mark**
Fail	Under 100
Pass	100 – 119
Merit	120 – 129
Distinction	130 and above

(a) Complete the table to show the number of pupils achieving each result.
The first row has been filled in for you.

Result of exam	**Tally**	**Frequency**
Fail	||||	4
Pass		
Merit		
Distinction		
	Total:	**24**

[2]

(b) What fraction of the pupils failed the exam? Give your fraction in its simplest form.

.....

[2]

(c)

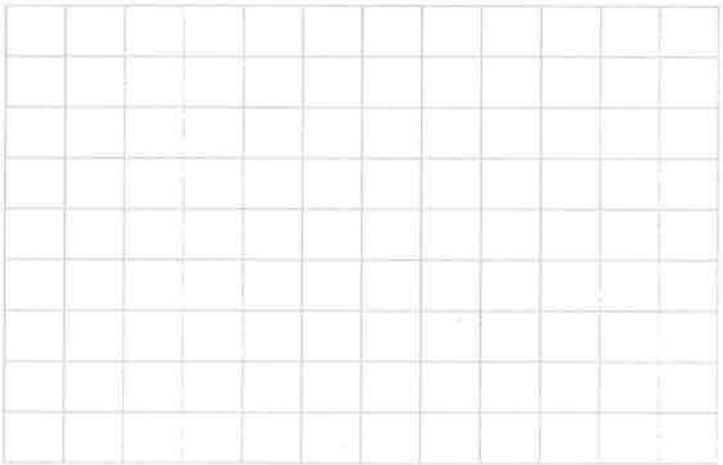

Draw on the grid a suitable diagram to show the number of pupils achieving each result.

[3]

[Total 7 marks]

7 A pencil case contains 10 coloured pencils.

1 pencil is yellow.
2 pencils are red.
The other pencils are either green or blue.

Carla picks one coloured pencil at random.
She has the same chance of picking a green pencil as a red pencil.

Circle the word that describes the probability of picking:

(a) a black pencil,

impossible unlikely evens likely

[1]

(b) a blue pencil.

impossible unlikely evens likely

[1]

[Total 2 marks]

---

8 Here are the names of four types of quadrilateral.

Parallelogram	Square	Trapezium	Kite

Choose from this list the quadrilateral that has:

(a) exactly one pair of parallel sides,

.....

[1]

(b) no lines of symmetry, but rotational symmetry of order 2.

.....

[1]

[Total 2 marks]

---

9 Circle the vector that translates a shape 5 units **left**.

$\begin{pmatrix} -5 \\ 0 \end{pmatrix}$ $\begin{pmatrix} 5 \\ 0 \end{pmatrix}$ $\begin{pmatrix} 0 \\ 5 \end{pmatrix}$ $\begin{pmatrix} 0 \\ -5 \end{pmatrix}$

[Total 1 mark]

---

10 Rick multiplies three different numbers together and gets 90.
One of his numbers is a square number, and the other two are prime numbers.
What are the three numbers he uses?

.....

[Total 3 marks]

---

11 Nigel sees this recipe for cupcakes.

Recipe for 12 cupcakes
140 grams butter
140 grams flour
132 grams sugar
2 eggs
1 tablespoon milk

Nigel wants to make 30 cupcakes. How much sugar does he need?

..... g

[Total 2 marks]

12

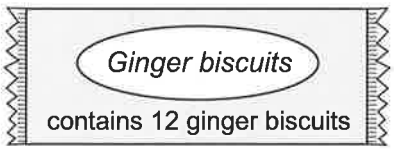

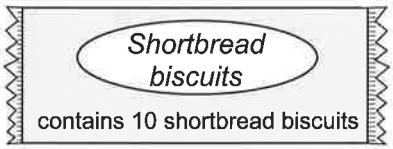

Ajay buys some packets of ginger biscuits.
Jane buys some packets of shortbread biscuits.

Ajay and Jane buy the same number of biscuits.

What is the smallest number of packets of shortbread biscuits Jane could have bought?

..... packets

[Total 3 marks]

---

13 Mary is preparing cream teas for 30 people.

Each person needs 2 scones, 1 tub of clotted cream and 1 small pot of jam.

She has £35 to buy everything.

A pack of 10 scones costs £1.35
A pack of 6 tubs of clotted cream costs £2.95
Each small pot of jam costs 40p

Will she have enough money? Show how you work out your answer.

.....

[Total 5 marks]

14

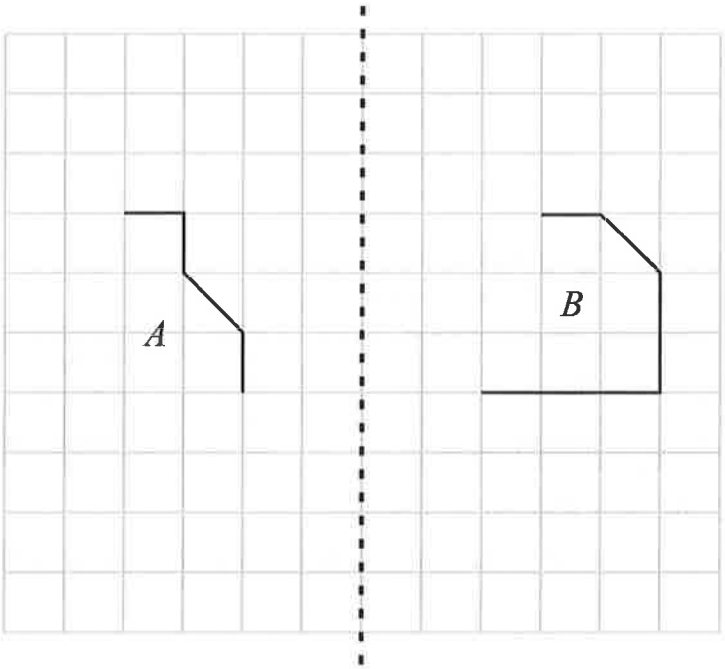

The grid shows part of two shapes, *A* and *B*.

B is the reflection of *A* in the mirror line.

Complete both shapes.

[Total 2 marks]

15

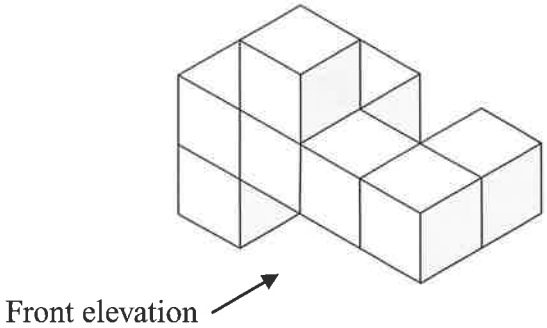

The diagram shows an object made from 8 centimetre cubes.

Draw on the grids below the plan view and the front elevation of the object.

Plan view

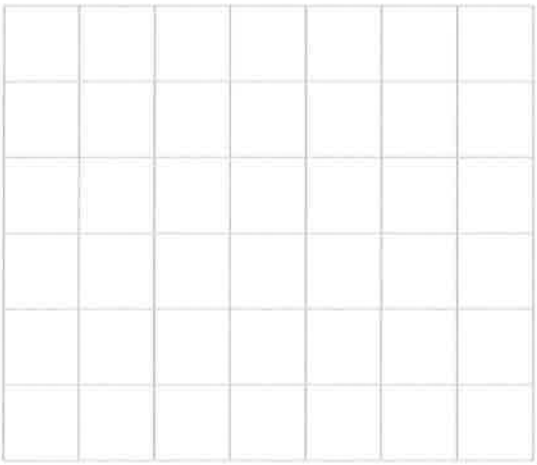

Front elevation

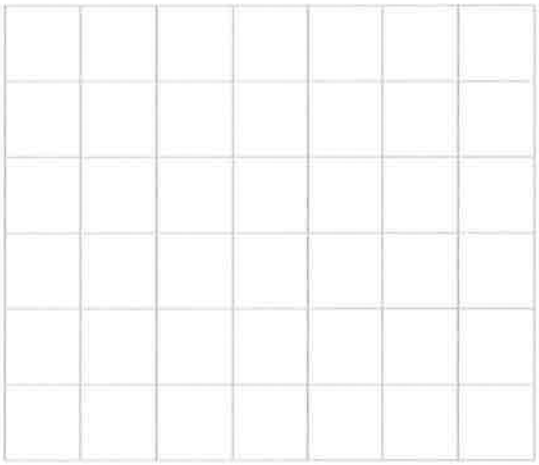

[Total 2 marks]

16

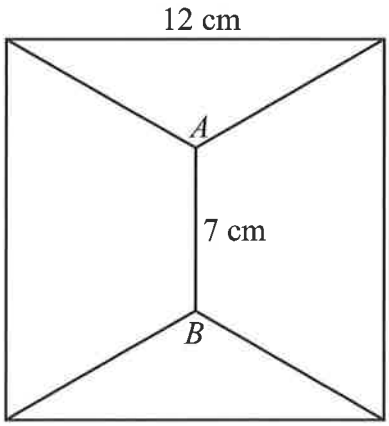

Two congruent trapeziums and two triangles fit inside a square of side 12 cm as shown.

Not to scale

$AB = 7$ cm

Work out the area of each trapezium.

..... cm^2

[Total 2 marks]

17

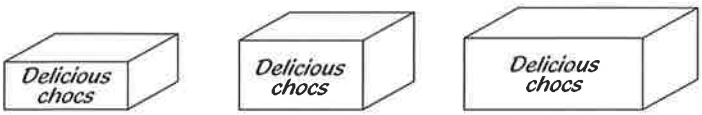

A chocolate manufacturer makes boxes of chocolates in three different sizes.

Box A Box B Box C

Box A contains c chocolates.
Box B contains 4 more chocolates than Box A.
Box C contains twice as many chocolates as Box B.
Altogether there are 60 chocolates.

Work out how many chocolates there are in each box.

Box A: .....

Box B: .....

Box C: .....

[Total 5 marks]

18 Simplify

(a) $y \times y \times y$

.....

[1]

(b) $n^6 \div n^2$

.....

[1]

(c) $(a^4)^3$

.....

[1]

[Total 3 marks]

19

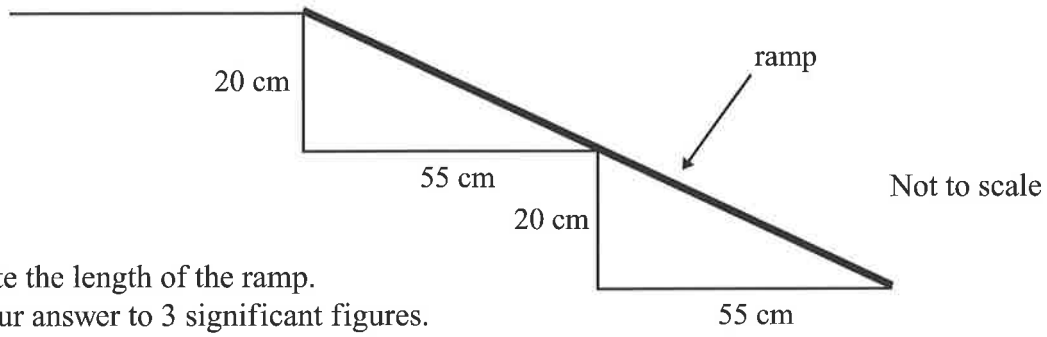

The diagram shows a ramp placed against two steps.

Calculate the length of the ramp.
Give your answer to 3 significant figures.

..... cm

[Total 3 marks]

---

20 A route between Guilford and Bath has a distance of 180 kilometres.
Dave drives from Guilford to Bath. He takes 3 hours.

Olivia drives the same route. Her average speed is 15 kilometres per hour faster than Dave's.

(a) How long does it take Olivia to drive from Guilford to Bath?
Give your answer in hours and minutes

..... hours ..... minutes

[3]

(b) Why is it important to your calculation that Olivia drives the same route as Dave?

.....

.....

[1]

[Total 4 marks]

---

21 (a) Complete the table of values for $y = x^2 + x - 2$.

x	−3	−2	−1	0	1	2	3
y		0	−2	−2			10

[2]

(b)

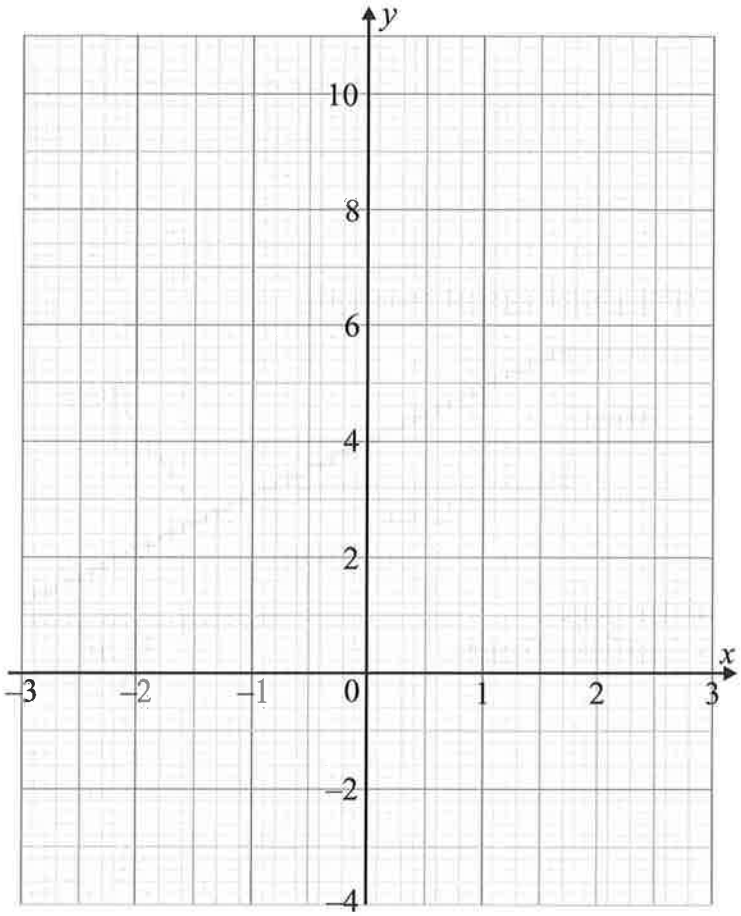

Draw on the grid the graph of $y = x^2 + x - 2$ for values of x between −3 and 3.

[2]

[Total 4 marks]

22 The ratio of angles in a triangle is 2 : 3 : 5.
Show that this a right-angled triangle.

[Total 3 marks]

23

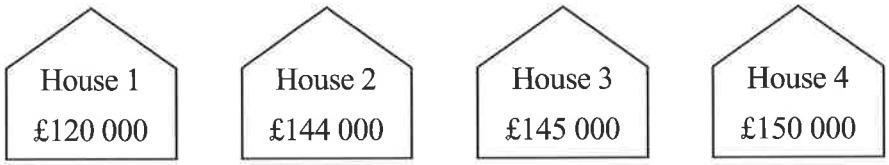

The values of four houses at the start of 2013 are shown.

(a) Which house has a value 25% higher than House 1?

House .....

[1]

(b) At the start of 2015, the value of House 2 is £161 280.
Find the percentage increase in the value of House 2.

..... %

[3]

[Total 4 marks]

---

24 Anna and Carl each think of a sequence of numbers.

Anna's sequence	**Carl's sequence**
4th term = 17 Term-to-term rule is Add 3	Term-to-term rule is Add 6

The 1st term of Anna's sequence is double the 1st term of Carl's sequence.

Work out the 5th term of Carl's sequence.

.....

[Total 3 marks]

---

25 (a) Factorise $x^2 + 7x - 18$.

.....

[2]

(b) Solve the equation $x^2 + 7x - 18 = 0$.

$x =$ ..... or $x =$ .....

[1]

[Total 3 marks]

---

26 George has two fair spinners.

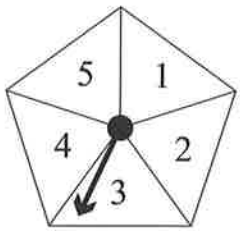

1st spinner

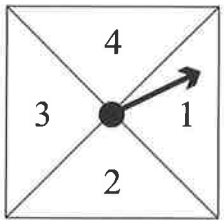

2nd spinner

He spins each spinner once and records whether the score is an odd or an even number.

(a)

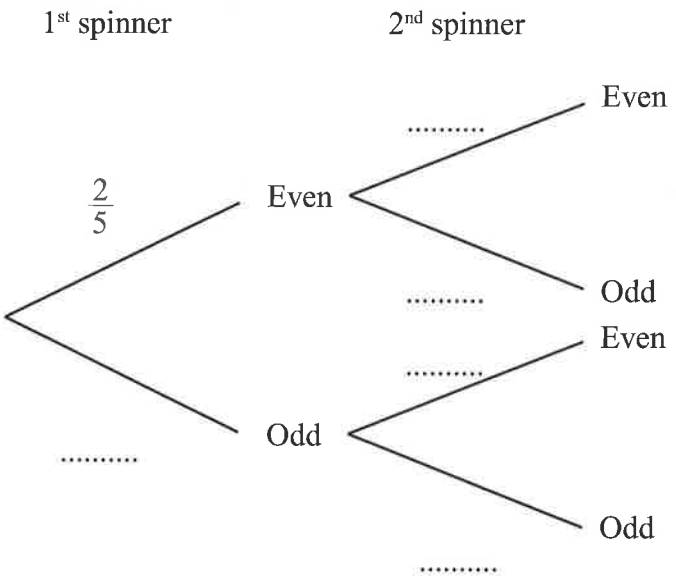

Complete the tree diagram to show the probabilities.

[2]

(b) Work out the probability that George spins two odd numbers.

.....

[2]

[Total 4 marks]

27 The line L passes through the points $(-2, -7)$ and $(3, 8)$.
Find the equation of line L.

.....

[Total 4 marks]

---

28 The grouped frequency table below shows the weights of 25 rabbits in a pet shop.

Weight (w g)	**Frequency**
$800 \leq w < 1000$	5
$1000 \leq w < 1200$	8
$1200 \leq w < 1400$	9
$1400 \leq w < 1600$	3

Estimate the mean weight.

..... g

[Total 3 marks]

[TOTAL FOR PAPER = 80 MARKS]